MATH MODELING CAN MAKE YOU FILTHY RICH

ROBERT KAPLINSKY

robert@robertkaplinsky.com

robertkaplinsky.com

@robertkaplinsky

Real-World Link

Common Core State Standards

Content Standards
8.NS.1, 8.NS.2, 8.EE.2

Mathematical Practices
1, 3, 4, 6

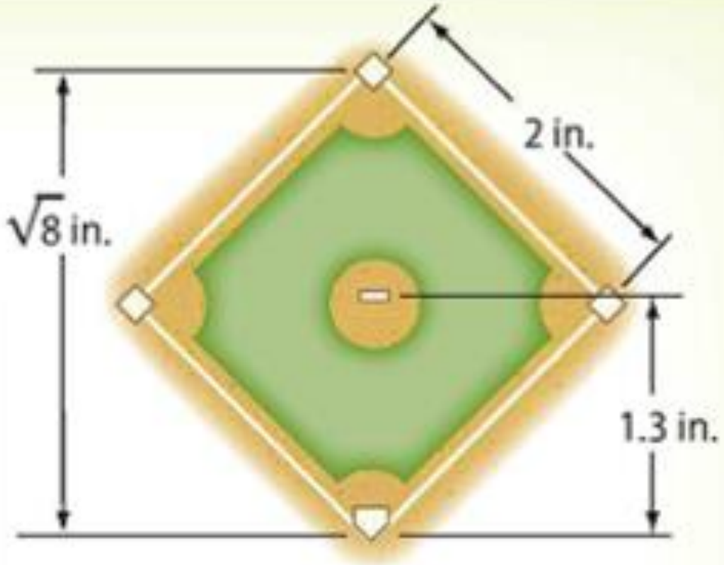

Sports Major League baseball has rules for the dimensions of the baseball diamond. A model of the diamond is shown.

1. On the model, the distance from the pitching mound to home plate is 1.3 inches. Is 1.3 a rational number? Explain.

2. On the model, the distance from first base to second base is 2 inches. Is 2 a rational number? Explain.

3.

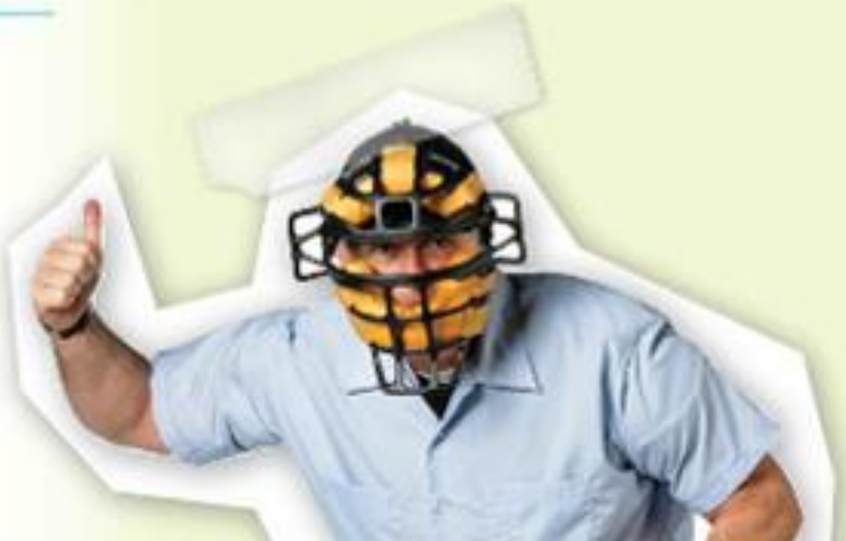

The distance from home plate to second base is $\sqrt{8}$ inches. Using a calculator, find $\sqrt{8}$. Does it appear to terminate or repeat?

Real-World Link

Common Core State Standards

Content Standards
8.NS.1, 8.NS.2, 8.EE.2

Mathematical Practices
1, 3, 4, 6

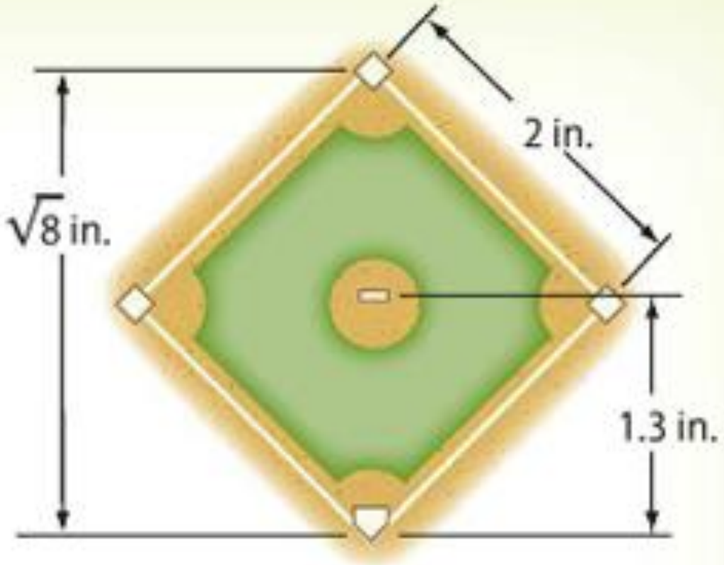

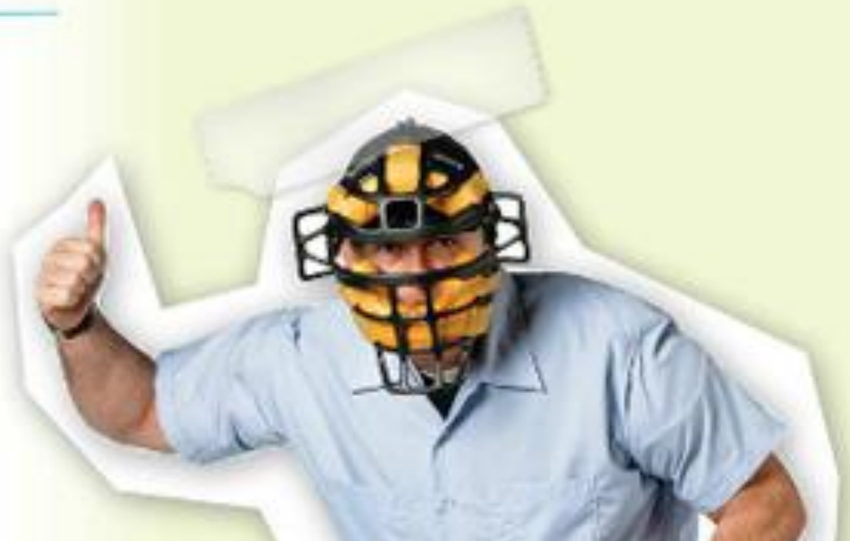

Sports Major League baseball has rules for the dimensions of the baseball diamond. A model of the diamond is shown.

1. On the model, the distance from the pitching mound to home plate is 1.3 inches. Is 1.3 a rational number? Explain.

2. On the model, the distance from first base to second base is 2 inches. Is 2 a rational number? Explain.

3. The distance from home plate to second base is $\sqrt{8}$ inches. Using a calculator, find $\sqrt{8}$. Does it appear to terminate or repeat?

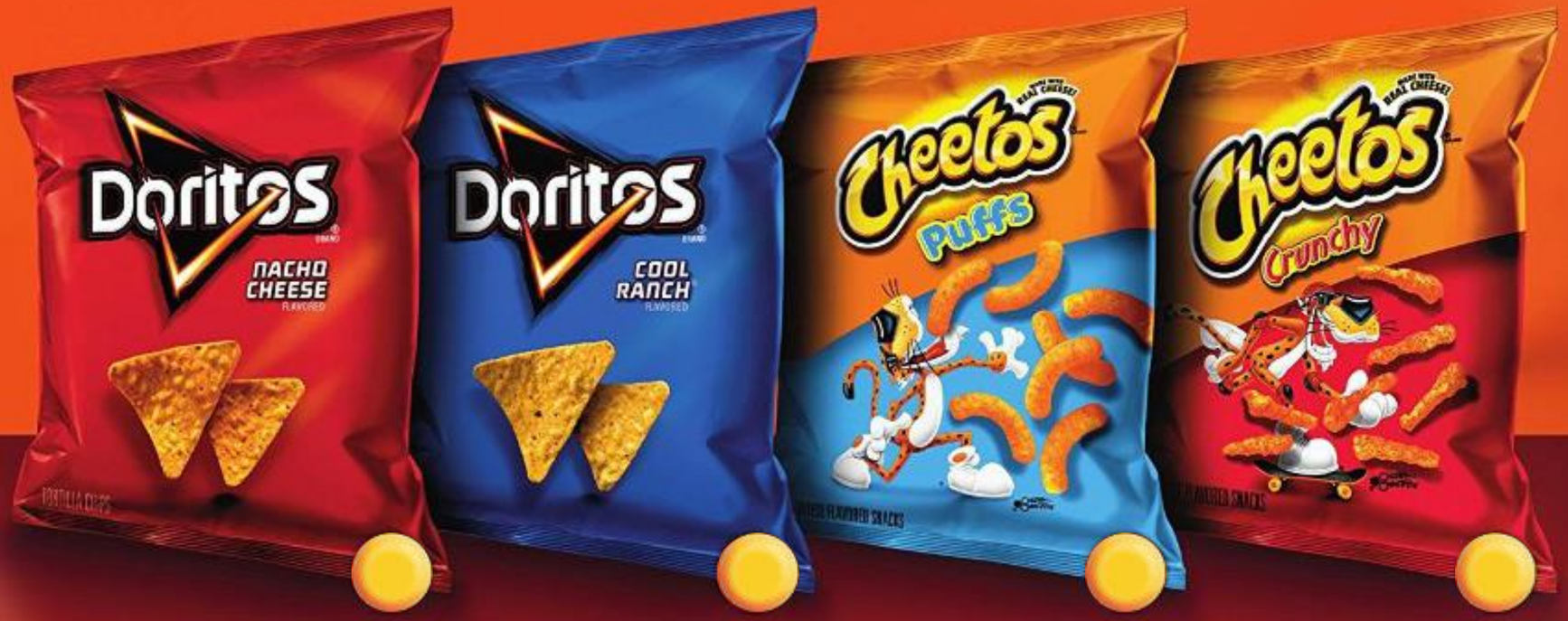

Doritos® & Cheetos® Mix

20 Singles

DORITOS® Nacho Cheese Flavored Tortilla Chips 1 OZ. EA. DORITOS® COOL RANCH® Flavored Tortilla Chips 1 OZ. EA. CHEETOS® Puffs Cheese Flavored Snacks 7/8 OZ. EA. CHEETOS® Crunchy Cheese Flavored Snacks 1 OZ. EA.

20 INDIVIDUAL BAGS: 7/8 OZ. EACH, 1 OZ. EACH, TOTAL NET WT. 19 5/8 OZ. (1 LB. 3 5/8 OZ.) 556.3 g

⚠ WARNING: PREVENT ENTANGLEMENT AND STRANGULATION. KEEP THIS BAG AWAY FROM YOUNG CHILDREN. IT IS NOT A TOY.

THINKING TIME

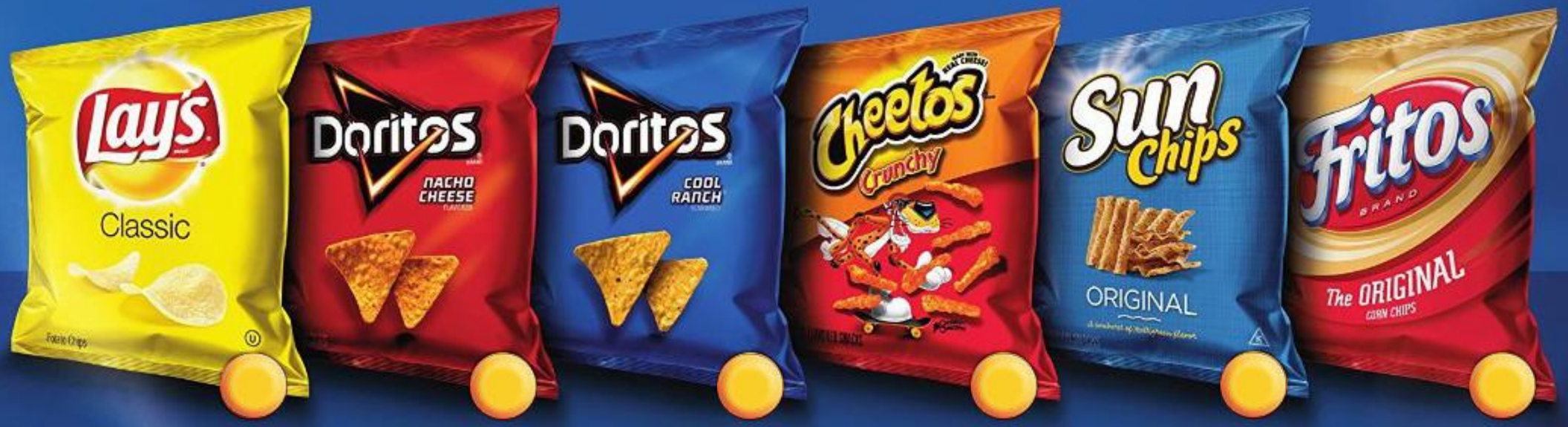

- Why did many of you expect there to be five of each?
- Why was it not five of each?
- How might they decide on this combination?

Classic Mix 20 Singles

LAY'S® Classic Potato Chips, DORITOS® Nacho Cheese Flavored Tortilla Chips, DORITOS® COOL RANCH® Flavored Tortilla Chips, CHEETOS® Crunchy Cheese Flavored Snacks, SUNCHIPS® Original Multigrain Snacks, FRITOS® Original Corn Chips (All 1 OZ. Each)

20 INDIVIDUAL BAGS: 1 OZ. EACH, TOTAL NET WT. 20 OZ. (1 LB. 4 OZ.) 567 g

⚠ WARNING: PREVENT ENTANGLEMENT AND STRANGULATION. KEEP THIS BAG AWAY FROM YOUNG CHILDREN. IT IS NOT A TOY.

GOALS

- ❑ HOW DO WE MAKE SENSE OF MATH MODELING?
- ❑ IS IT JUST ANSWERING QUESTIONS?
- ❑ HOW DO YOU PROFIT FROM MATH MODELING?
- ❑ HOW DO WE HELP OUR STUDENTS IMPROVE?
- ❑ WHERE CAN WE FIND MORE RESOURCES?

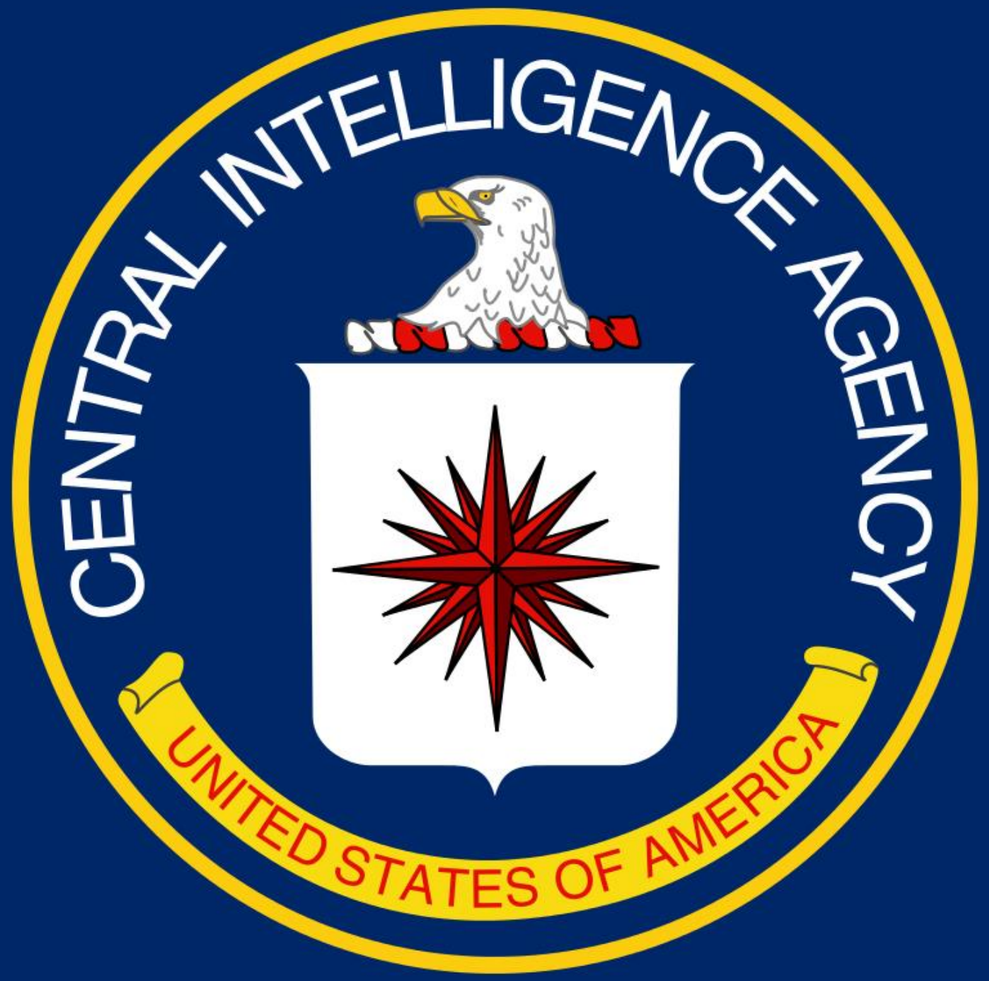
CENTRAL INTELLIGENCE AGENCY
UNITED STATES OF AMERICA

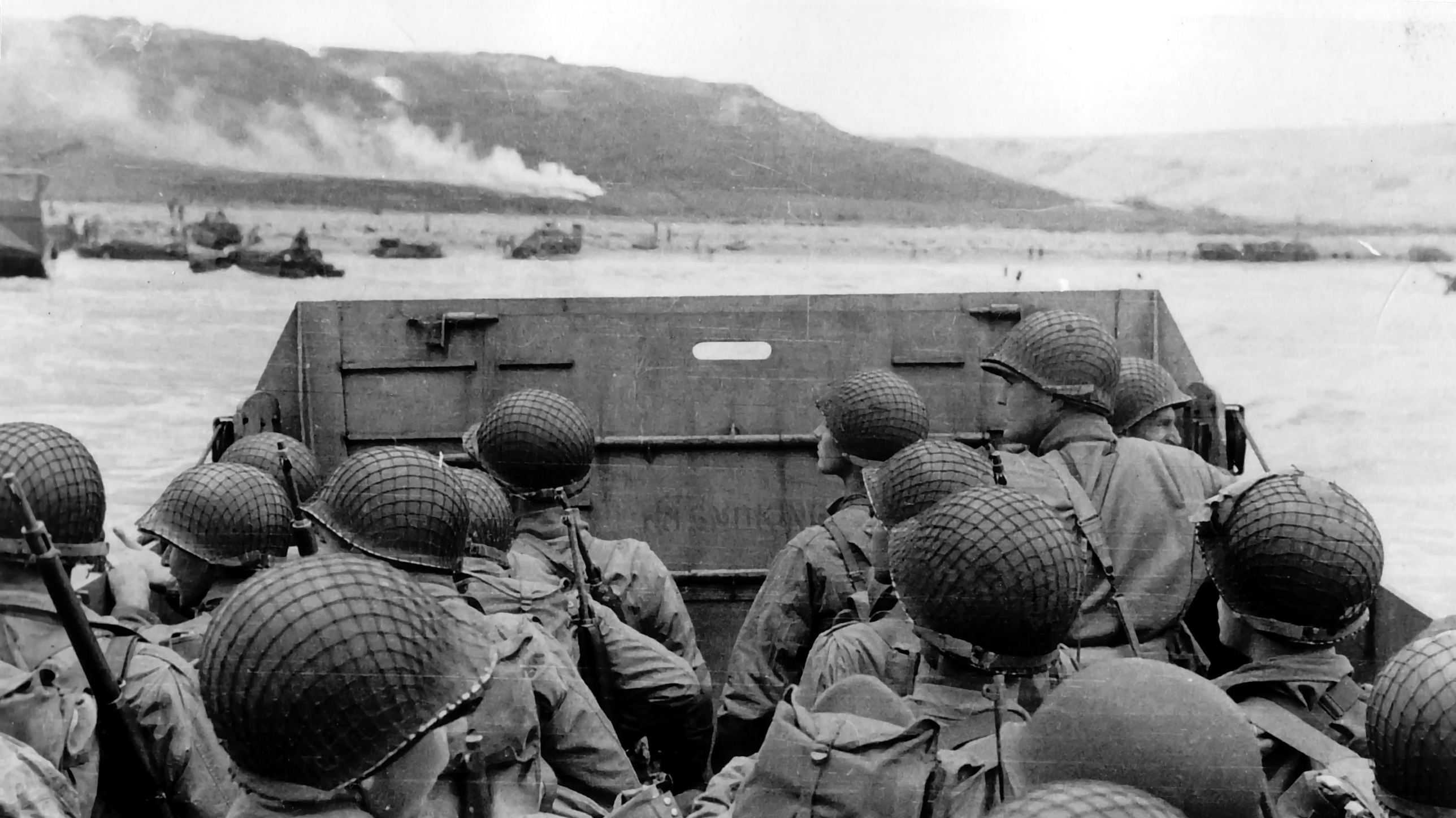

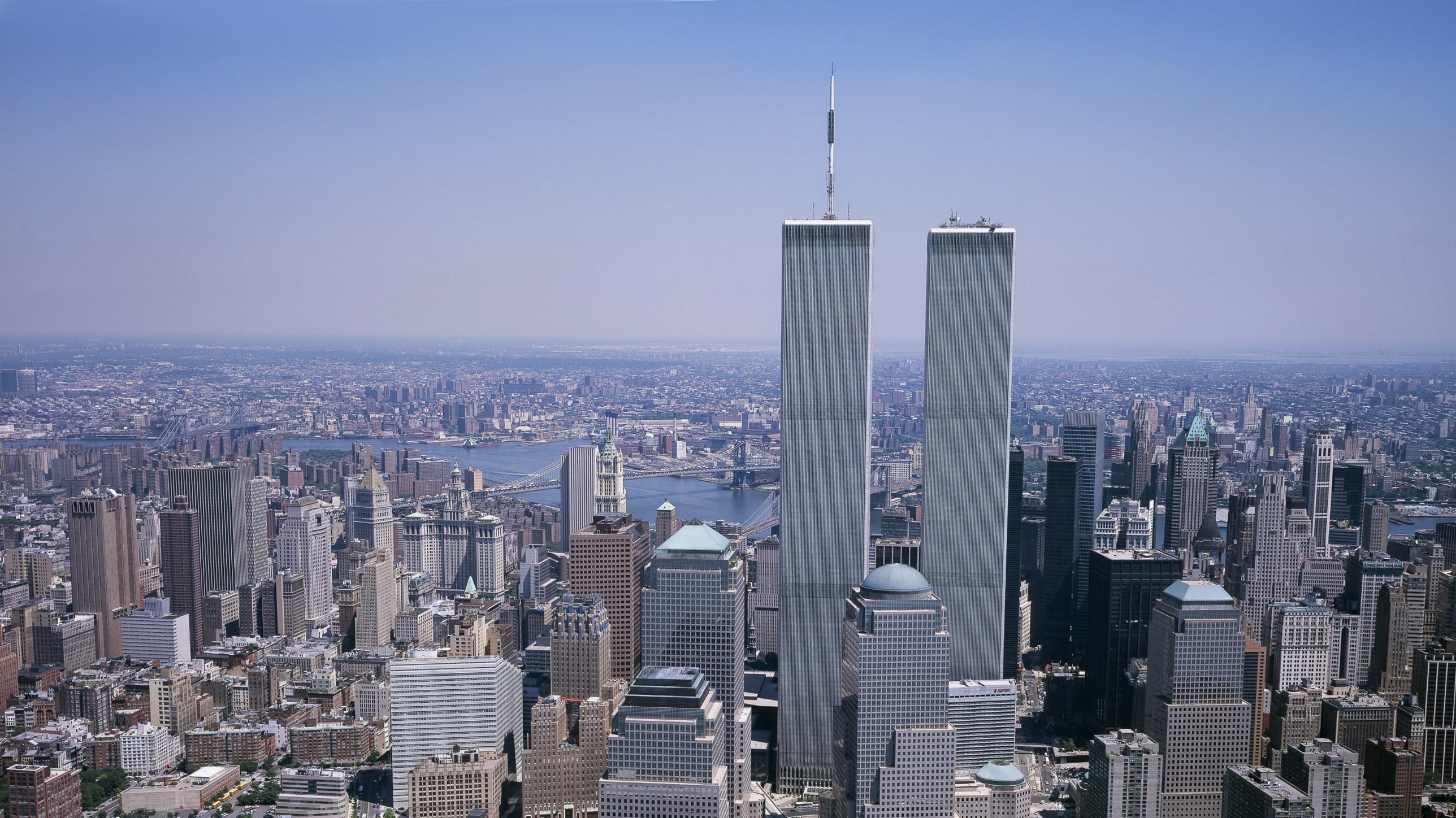

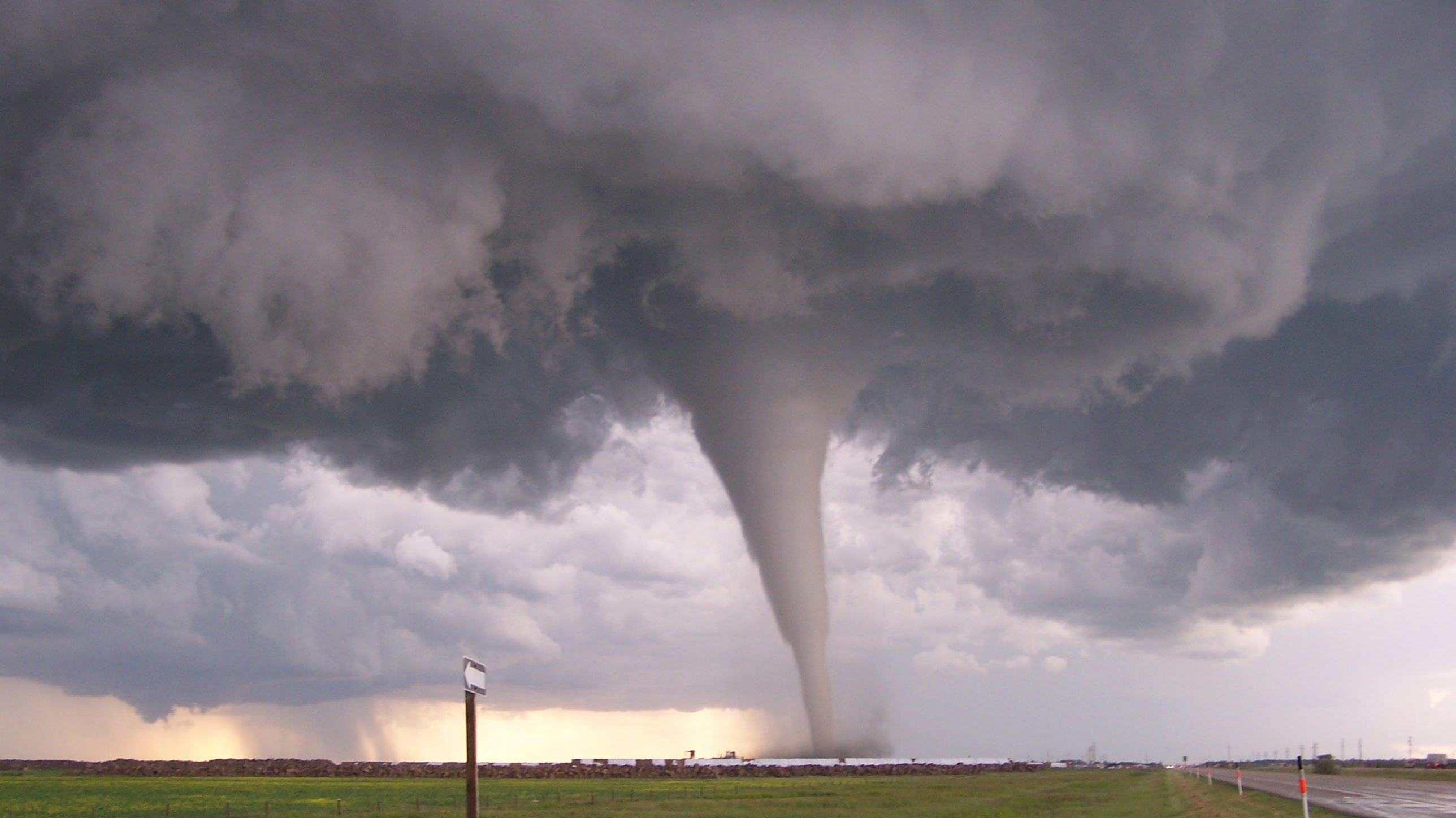

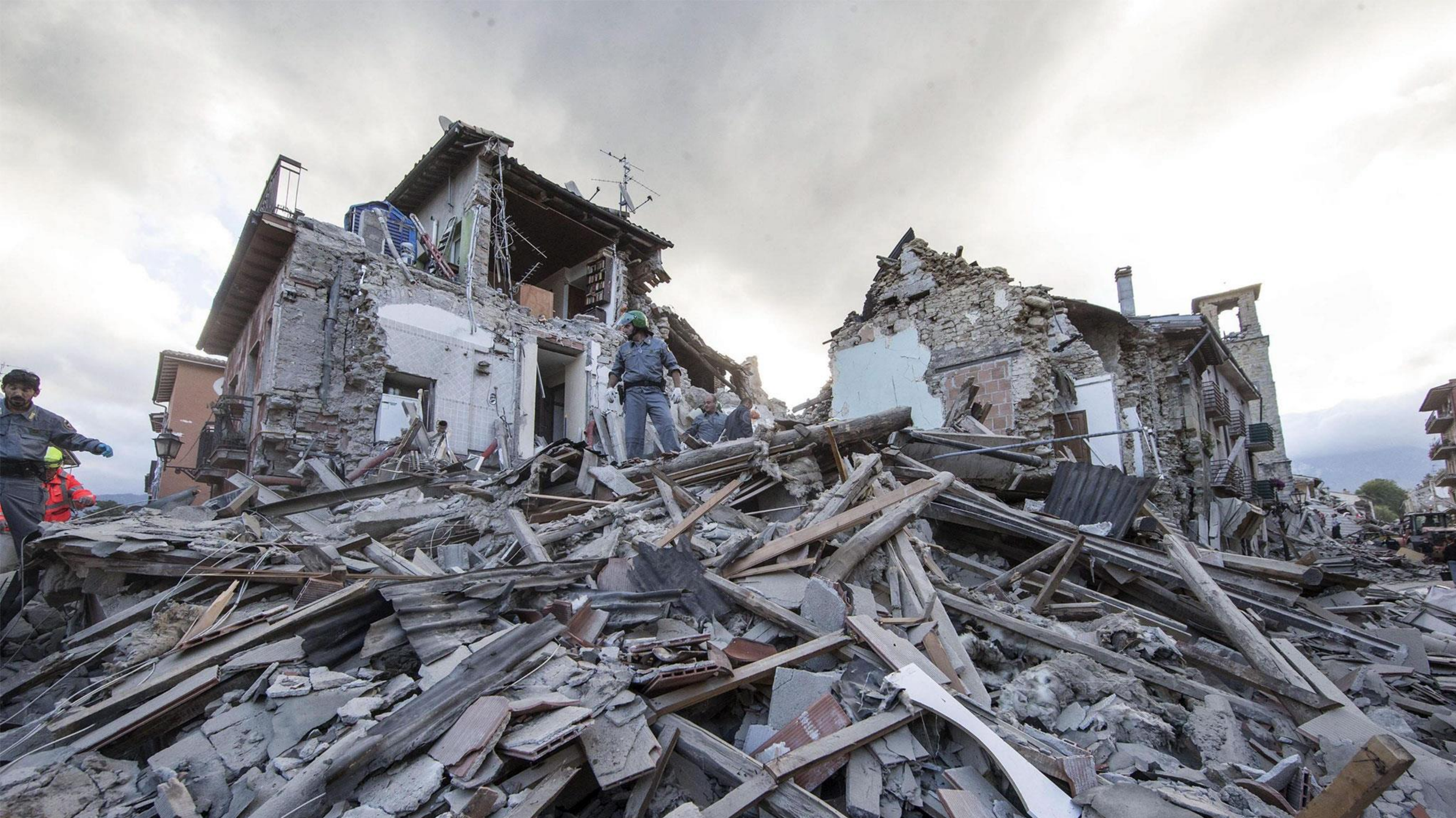

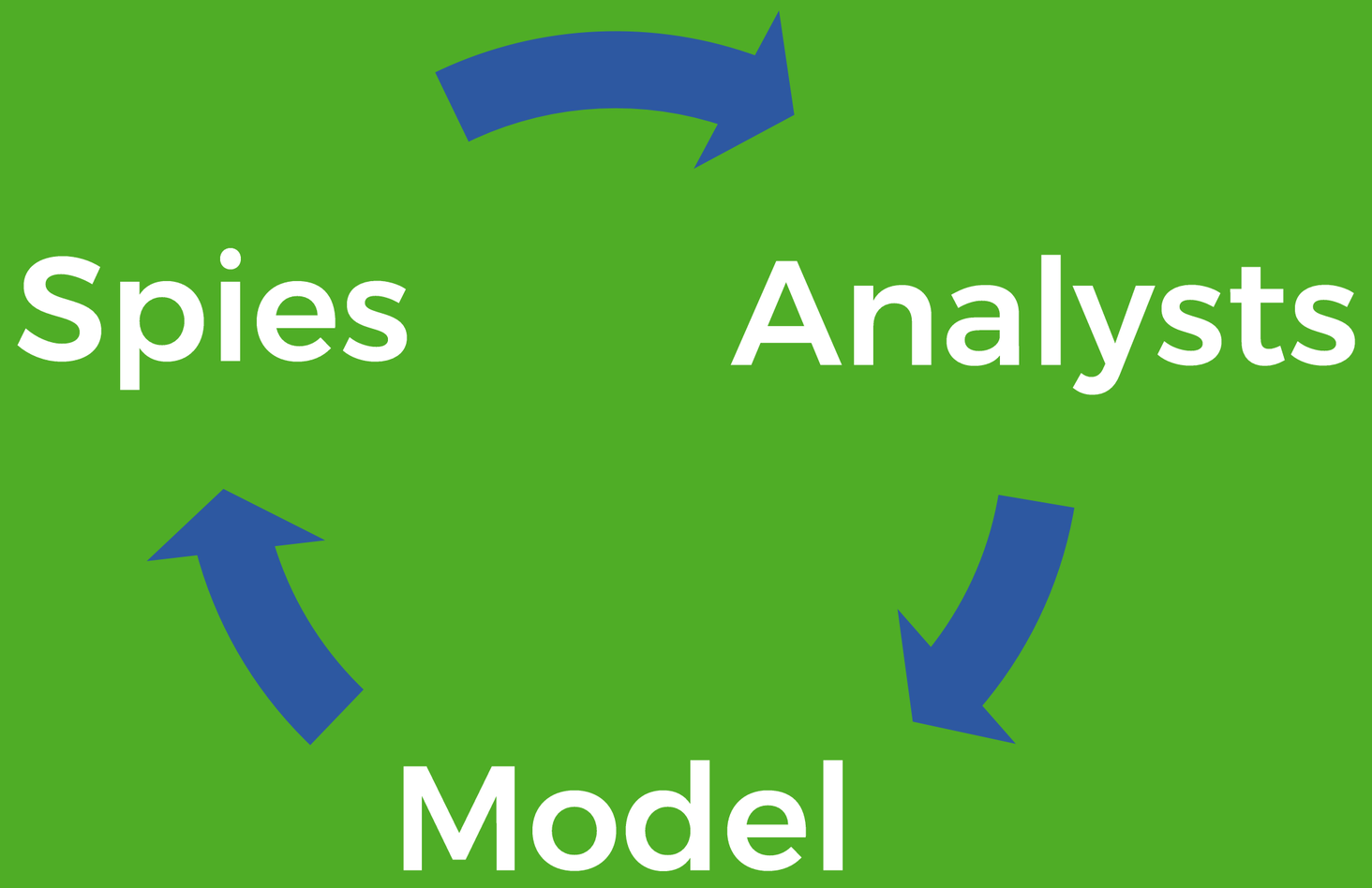
Spies
Analysts
Model

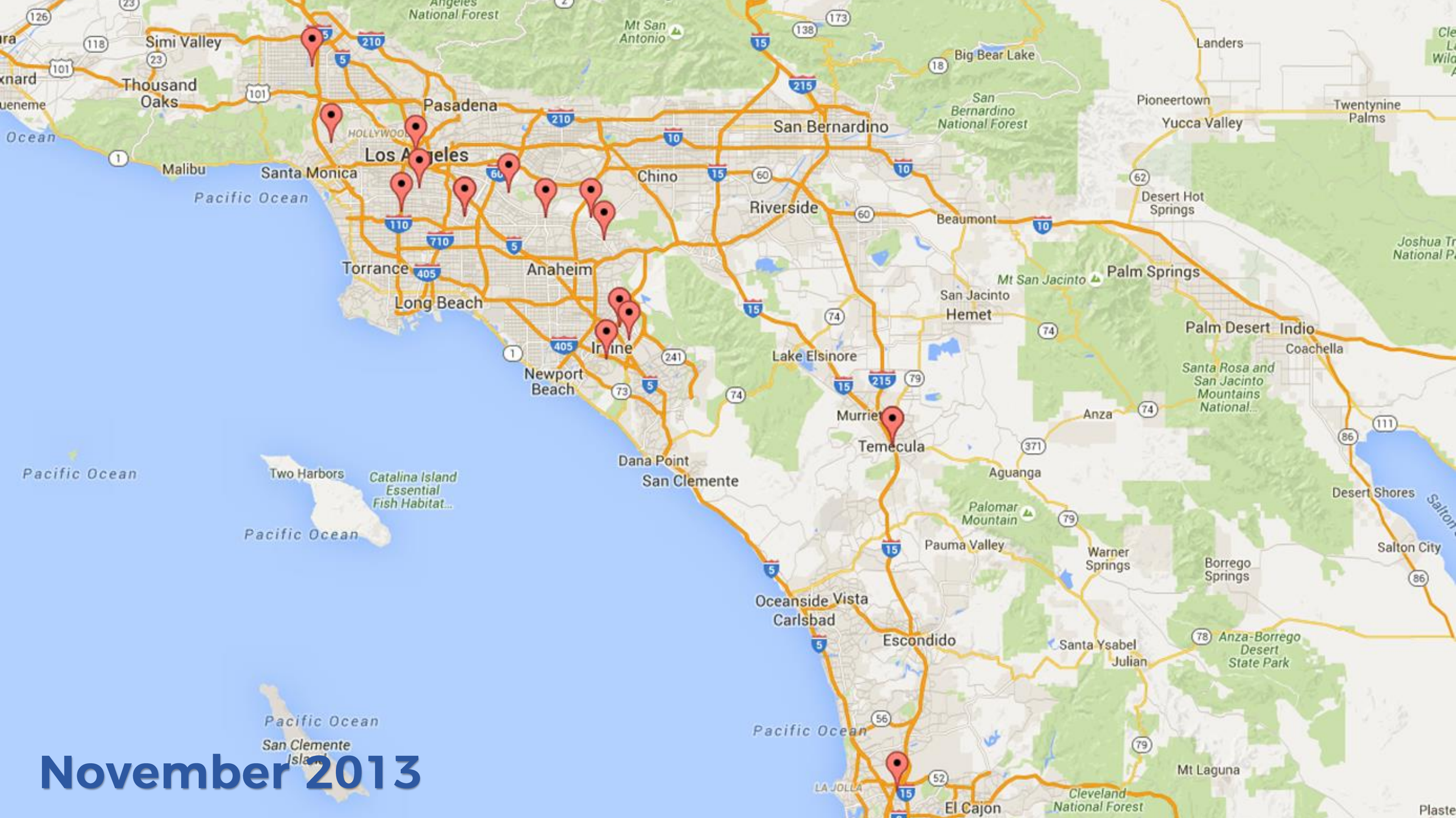

November 2013

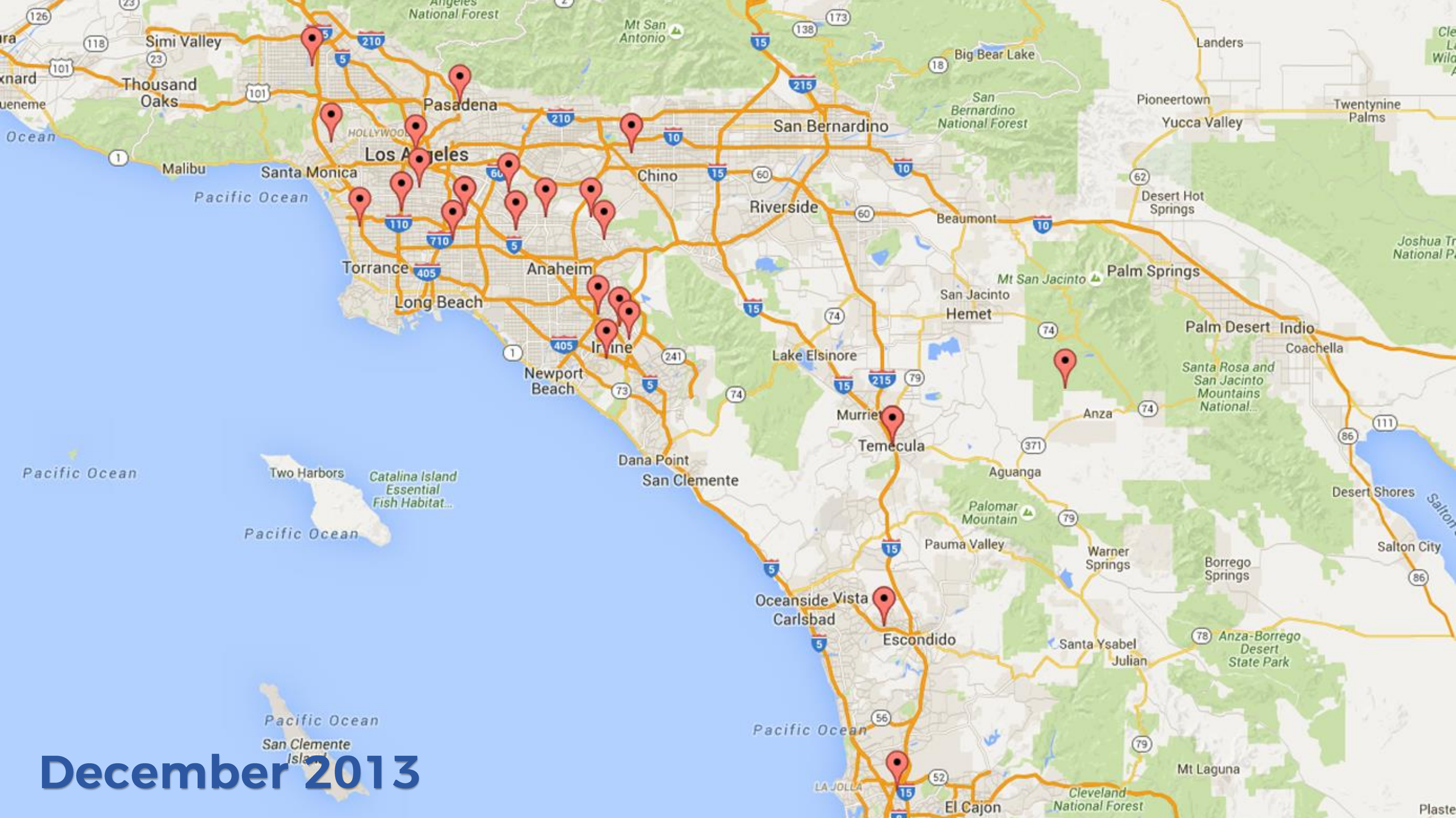

December 2013

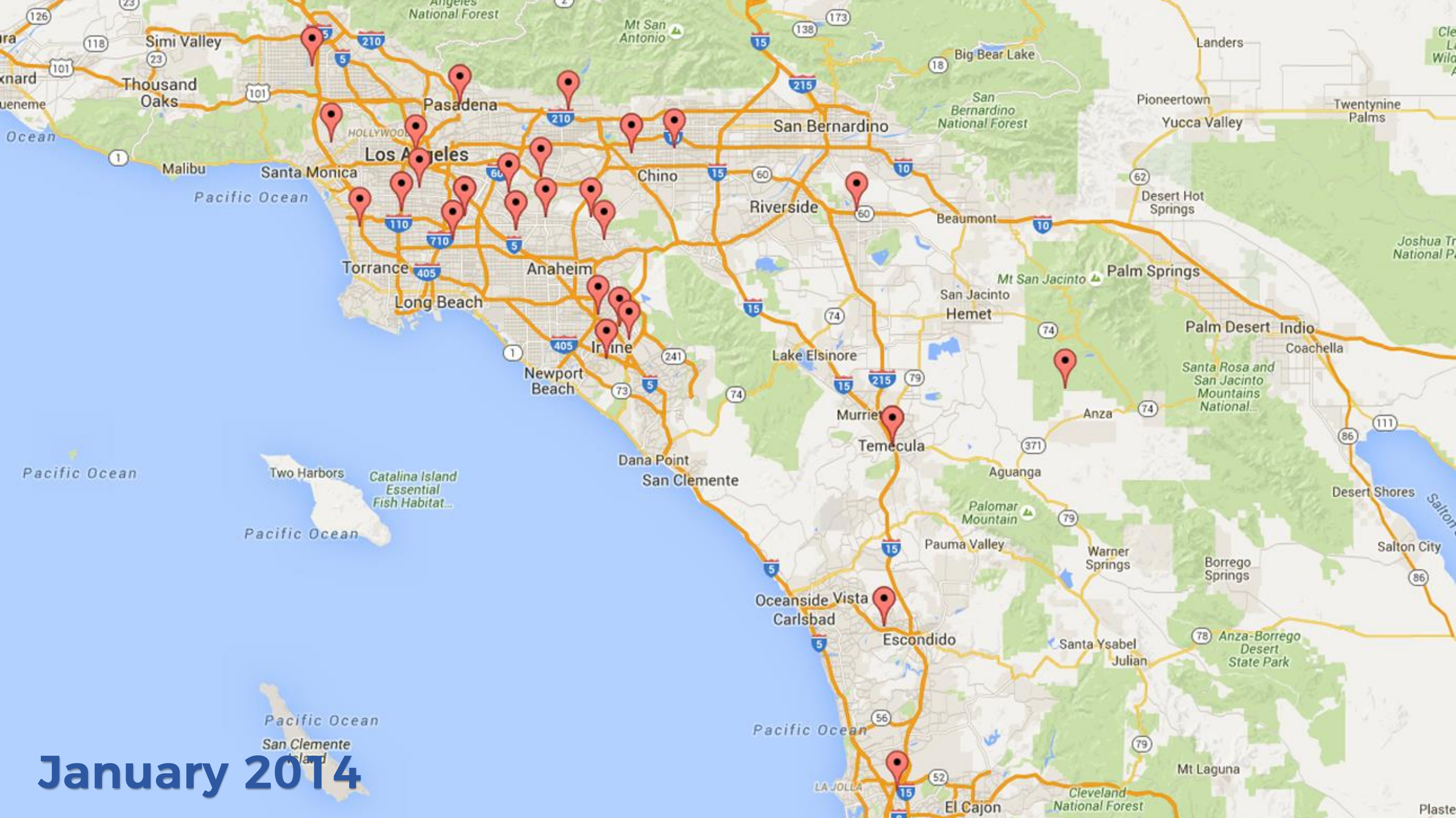

January 2014

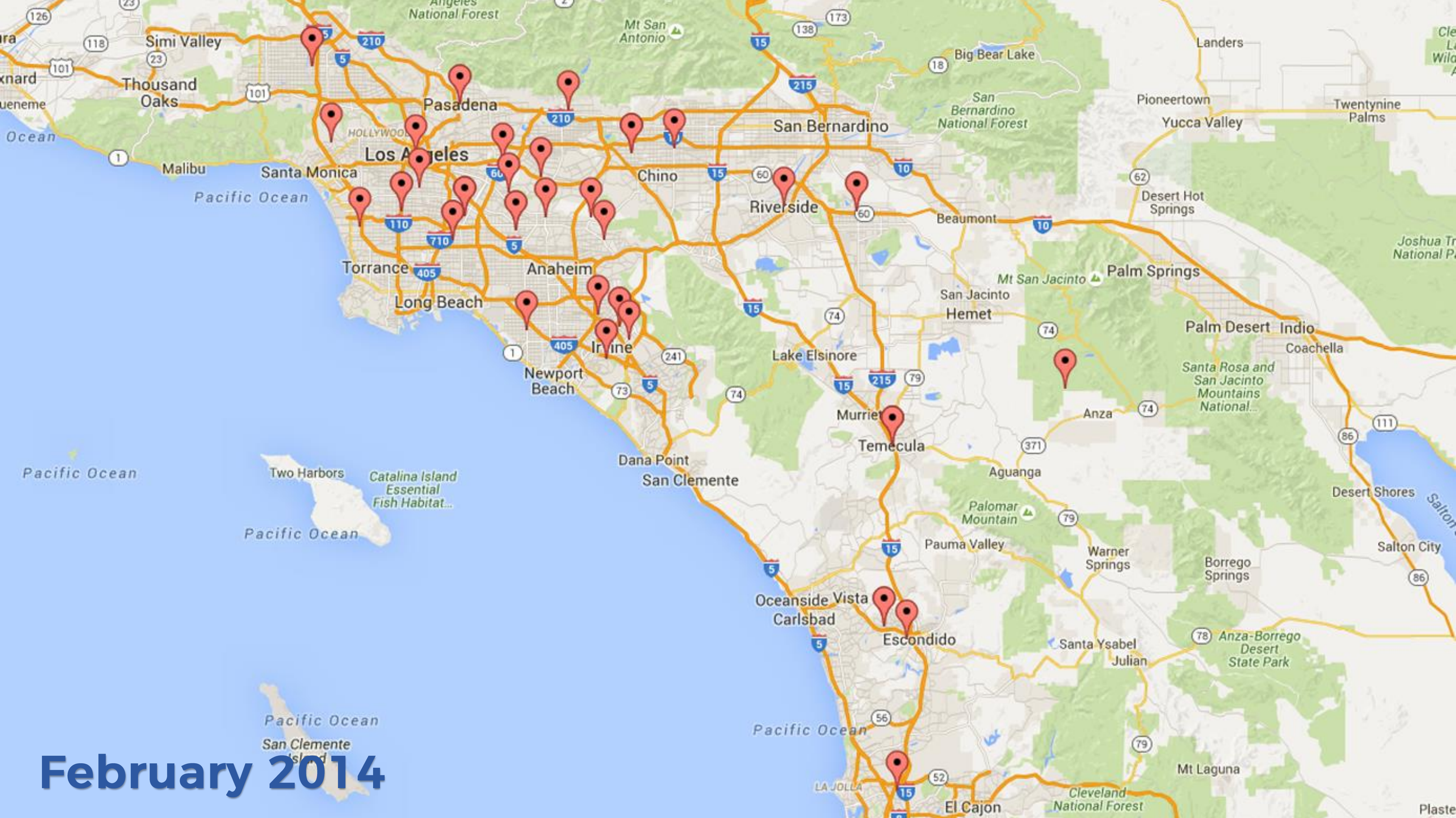

February 2014

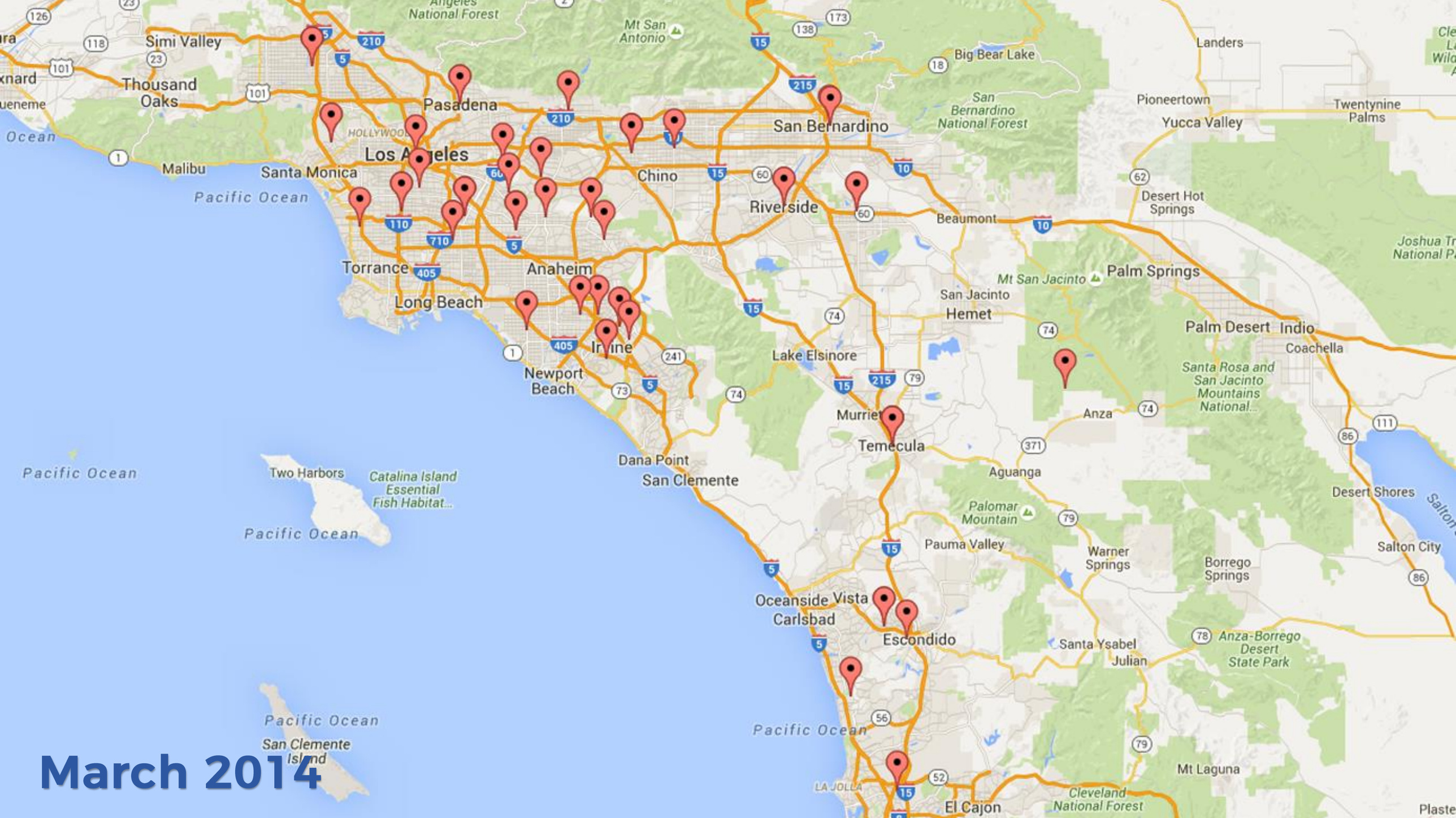
Simi Valley
Thousand Oaks
Pasadena
Los Angeles
Santa Monica
Malibu
Pacific Ocean
Chino
San Bernardino
Riverside
Big Bear Lake
Landers
Pioneertown
Yucca Valley
Twentynine Palms
Desert Hot Springs
Beaumont
Palm Springs
Mt San Jacinto
San Jacinto
Hemet
Palm Desert
Indio
Coachella
Torrance
Anaheim
Long Beach
Irvine
Newport Beach
Lake Elsinore
Murrieta
Temecula
Anza
Aguanga
Dana Point
San Clemente
Two Harbors
Catalina Island Essential Fish Habitat...
Palomar Mountain
Pauma Valley
Warner Springs
Borrego Springs
Desert Shores
Salton City
Oceanside
Vista
Carlsbad
Escondido
Santa Ysabel
Julian
Anza-Borrego Desert State Park
San Clemente Island
Mt Laguna
Cleveland National Forest
El Cajon
LA JOLLA

March 2014

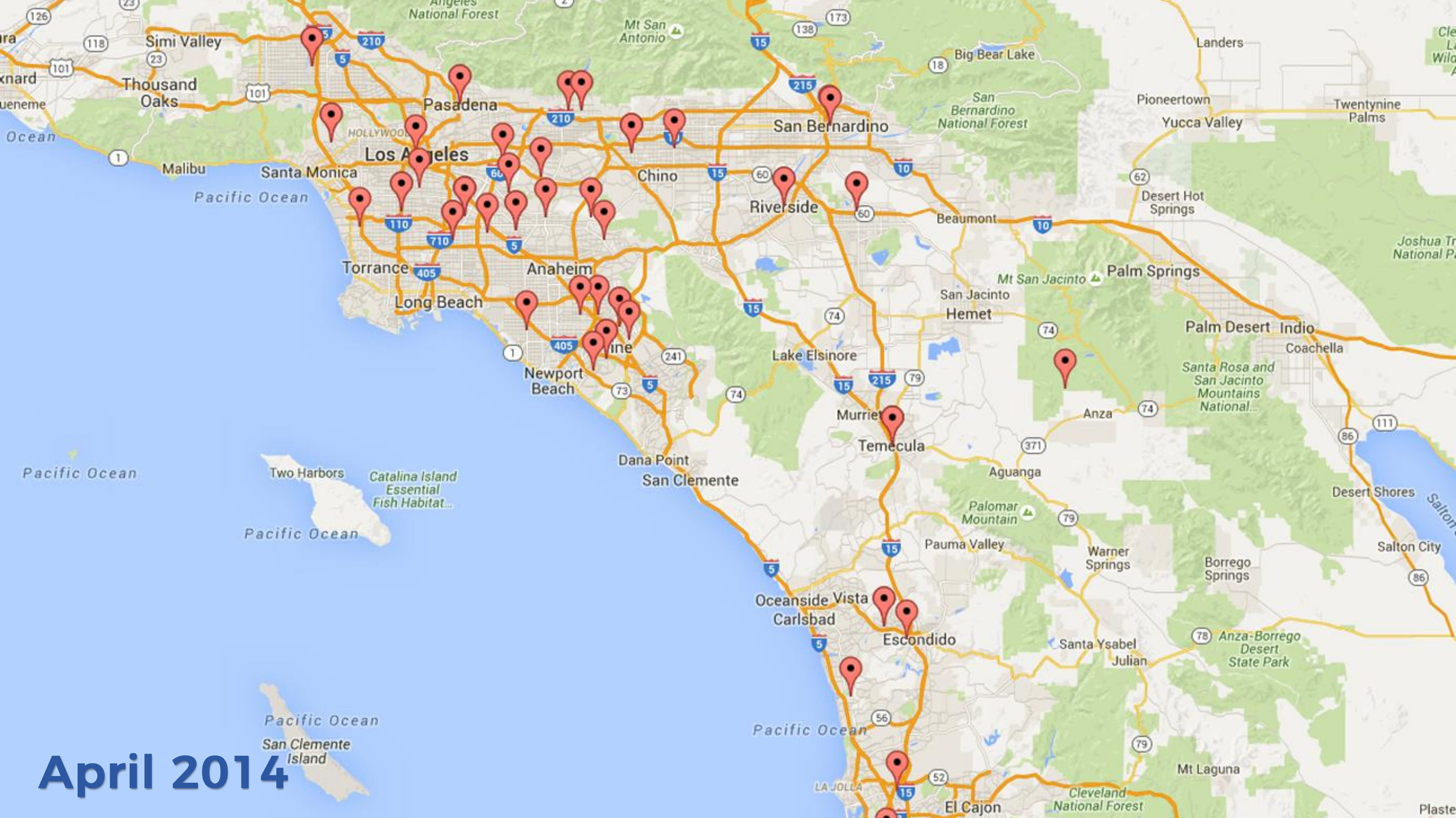
Simi Valley
Thousand Oaks
Pasadena
Los Angeles
Santa Monica
Malibu
Pacific Ocean
Chino
San Bernardino
Riverside
Big Bear Lake
Landers
Pioneertown
Yucca Valley
Twentynine Palms
Desert Hot Springs
Beaumont
Palm Springs
Mt San Jacinto
San Jacinto
Hemet
Palm Desert
Indio
Coachella
Torrance
Anaheim
Long Beach
Newport Beach
Lake Elsinore
Murrieta
Temecula
Anza
Aguanga
Dana Point
San Clemente
Two Harbors
Catalina Island Essential Fish Habitat...
Desert Shores
Salton City
Palomar Mountain
Pauma Valley
Warner Springs
Borrego Springs
Oceanside
Vista
Carlsbad
Escondido
Santa Ysabel
Julian
Anza-Borrego Desert State Park
San Clemente Island
Mt Laguna
Cleveland National Forest
El Cajon
LA JOLLA

April 2014

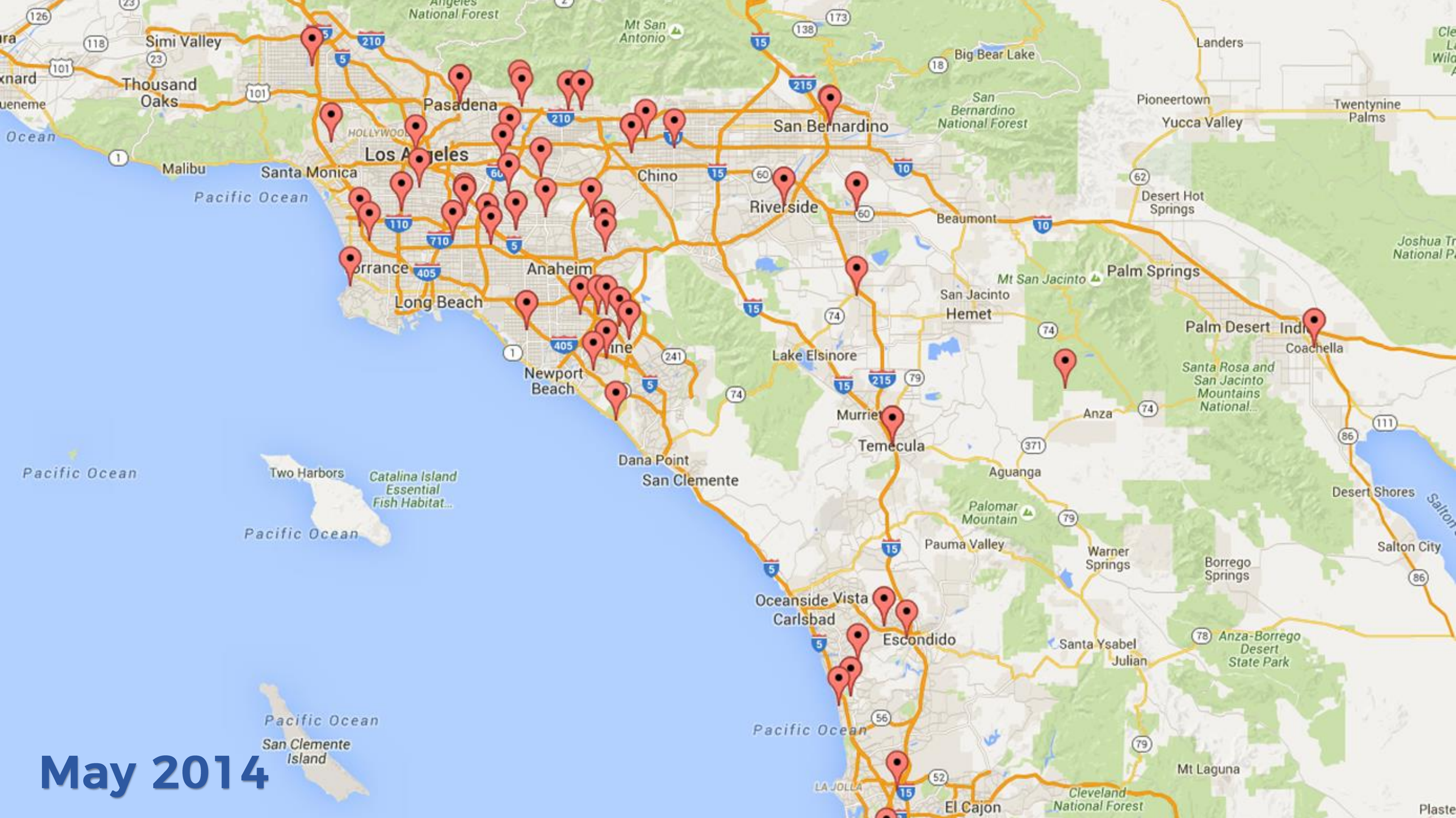
Simi Valley
Thousand Oaks
Pasadena
Los Angeles
Santa Monica
Malibu
Pacific Ocean
Chino
San Bernardino
Riverside
Big Bear Lake
San Bernardino National Forest
Landers
Pioneertown
Yucca Valley
Twentynine Palms
Desert Hot Springs
Beaumont
Mt San Jacinto
Palm Springs
San Jacinto
Hemet
Palm Desert
Coachella
Anaheim
Long Beach
Newport Beach
Lake Elsinore
Murrieta
Temecula
Anza
Santa Rosa and San Jacinto Mountains National...
Dana Point
San Clemente
Aguanga
Two Harbors
Catalina Island Essential Fish Habitat...
Palomar Mountain
Pauma Valley
Warner Springs
Borrego Springs
Desert Shores
Salton City
Oceanside
Vista
Carlsbad
Escondido
Santa Ysabel
Julian
Anza-Borrego Desert State Park
San Clemente Island
Mt Laguna
Cleveland National Forest
El Cajon

May 2014

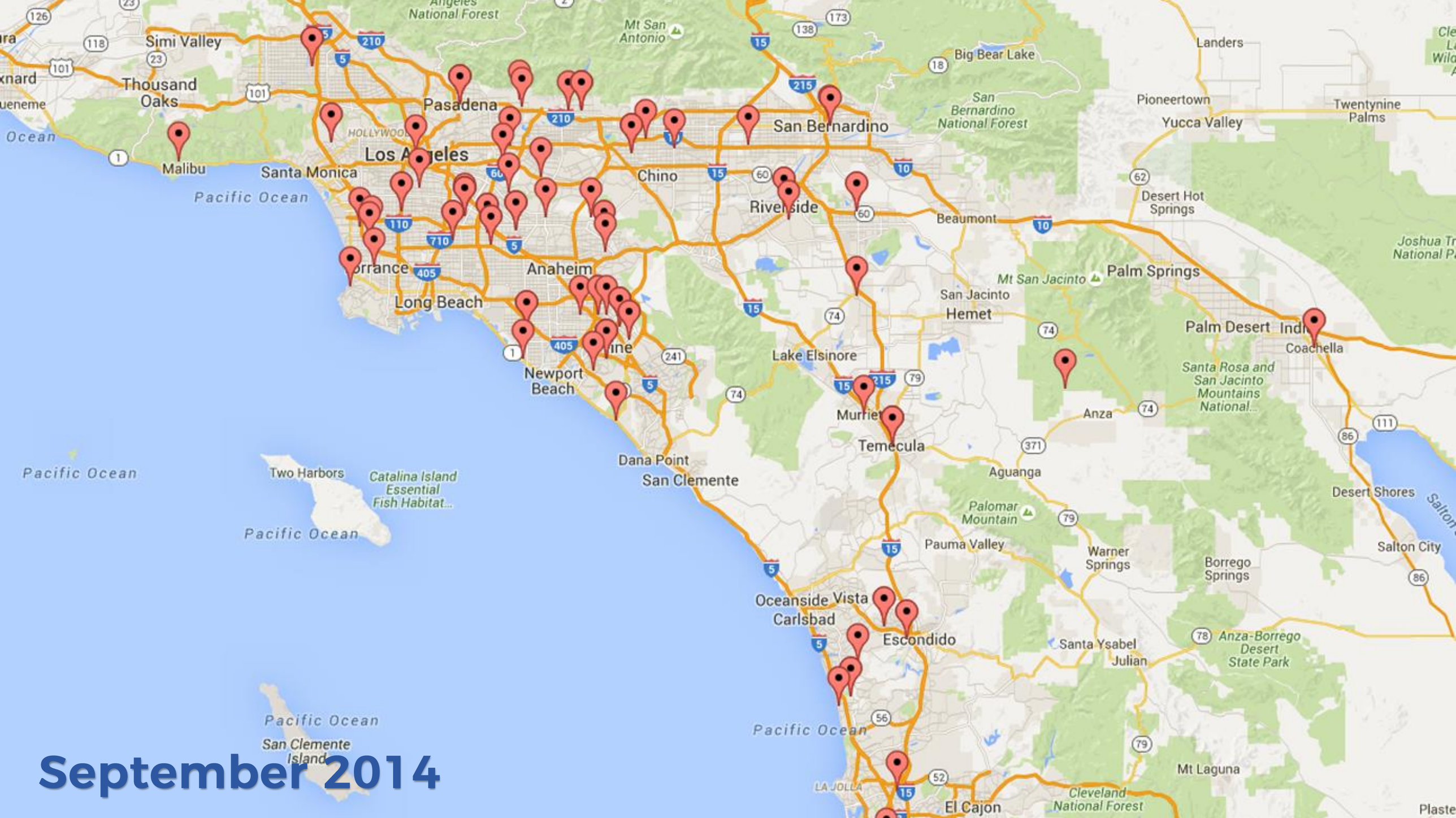

September 2014

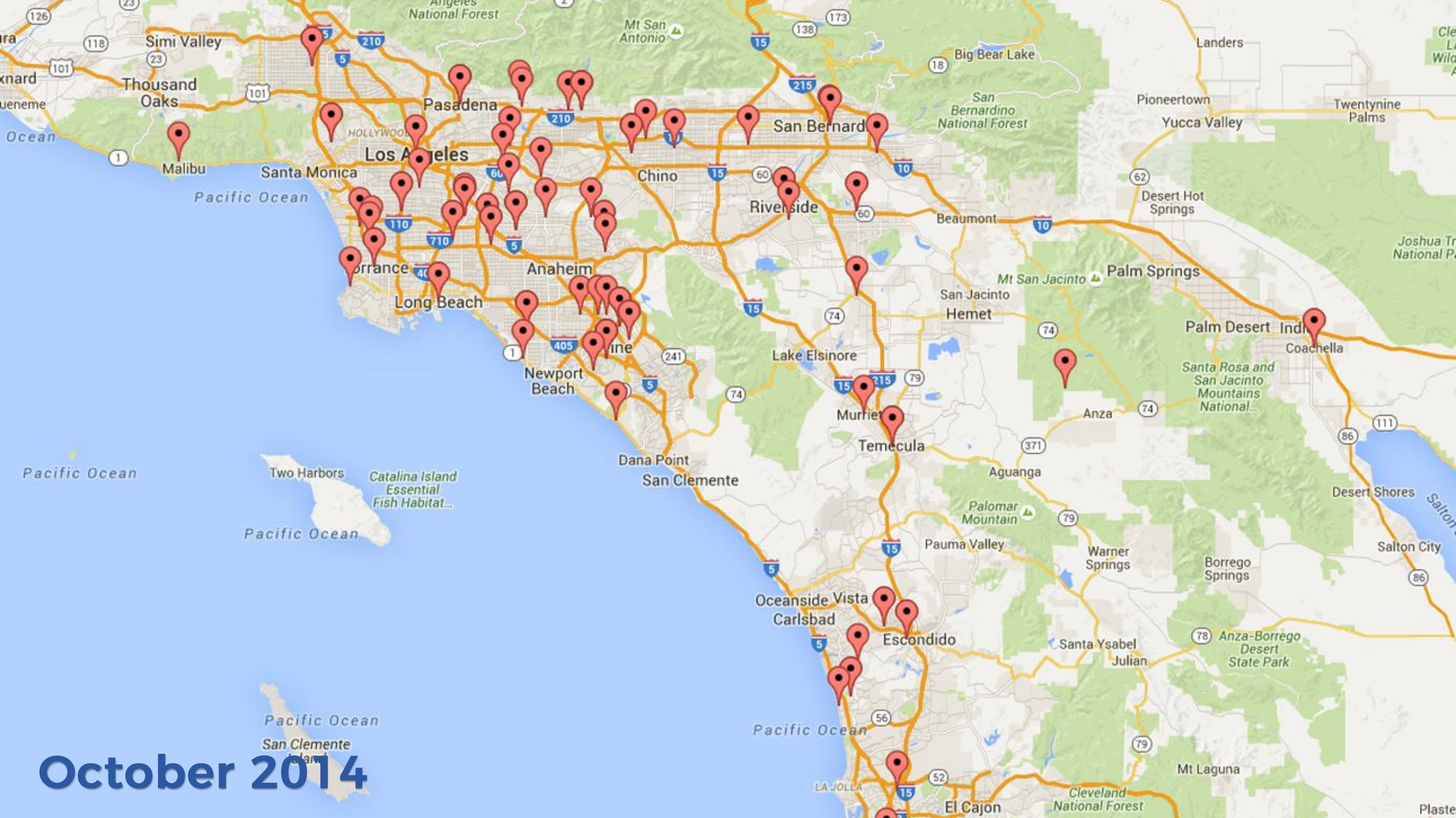

October 2014

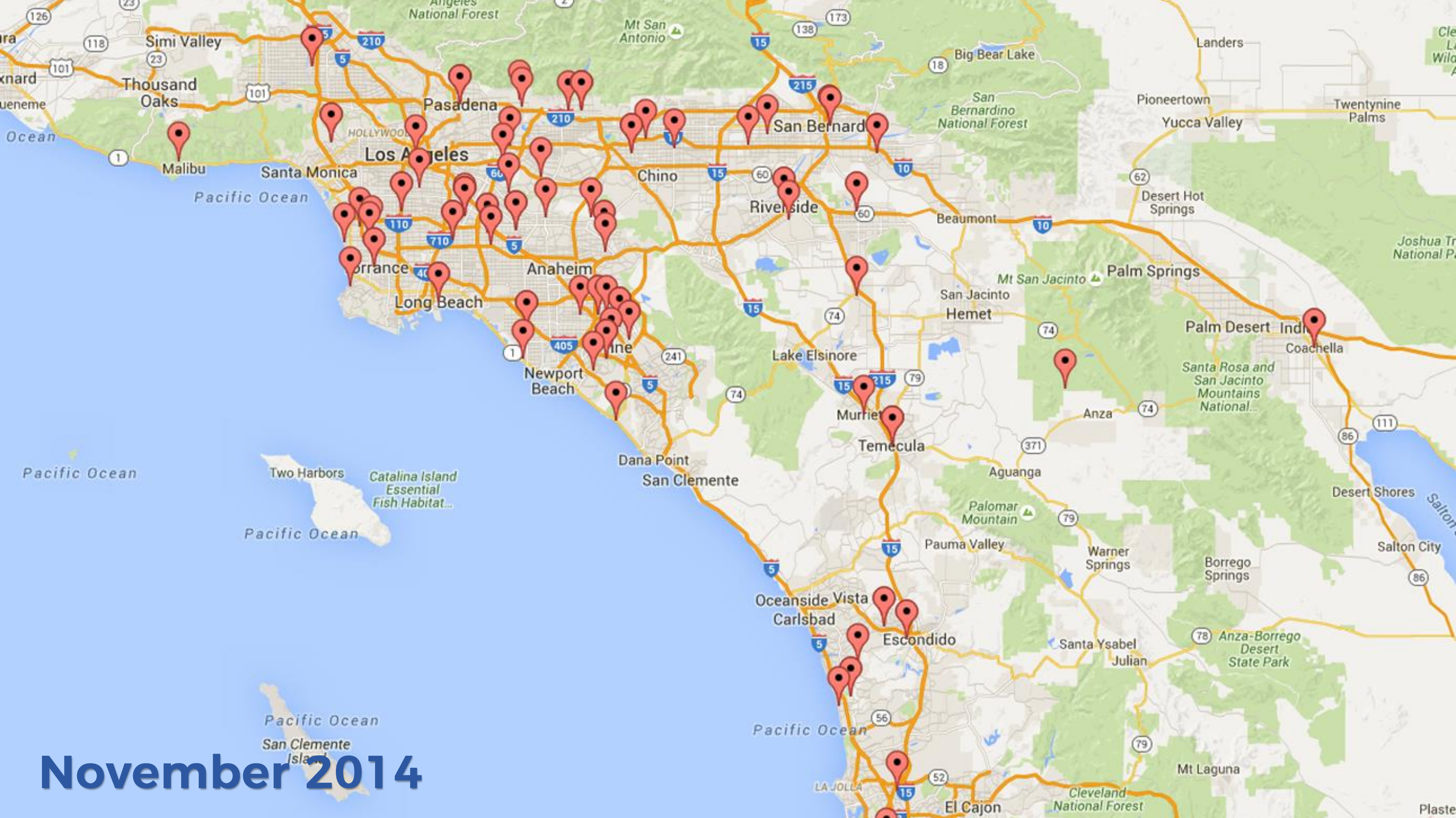

November 2014

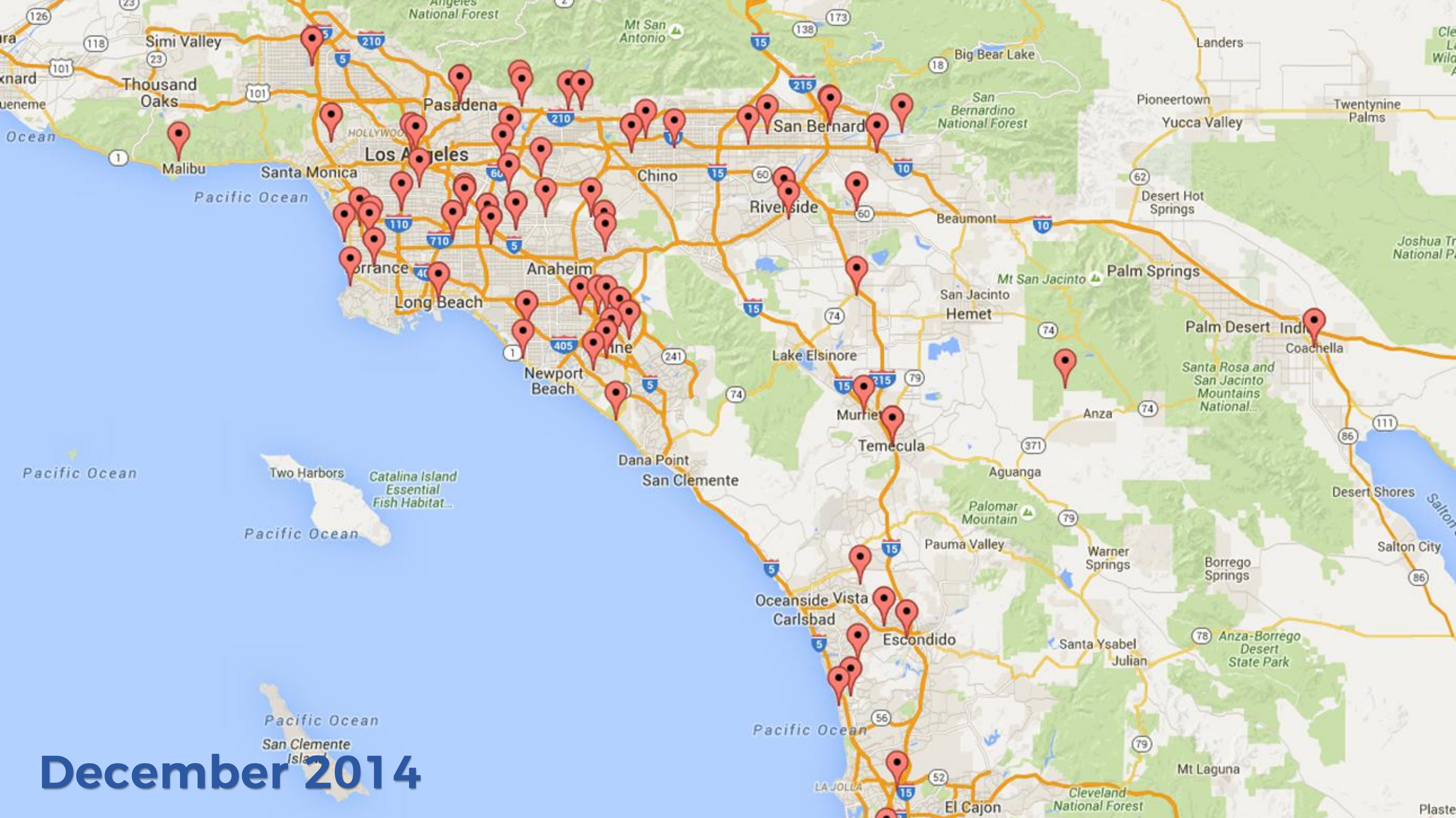

December 2014

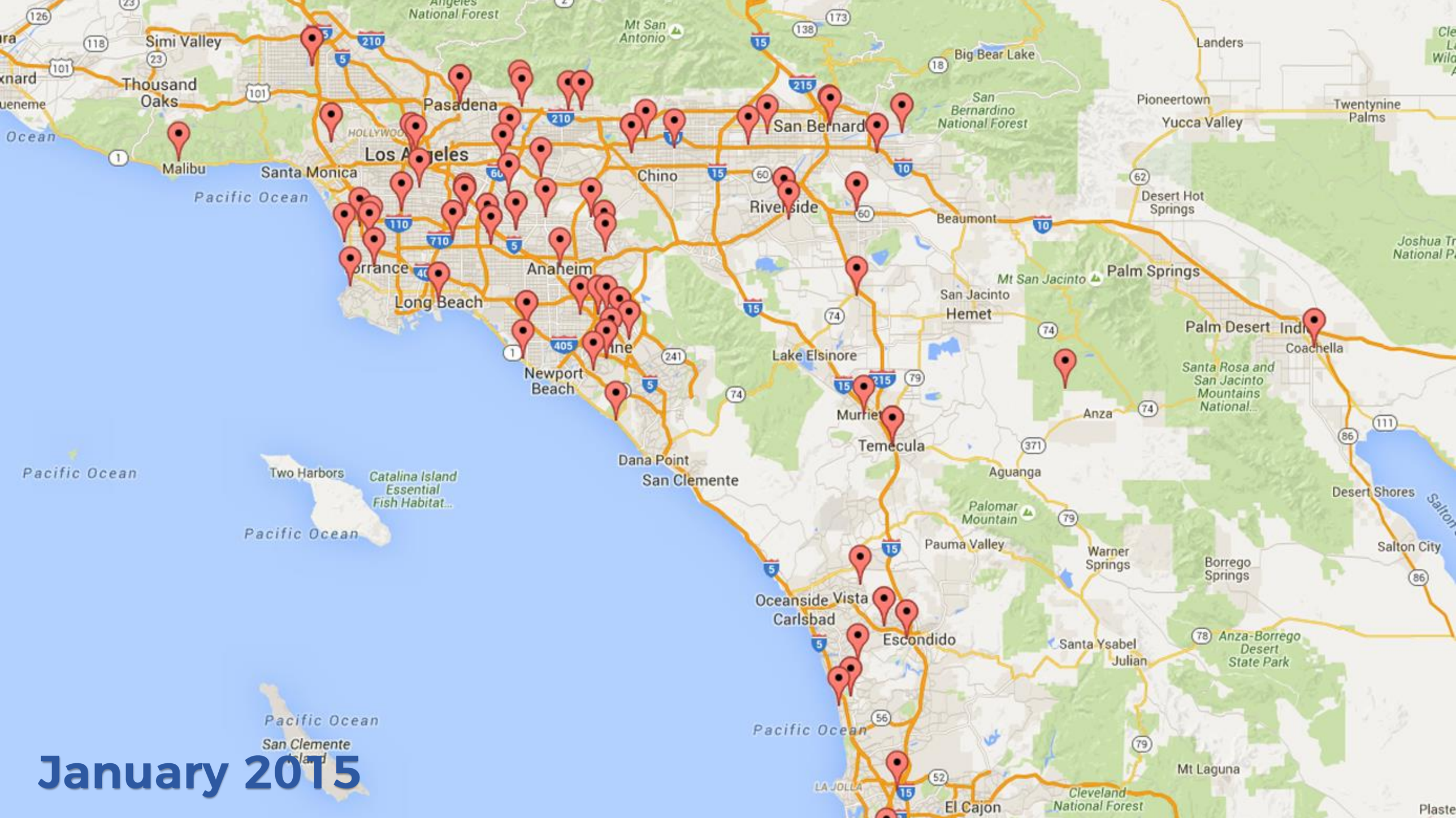

January 2015

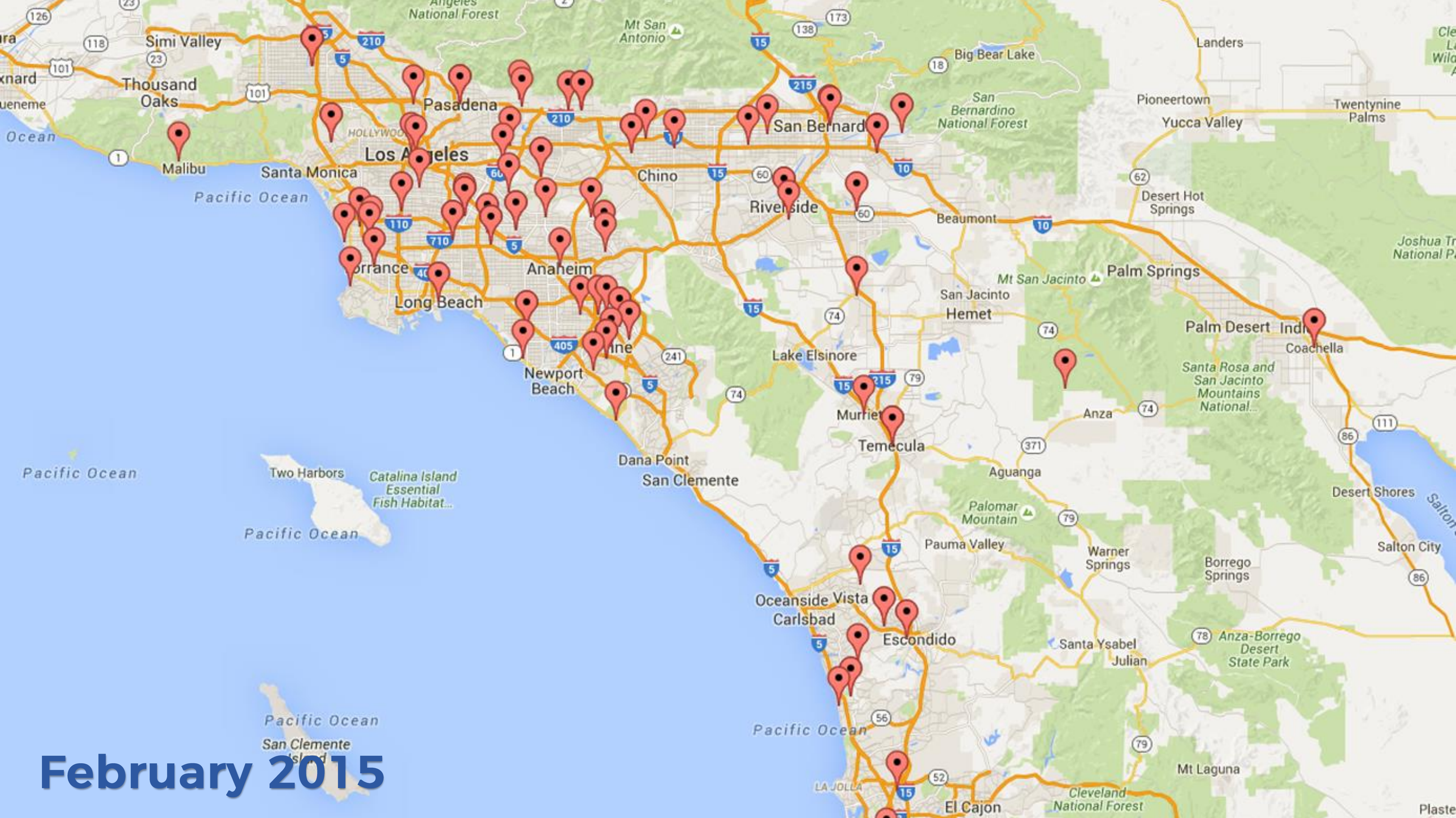

February 2015

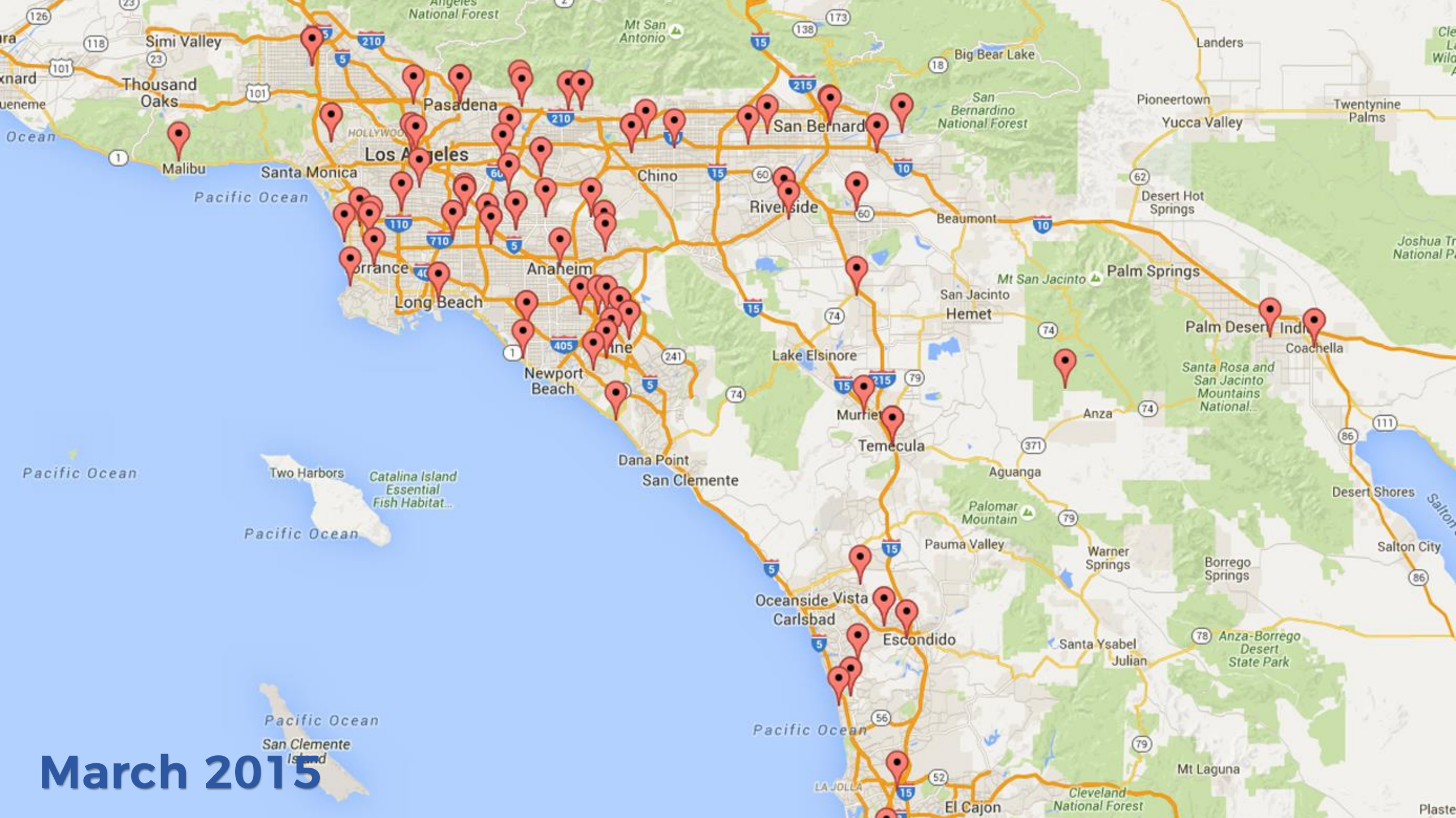
Simi Valley
Thousand Oaks
Malibu
Santa Monica
Pacific Ocean
Pasadena
Los Angeles
Chino
San Bernardino
Riverside
Big Bear Lake
San Bernardino National Forest
Landers
Pioneertown
Yucca Valley
Twentynine Palms
Desert Hot Springs
Beaumont
Anaheim
Long Beach
Newport Beach
Lake Elsinore
San Jacinto
Hemet
Mt San Jacinto
Palm Springs
Palm Desert
Coachella
Santa Rosa and San Jacinto Mountains National...
Anza
Murrieta
Temecula
Dana Point
San Clemente
Aguanga
Two Harbors
Catalina Island Essential Fish Habitat...
Palomar Mountain
Pauma Valley
Warner Springs
Borrego Springs
Desert Shores
Salton City
Oceanside
Vista
Carlsbad
Escondido
Santa Ysabel
Julian
Anza-Borrego Desert State Park
San Clemente Island
Mt Laguna
Cleveland National Forest
El Cajon

March 2015

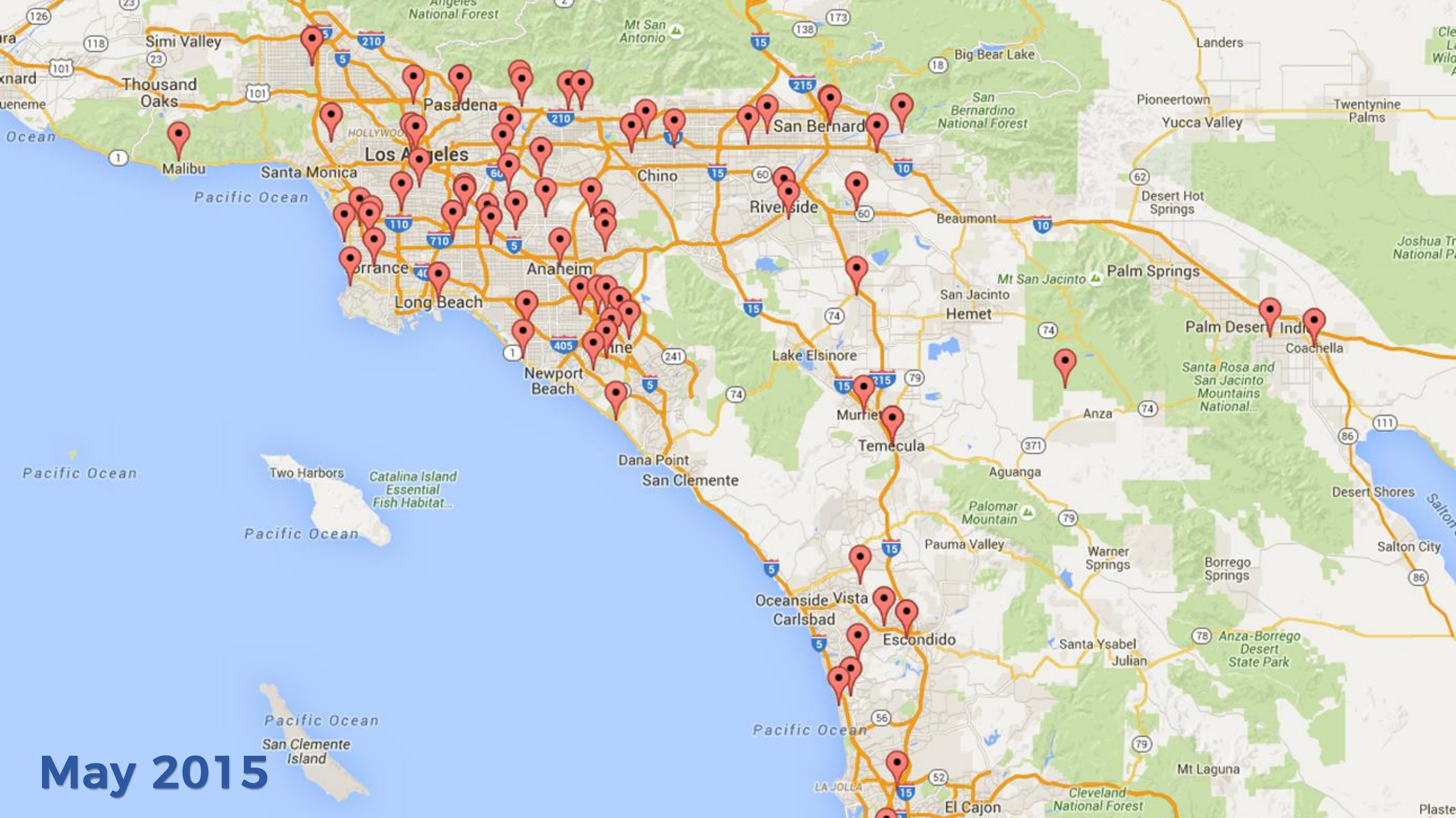
Simi Valley
Thousand Oaks
Malibu
Santa Monica
Pasadena
Los Angeles
Chino
San Bernardino
Riverside
Beaumont
Big Bear Lake
Landers
Pioneertown
Yucca Valley
Twentynine Palms
Desert Hot Springs
Palm Springs
Mt San Jacinto
San Jacinto
Hemet
Palm Desert
Indio
Coachella
Anaheim
Long Beach
Newport Beach
Lake Elsinore
Murrieta
Temecula
Anza
Aguanga
Dana Point
San Clemente
Two Harbors
Catalina Island Essential Fish Habitat...
Palomar Mountain
Pauma Valley
Warner Springs
Borrego Springs
Desert Shores
Salton City
Oceanside
Vista
Carlsbad
Escondido
Santa Ysabel
Julian
Anza-Borrego Desert State Park
Mt Laguna
El Cajon
Cleveland National Forest
San Clemente Island
Pacific Ocean
Santa Rosa and San Jacinto Mountains National...
Joshua Tree National Park
Angeles National Forest
Mt San Antonio
San Bernardino National Forest
HOLLYWOOD
LA JOLLA

May 2015

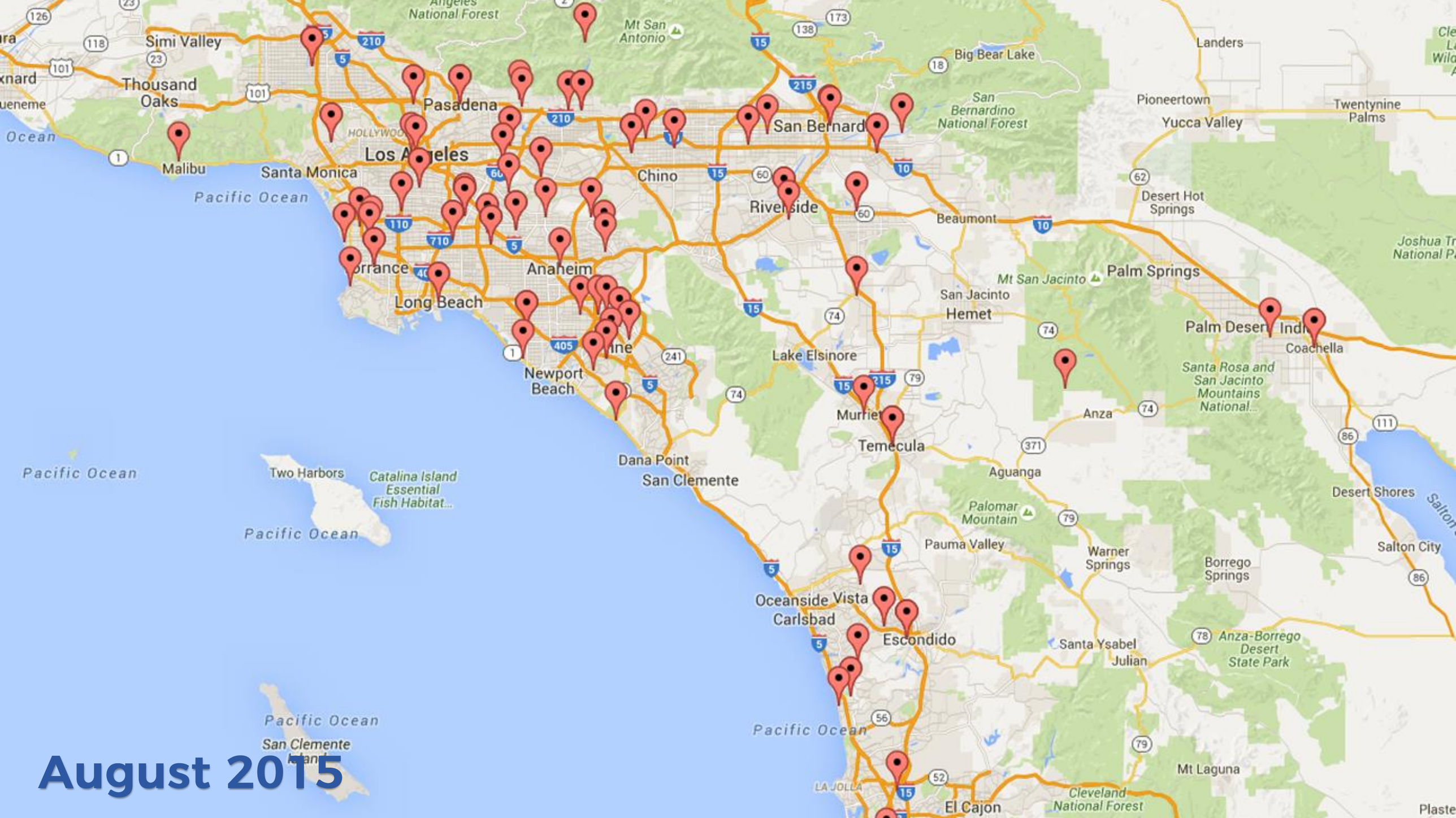
Simi Valley
Thousand Oaks
Malibu
Santa Monica
Pacific Ocean
Pasadena
Los Angeles
Chino
San Bernardino
Riverside
Big Bear Lake
San Bernardino National Forest
Landers
Pioneertown
Yucca Valley
Twentynine Palms
Desert Hot Springs
Beaumont
Anaheim
Long Beach
Newport Beach
Lake Elsinore
San Jacinto
Hemet
Mt San Jacinto
Palm Springs
Palm Desert
Coachella
Santa Rosa and San Jacinto Mountains National...
Anza
Temecula
Murrieta
Dana Point
San Clemente
Aguanga
Two Harbors
Catalina Island Essential Fish Habitat...
Palomar Mountain
Pauma Valley
Warner Springs
Borrego Springs
Desert Shores
Salton City
Oceanside
Vista
Carlsbad
Escondido
Santa Ysabel
Julian
Anza-Borrego Desert State Park
San Clemente Island
Mt Laguna
Cleveland National Forest
El Cajon
LA JOLLA

August 2015

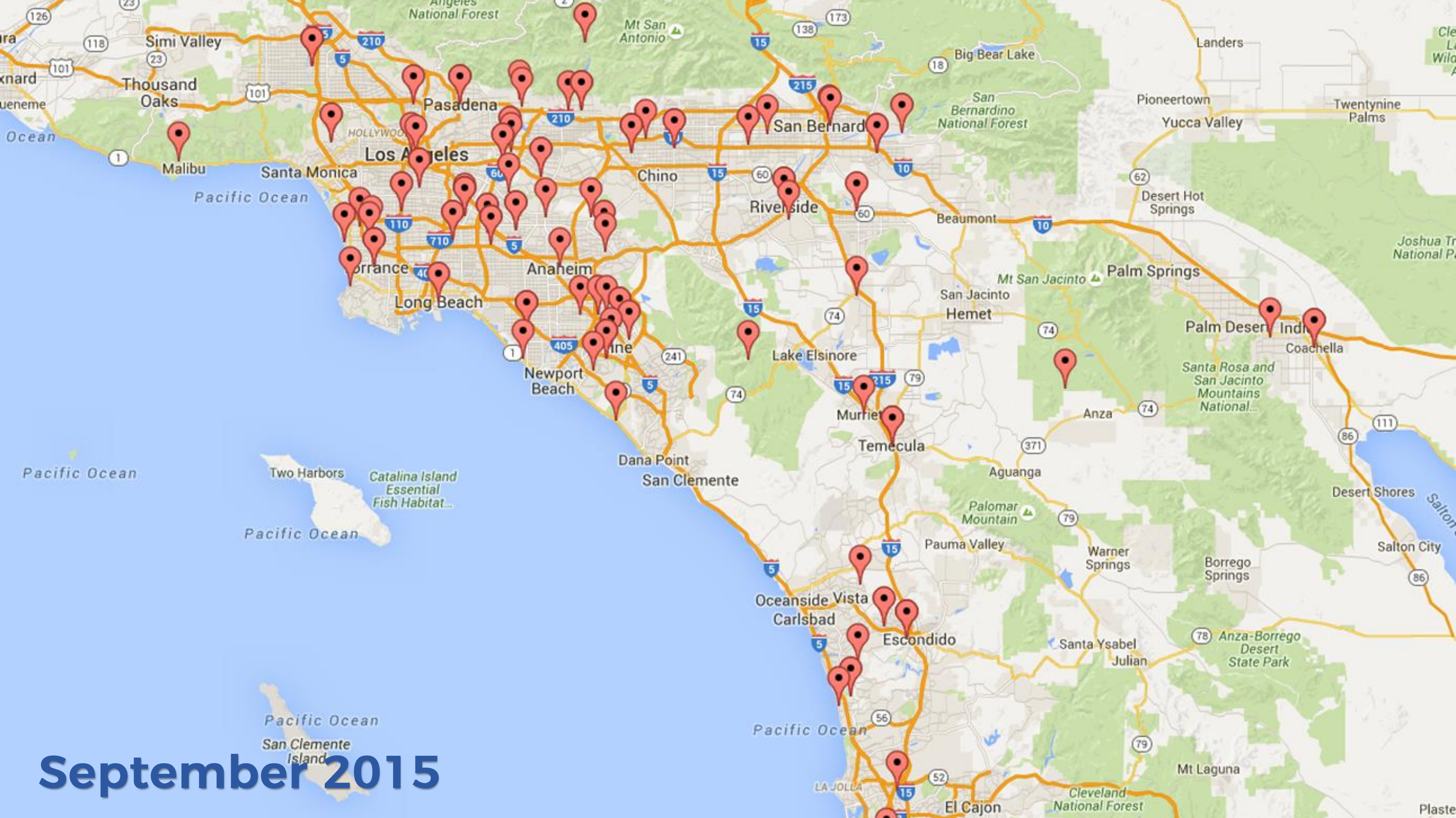

September 2015

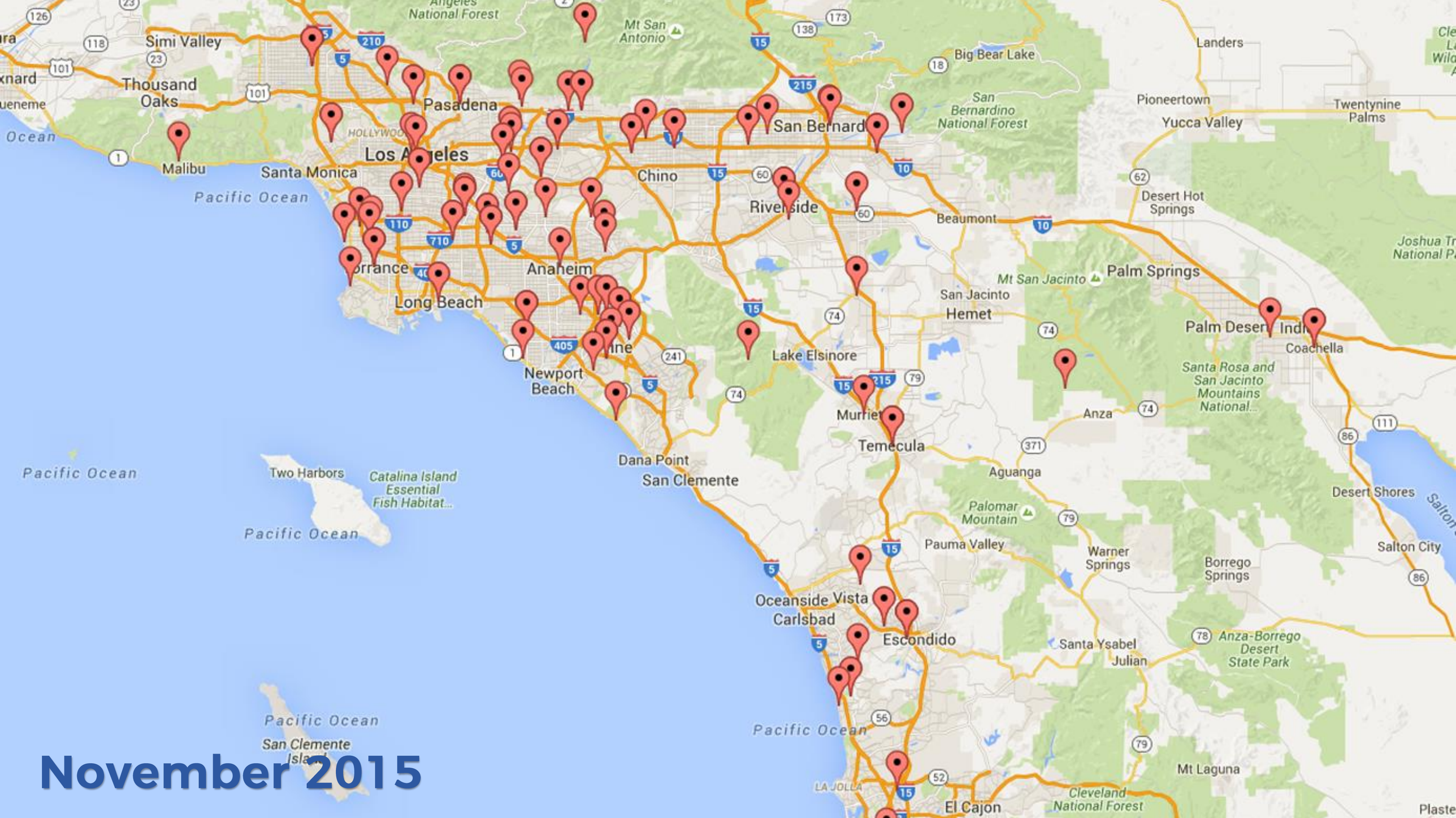

November 2015

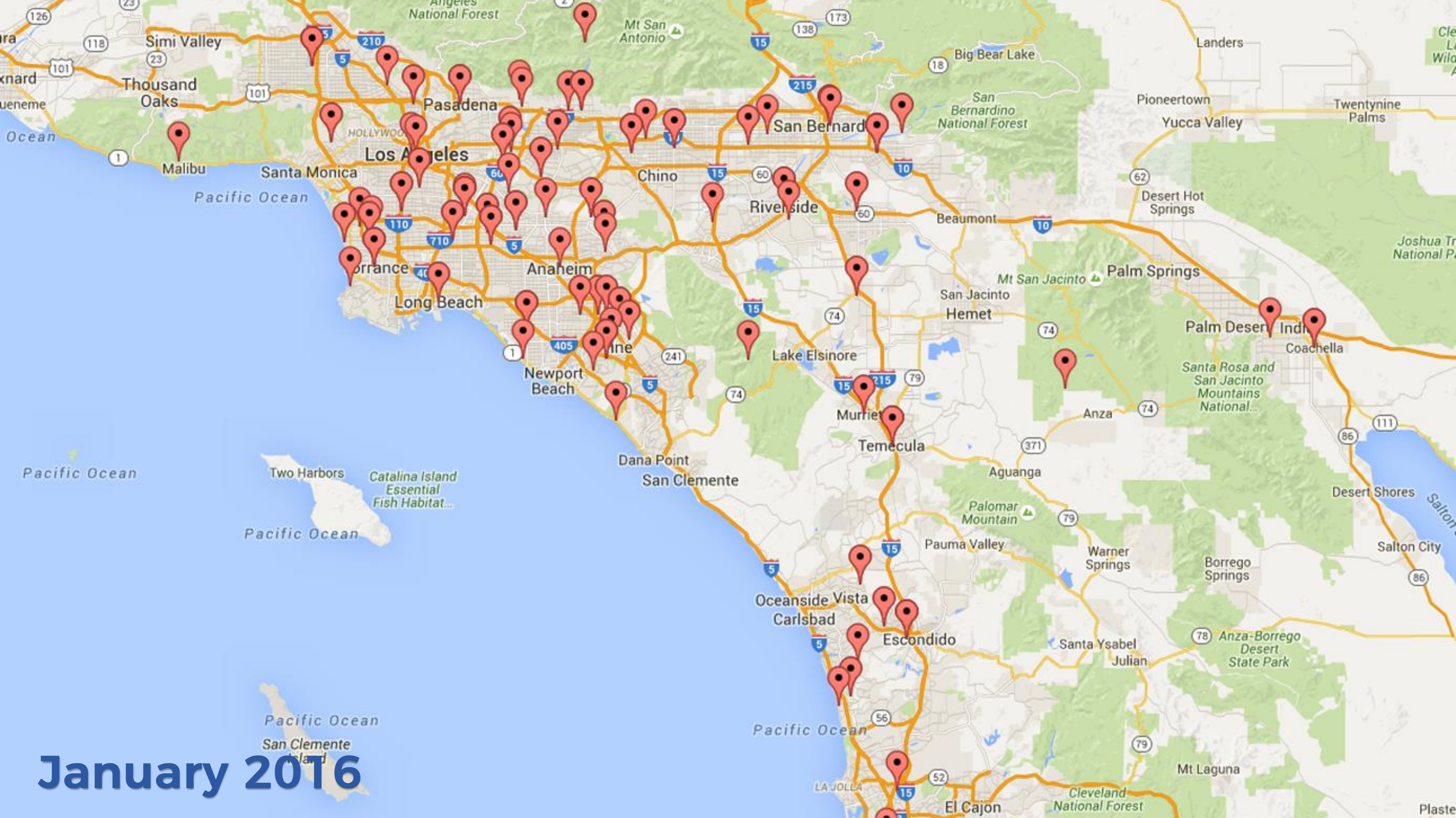

January 2016

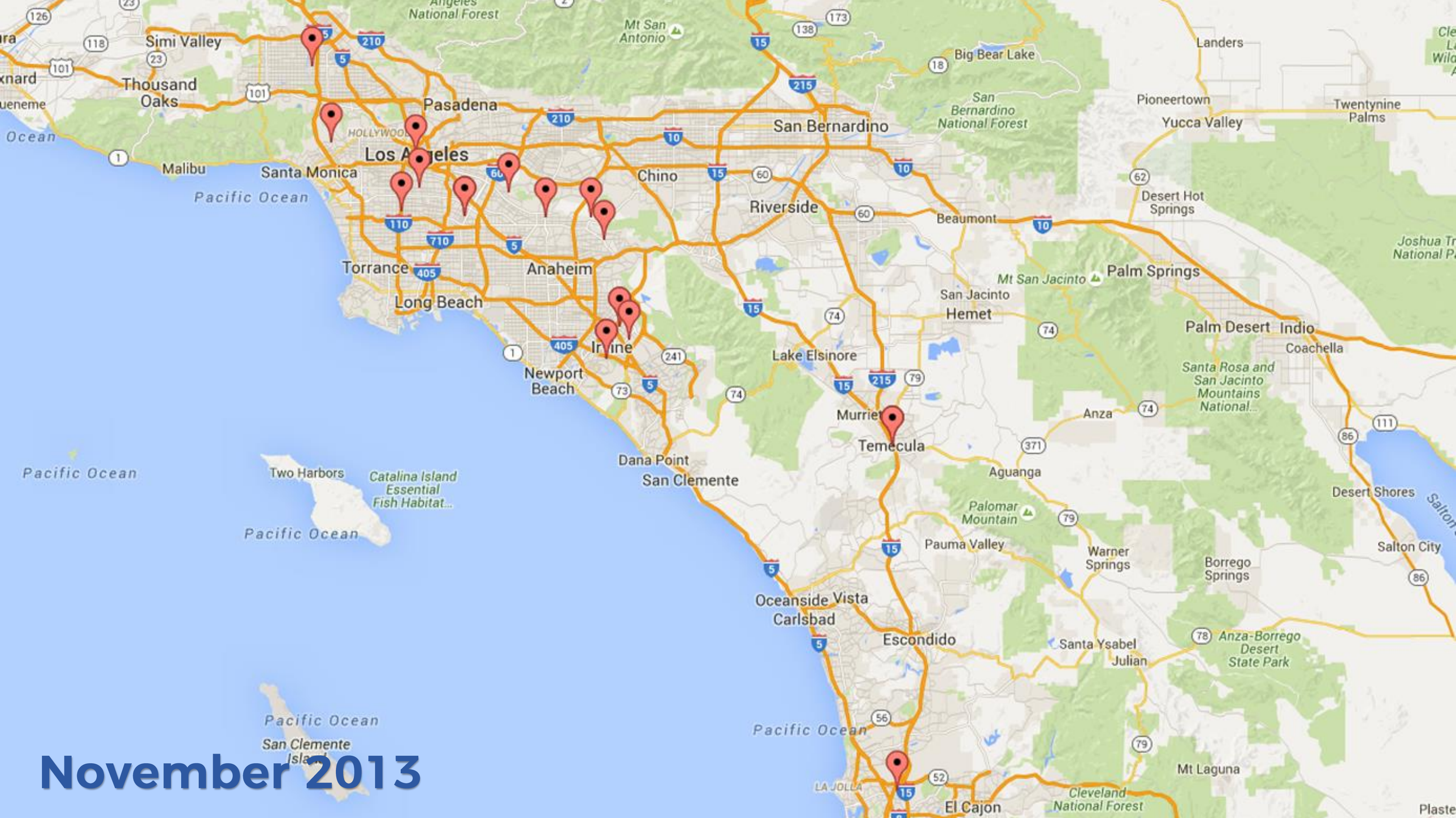

November 2013

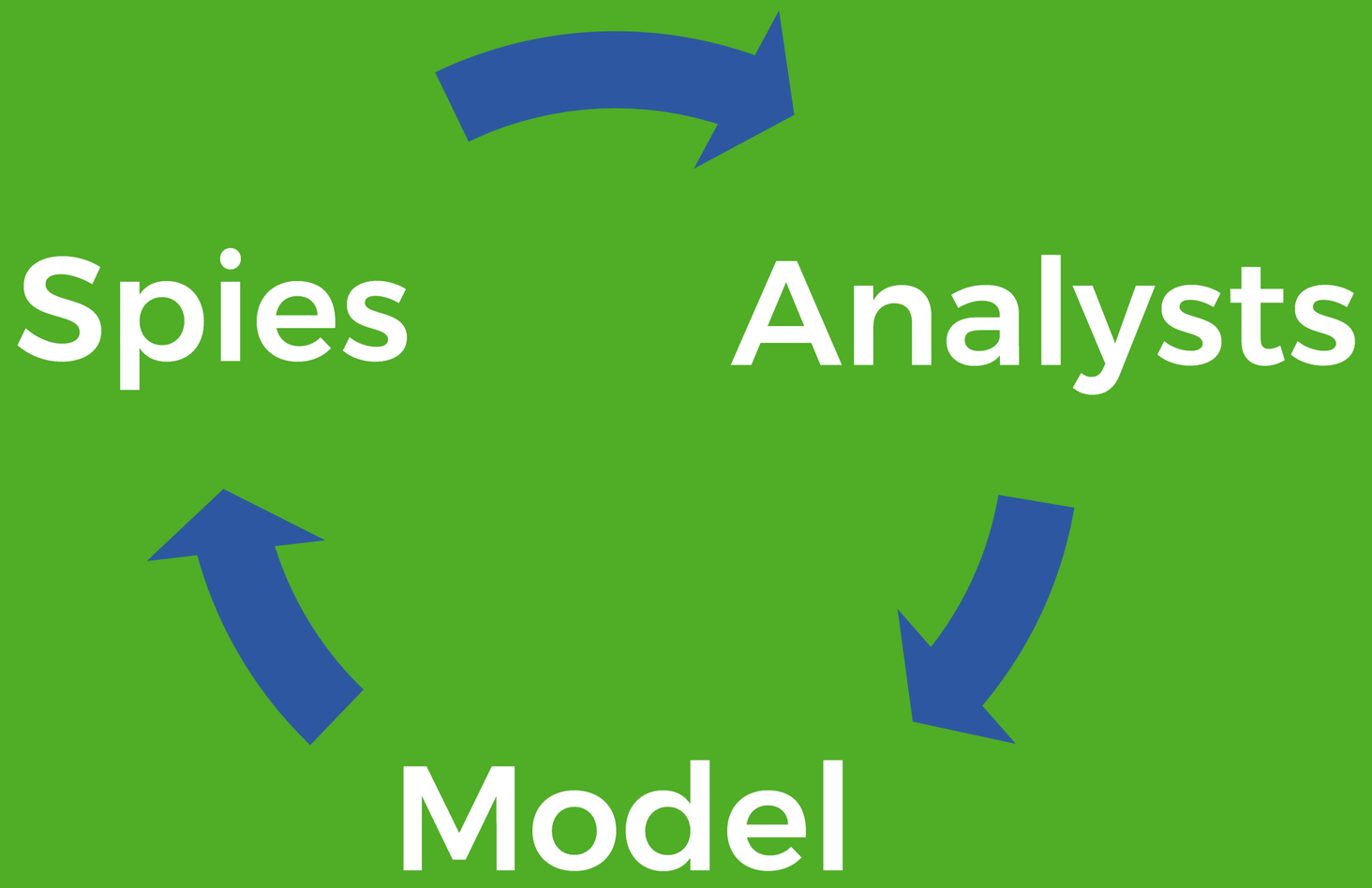
Spies
Analysts
Model

All models are wrong, but some are useful.

GEORGE E. P. BOX

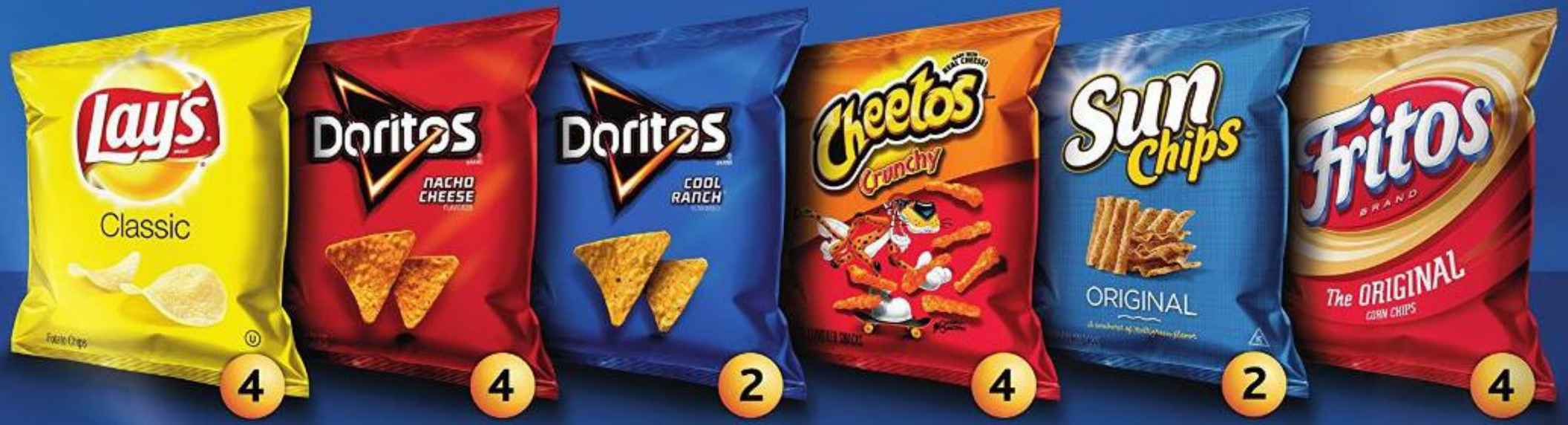

Classic Mix 20 Singles

LAY'S® Classic Potato Chips, DORITOS® Nacho Cheese Flavored Tortilla Chips, DORITOS® COOL RANCH® Flavored Tortilla Chips, CHEETOS® Crunchy Cheese Flavored Snacks, SUNCHIPS® Original Multigrain Snacks, FRITOS® Original Corn Chips (All 1 OZ. Each)

20 INDIVIDUAL BAGS: 1 OZ. EACH, TOTAL NET WT. 20 OZ. (1 LB. 4 OZ.) 567 g

⚠ WARNING: PREVENT ENTANGLEMENT AND STRANGULATION. KEEP THIS BAG AWAY FROM YOUNG CHILDREN. IT IS NOT A TOY.

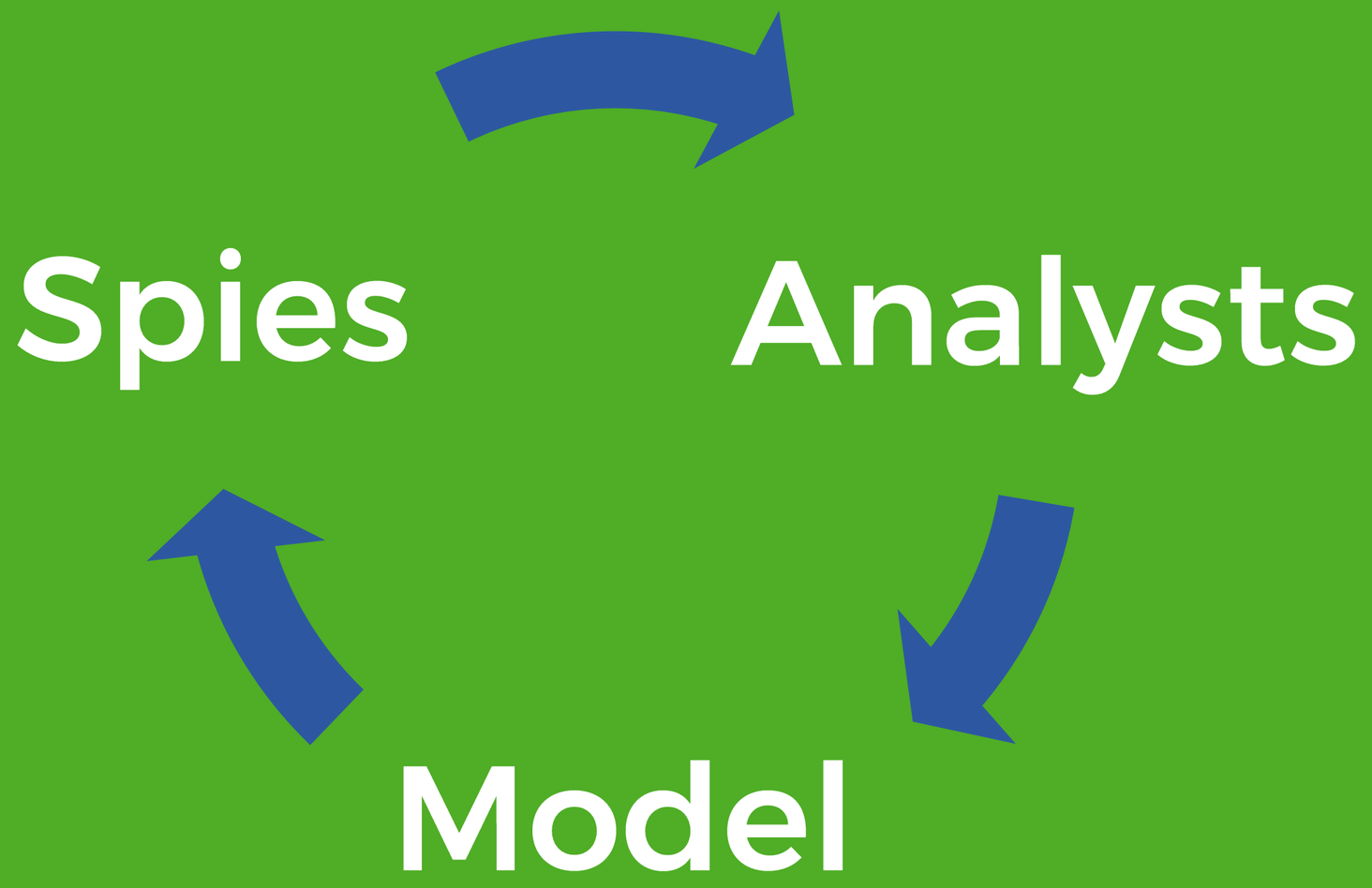
Spies
Analysts
Model

THINKING TIME

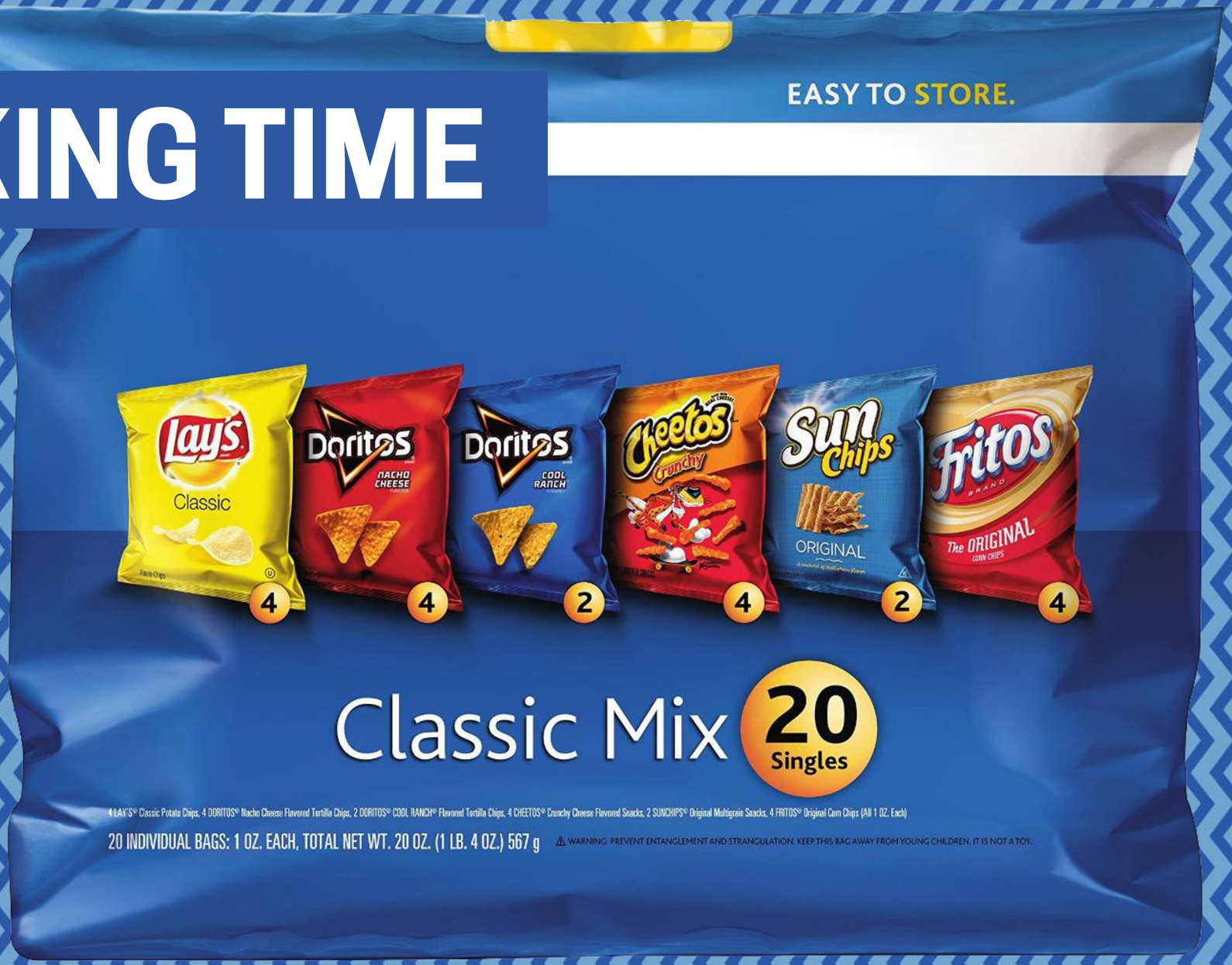

RobertKaplinsky.com

Robert Kaplinsky
@robertkaplinsky

Hey #MTBoS, can you do me a favor and complete this 3 question anonymous survey about your favorite chips? I need data for a presentation. Please RT.
goo.gl/forms/etPtujIl… #iteachmath

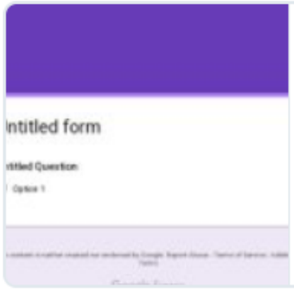

Favorite Chips
Please complete this anonymous survey. I'll be using this data in a presentation.
docs.google.com

8:05 PM - 4 Feb 2018

63 Retweets **45** Likes

18 63 45

Favorite Chips (Responses)

File Edit View Insert Format Data Tools Form Add-ons Help

Comments Share

100% $ % .0 .00 123 Arial 10

fx Timestamp

	A	B	C	D	E	F	G	H
1	Timestamp	Lays (Classic)	Doritos (Nacho Cheese)	Doritos (Cool Ranch)	Cheetos (Crunchy)	Sun Chips (Original)	Fritos (Original)	Time Zone
2	2/4/2018 20:06:53	6	5	4	2	3	1	Central Time Zone
3	2/4/2018 20:06:55	1	5	6	3	2	4	Eastern Time Zone
4	2/4/2018 20:06:56	5	2	1	3	6	4	Central Time Zone
5	2/4/2018 20:06:57	2	1	6	3	5	4	Pacific Time Zone
6	2/4/2018 20:07:36	4	1	2	3	5	6	Pacific Time Zone
7	2/4/2018 20:08:02	5	1	6	4	2	3	Pacific Time Zone
8	2/4/2018 20:08:05	6	2	4	3	5	1	Pacific Time Zone
9	2/4/2018 20:08:07	4	2	1	5	3	6	Pacific Time Zone
10	2/4/2018 20:08:29	5	3	4	1	6	2	Central Time Zone
11	2/4/2018 20:08:56	4	5	6	1	2	3	Central Time Zone
12	2/4/2018 20:09:54	5	6	5	6	5	4	Pacific Time Zone
13	2/4/2018 20:10:01	4	2	3	1	5	6	Pacific Time Zone
14	2/4/2018 20:10:04	6	2	3	1	5	4	Central Time Zone
15	2/4/2018 20:10:04	3	5	6	1	4	2	Central Time Zone
16	2/4/2018 20:10:05	4	2	6	1	3	5	Eastern Time Zone
17	2/4/2018 20:10:06	3	2	6	5	1	2	Pacific Time Zone
18	2/4/2018 20:10:10	4	2	6	3	5	1	Mountain Time Zone
19	2/4/2018 20:10:12	3	1	5	6	2	4	Eastern Time Zone
20	2/4/2018 20:10:26	5	3	6	2	4	1	Pacific Time Zone

Sheet3

Explore

THINKING TIME

- The available data includes:
  - Lays, Nacho Cheese Doritos, Cool Ranch Doritos, Cheetos, Sun Chips, and Fritos ranked from 1 to 6
  - Geographic region: West, Central, or Eastern

ANALYSTS' JOB FOR THE TOP 1

1. Count all the first place votes for each chip type.
2. Divide the total first place votes for each chip type by the total number of votes.
3. Multiply that fraction by 20 to find how many bags there would be in a twenty pack, rounding as necessary.

ANALYSTS' EXAMPLE

ANALYSTS' JOB FOR THE TOP 4

1. Count all the first, second, third, and fourth place votes for each chip type.
2. Multiply the first place votes by four, the second place votes by three, the third place votes by two, and the fourth place votes by one.
3. Add the weighted votes for each chip type and divide by the total number of weighted votes.
4. Divide the weighted votes for each chip type by the total number of votes.
5. Multiply that fraction by 20 to find how many bags there would be in a twenty pack, rounding as necessary.

ANALYSTS' EXAMPLE

CHIP BAG RESULTS

GOALS

- ☑ HOW DO WE MAKE SENSE OF MATH MODELING?
- ❑ IS IT JUST ANSWERING QUESTIONS?
- ❑ HOW DO YOU PROFIT FROM MATH MODELING?
- ❑ HOW DO WE HELP OUR STUDENTS IMPROVE?
- ❑ WHERE CAN WE FIND MORE RESOURCES?

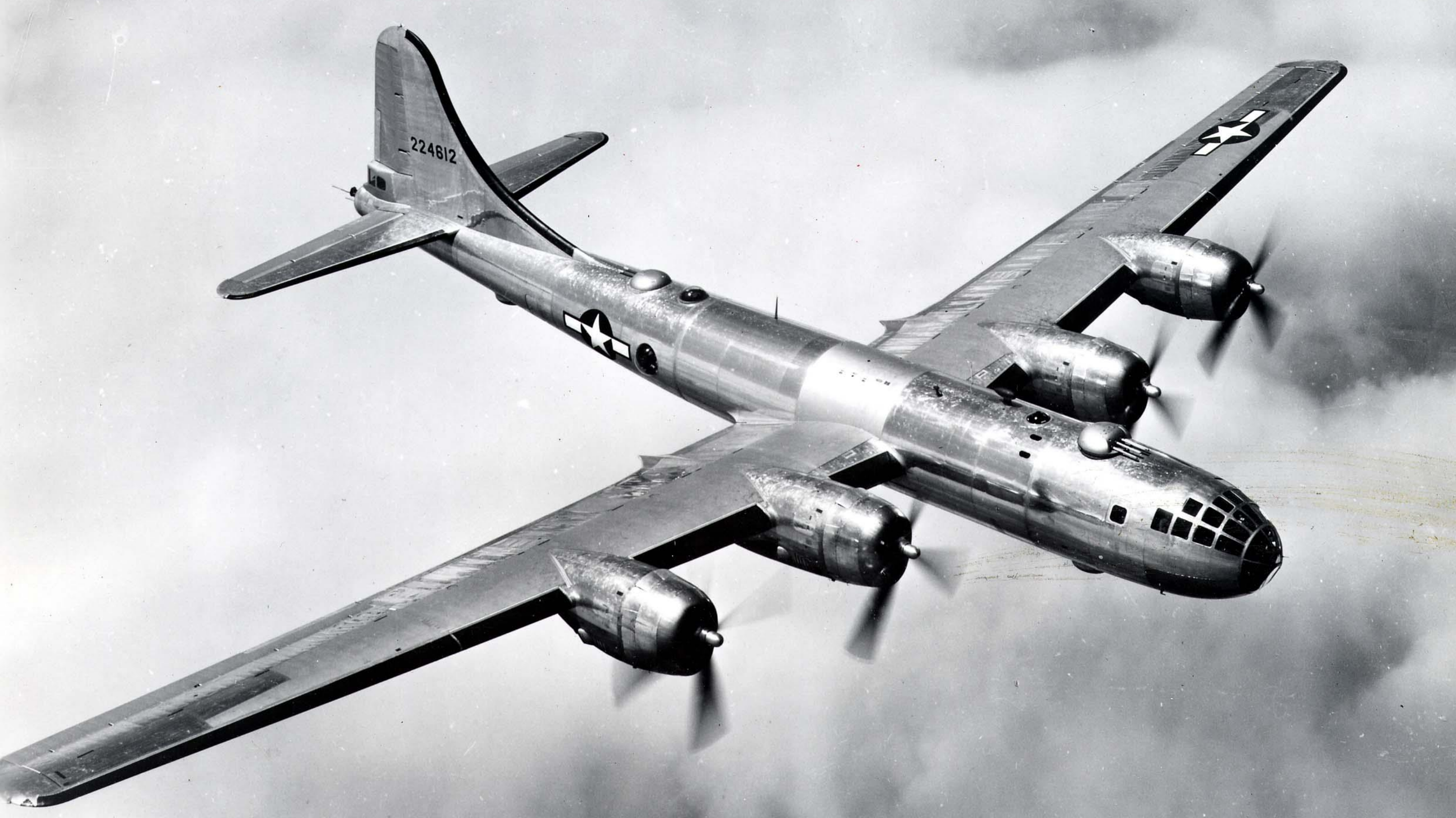
224612

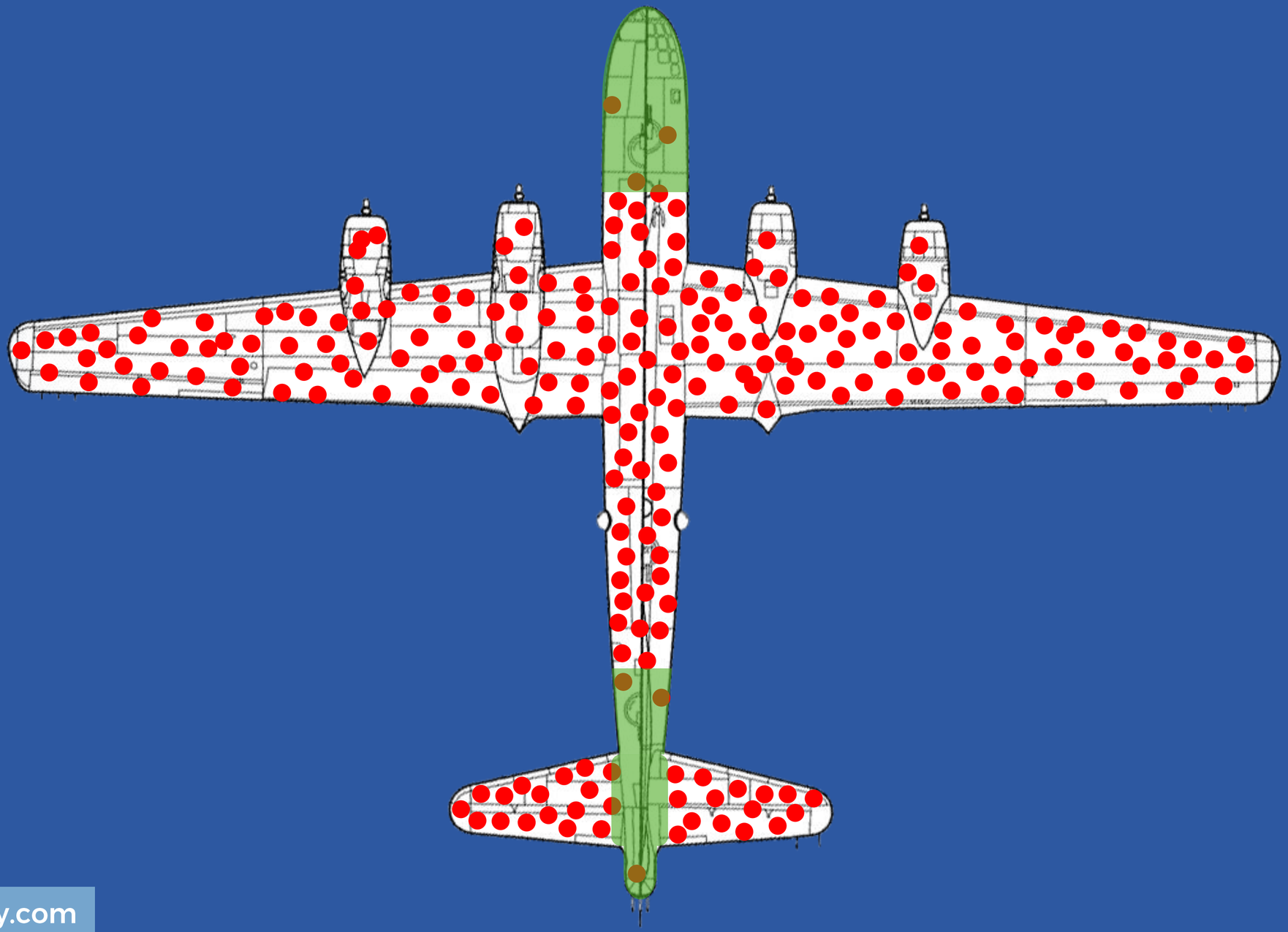

- ~~How do we protect our planes?~~
- ~~Which parts of the plane are being hit by the most bullets?~~
- Which parts of the plane are the most critical to protect?

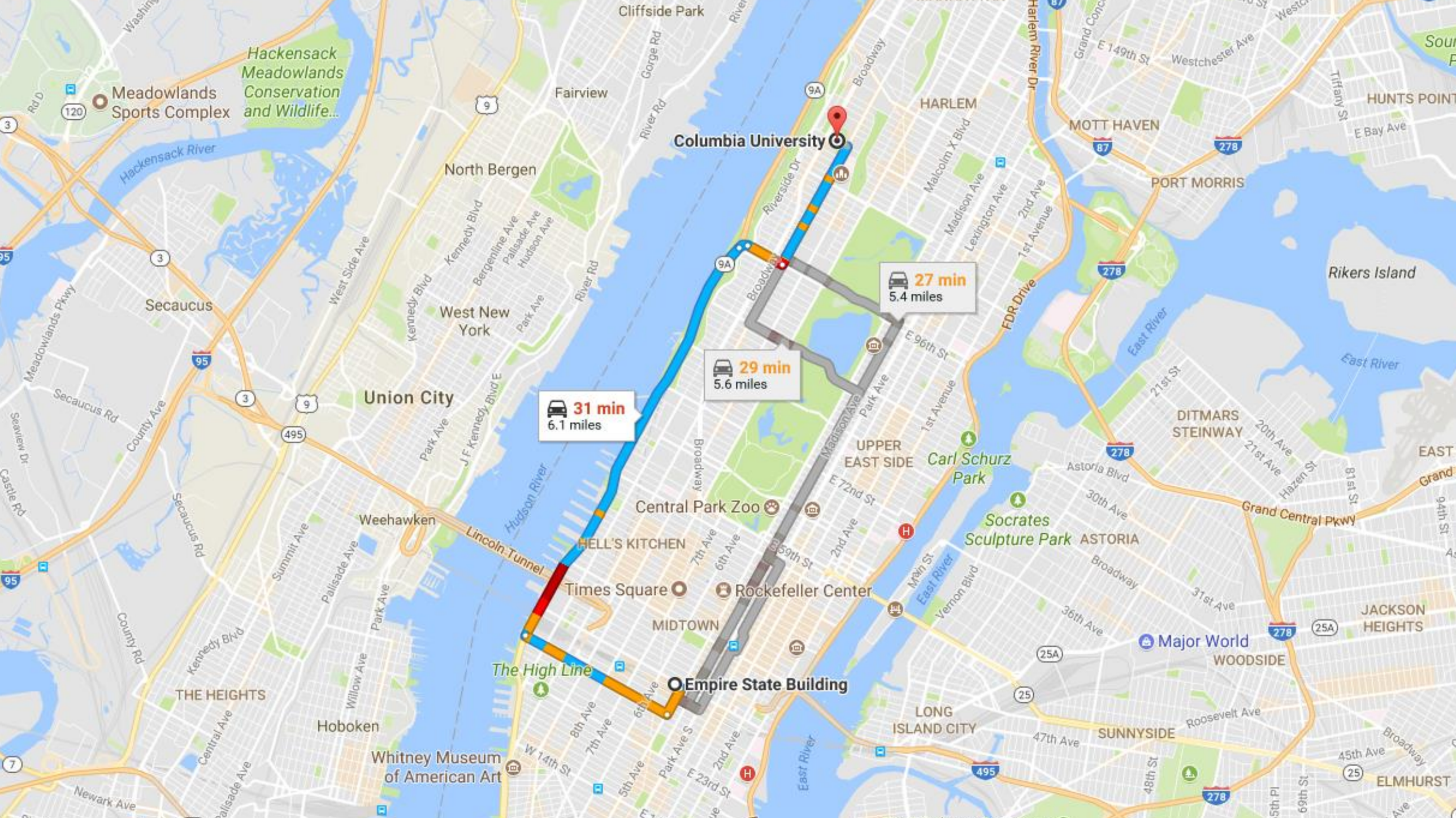
Columbia University
Empire State Building
31 min
6.1 miles
29 min
5.6 miles
27 min
5.4 miles
Hackensack River
Meadowlands Sports Complex
Hackensack Meadowlands Conservation and Wildlife...
Cliffside Park
Fairview
North Bergen
Secaucus
West New York
Union City
Weehawken
Hoboken
THE HEIGHTS
Whitney Museum of American Art
Hudson River
Lincoln Tunnel
HELL'S KITCHEN
Times Square
The High Line
Central Park Zoo
Rockefeller Center
MIDTOWN
HARLEM
UPPER EAST SIDE
Carl Schurz Park
MOTT HAVEN
PORT MORRIS
Rikers Island
East River
FDR Drive
Harlem River Dr
DITMARS STEINWAY
Socrates Sculpture Park
ASTORIA
Major World
WOODSIDE
JACKSON HEIGHTS
LONG ISLAND CITY
SUNNYSIDE
ELMHURST
HUNTS POINT
Grand Central Pkwy

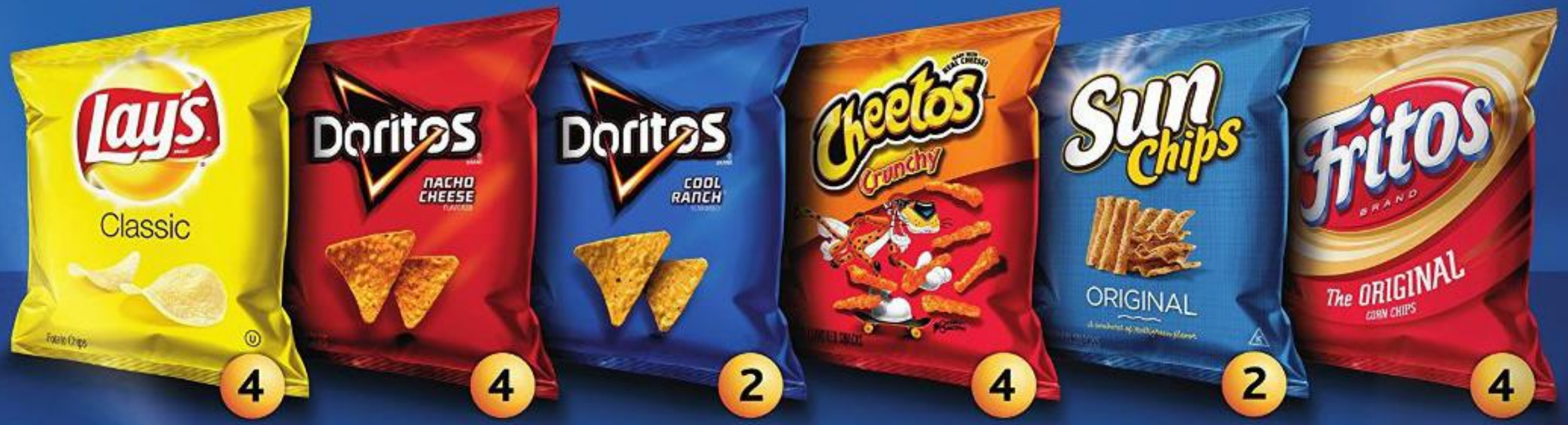

- ~~How do we find the fastest route for each customer?~~
- How do we find the fastest route for each customer without impacting our other customers?

Classic Mix 20 Singles

4 LAY'S® Classic Potato Chips, 4 DORITOS® Nacho Cheese Flavored Tortilla Chips, 2 DORITOS® COOL RANCH® Flavored Tortilla Chips, 4 CHEETOS® Crunchy Cheese Flavored Snacks, 2 SUNCHIPS® Original Multigrain Snacks, 4 FRITOS® Original Corn Chips (All 1 OZ. Each)

20 INDIVIDUAL BAGS: 1 OZ. EACH, TOTAL NET WT. 20 OZ. (1 LB. 4 OZ.) 567 g

⚠ WARNING: PREVENT ENTANGLEMENT AND STRANGULATION. KEEP THIS BAG AWAY FROM YOUNG CHILDREN. IT IS NOT A TOY.

- ~~How many of each flavor should we put in a package?~~
- ~~How many of each flavor should we put in a package for each region?~~
- How can we determine if the extra cost of creating different packages will make us more money?

Mathematically proficient students who can apply what they know are comfortable making assumptions and approximations to simplify a complicated situation, realizing that these may need revision later.

CCSS MATH PRACTICE 4

They routinely interpret their mathematical results in the context of the situation and reflect on whether the results make sense, possibly improving the model if it has not served its purpose.

CCSS MATH PRACTICE 4

GOALS

- ☑ HOW DO WE MAKE SENSE OF MATH MODELING?
- ☑ IS IT JUST ANSWERING QUESTIONS?
- ❑ HOW DO YOU PROFIT FROM MATH MODELING?
- ❑ HOW DO WE HELP OUR STUDENTS IMPROVE?
- ❑ WHERE CAN WE FIND MORE RESOURCES?

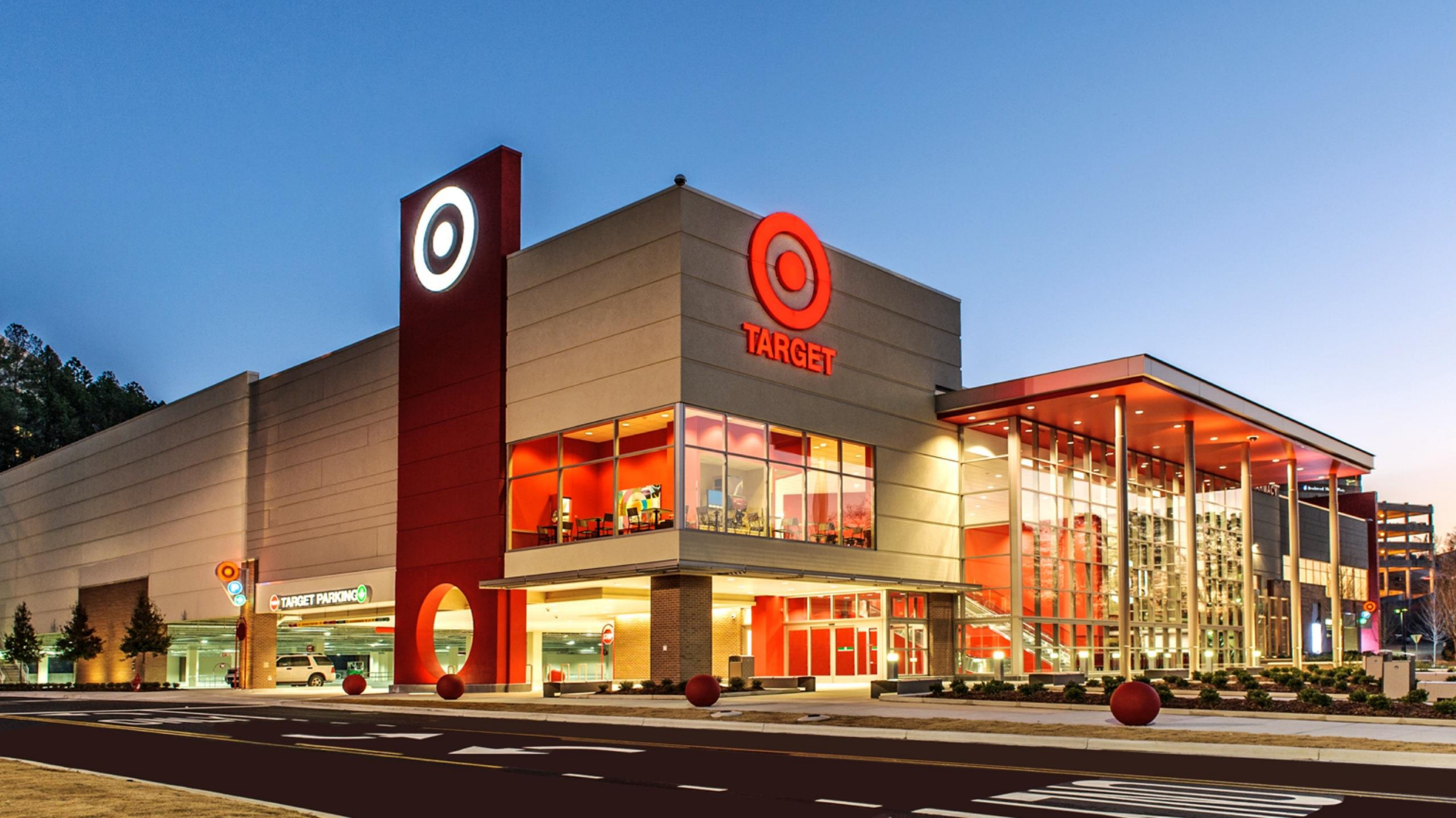

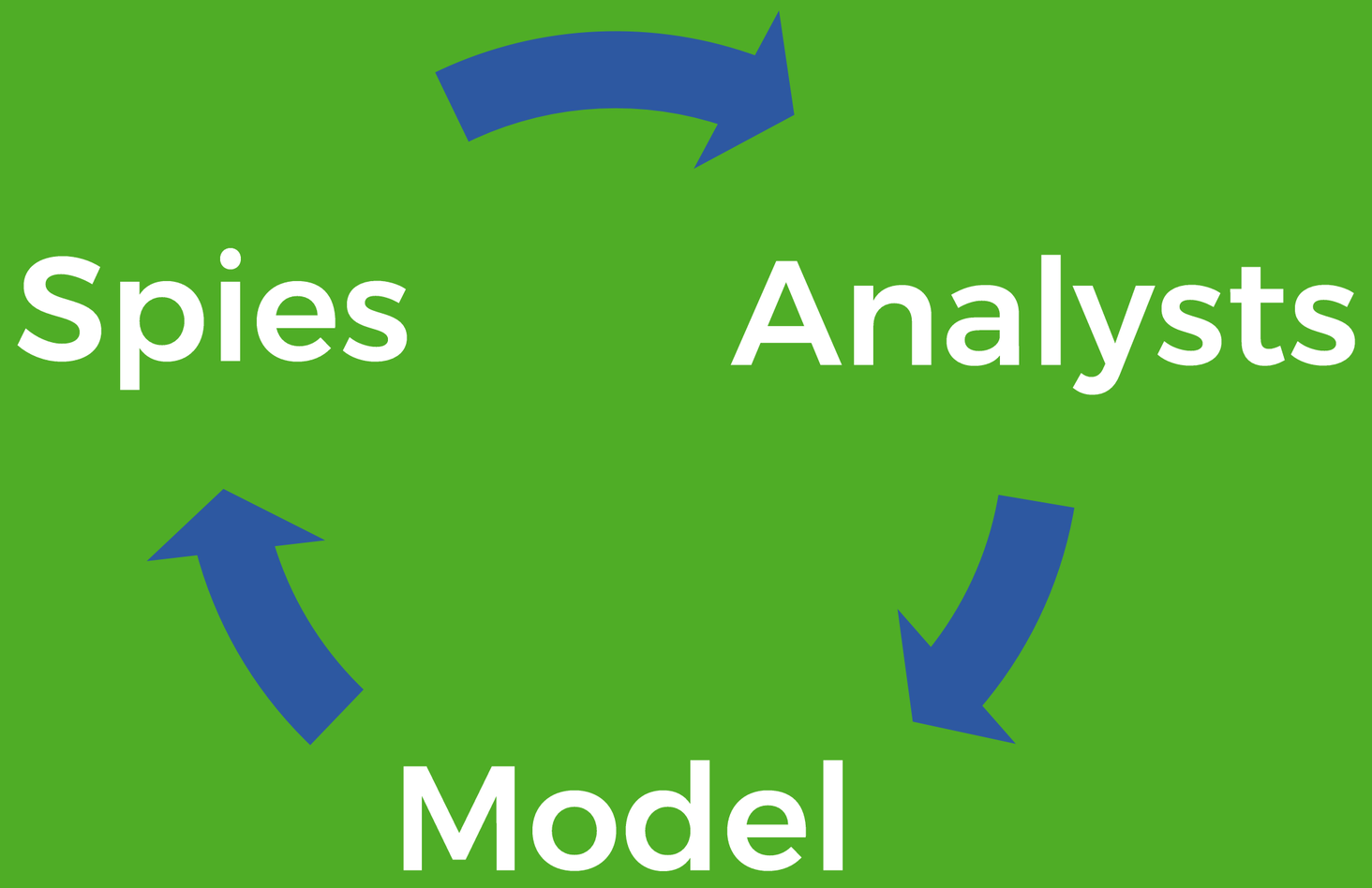

TARGET
TARGET PARKING

Spies
Analysts
Model

They used 25 products for a pregnancy prediction' score including:

- unscented lotion
- mineral supplements
- cotton balls

Source: New York Times

ANALYSTS' EXAMPLE

1. Add the number of bottles of unscented lotion, jars of mineral supplements, and bags of cotton balls.
2. Multiply that times the day of the week.
3. Click your heels twice.
4. Repeat the phrase "There's no place like home!"

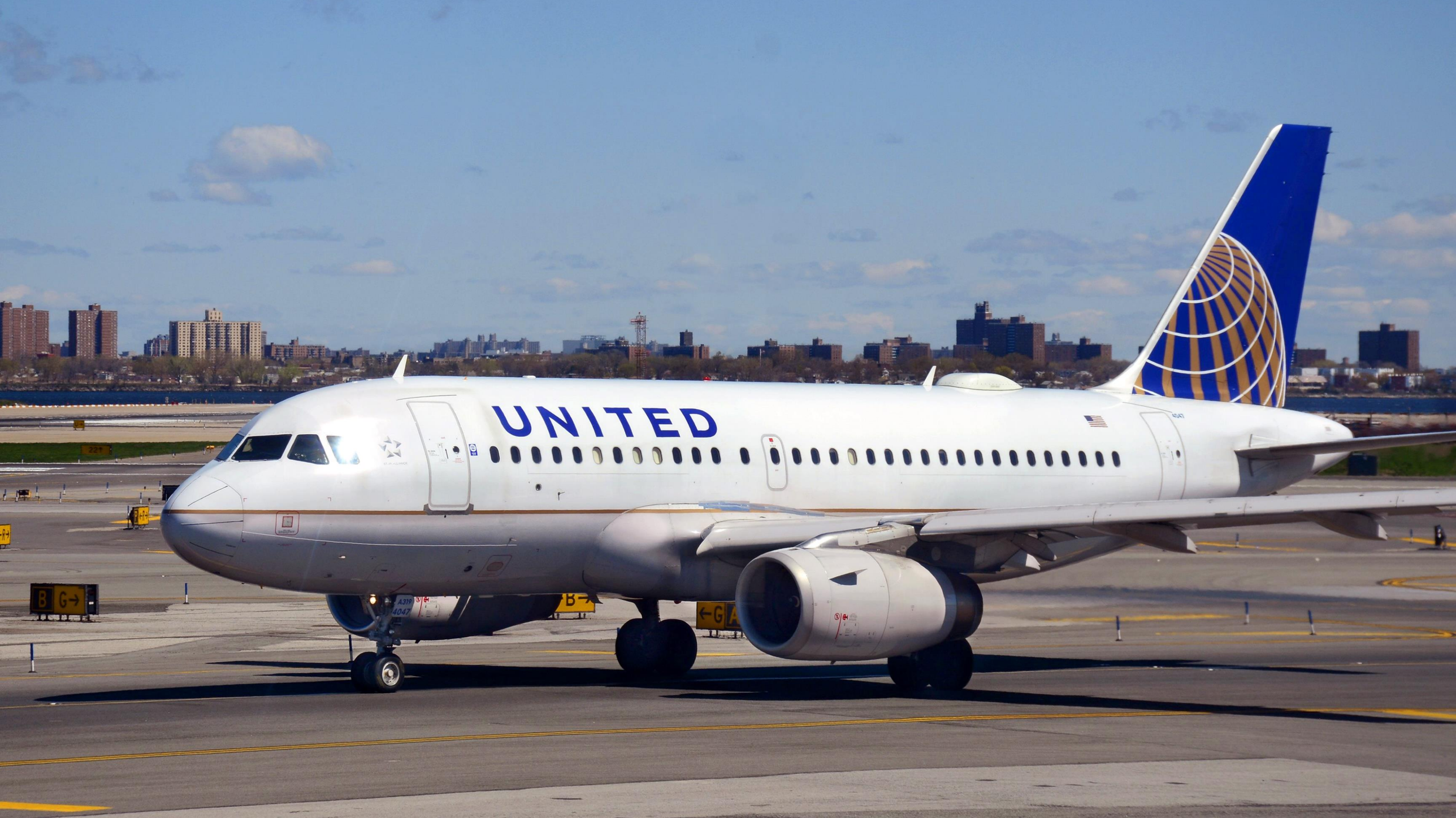
UNITED

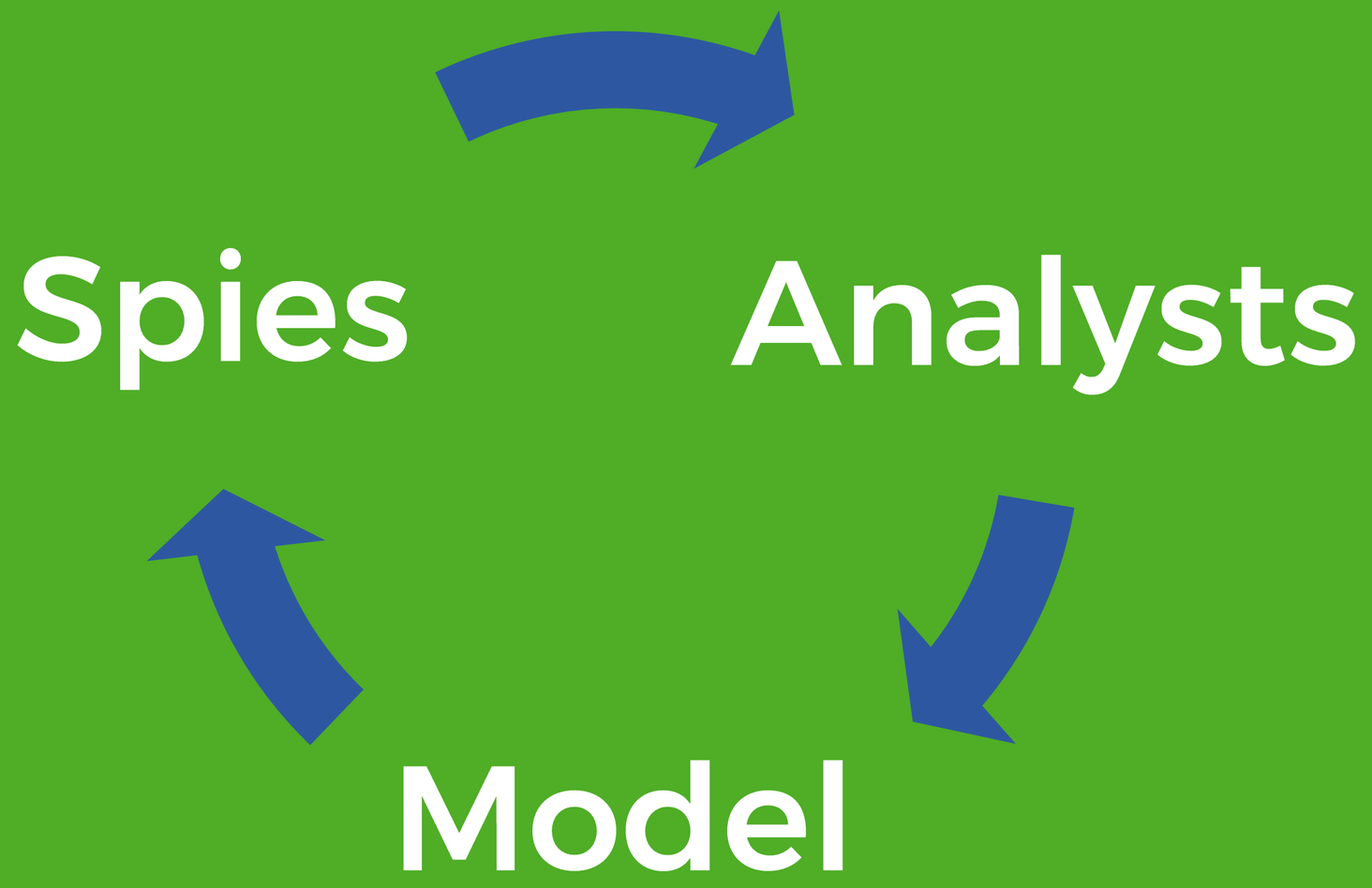
Spies
Analysts
Model

Priority is determined by:

- passenger's fare class
- itinerary
- frequent flyer program membership
- check-in time

Source: United Airlines

Search

Robert | Home

Robert Kaplinsky

News Feed

Messenger

Watch

Marketplace

Explore

Pages

Events

Groups

Friend Lists

On This Day 3

Insights

Games 7

Fundraisers

Live Video

Pokes

See More...

Create

Ad · Page · Group · Event · Fundraiser

Make Post | Photo/Video Album | Live Video

What's on your mind, Robert?

Photo/Video | Feeling/Activity | ...

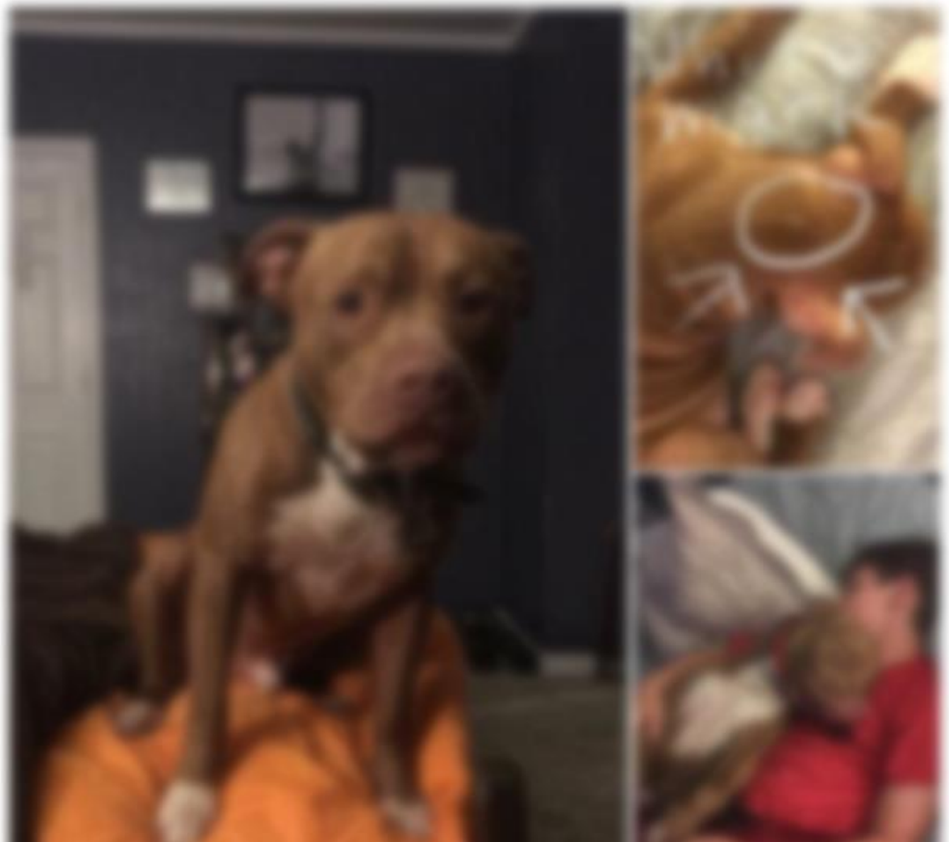

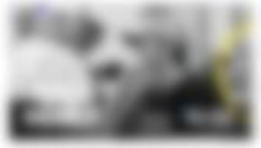

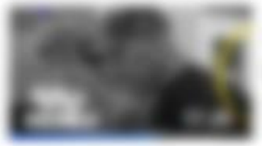

Trending

Watchlist: Latest Episodes

See All

Sponsored | Create Ad

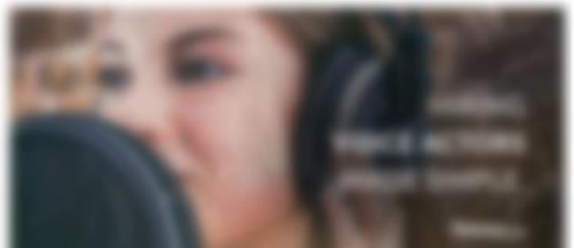

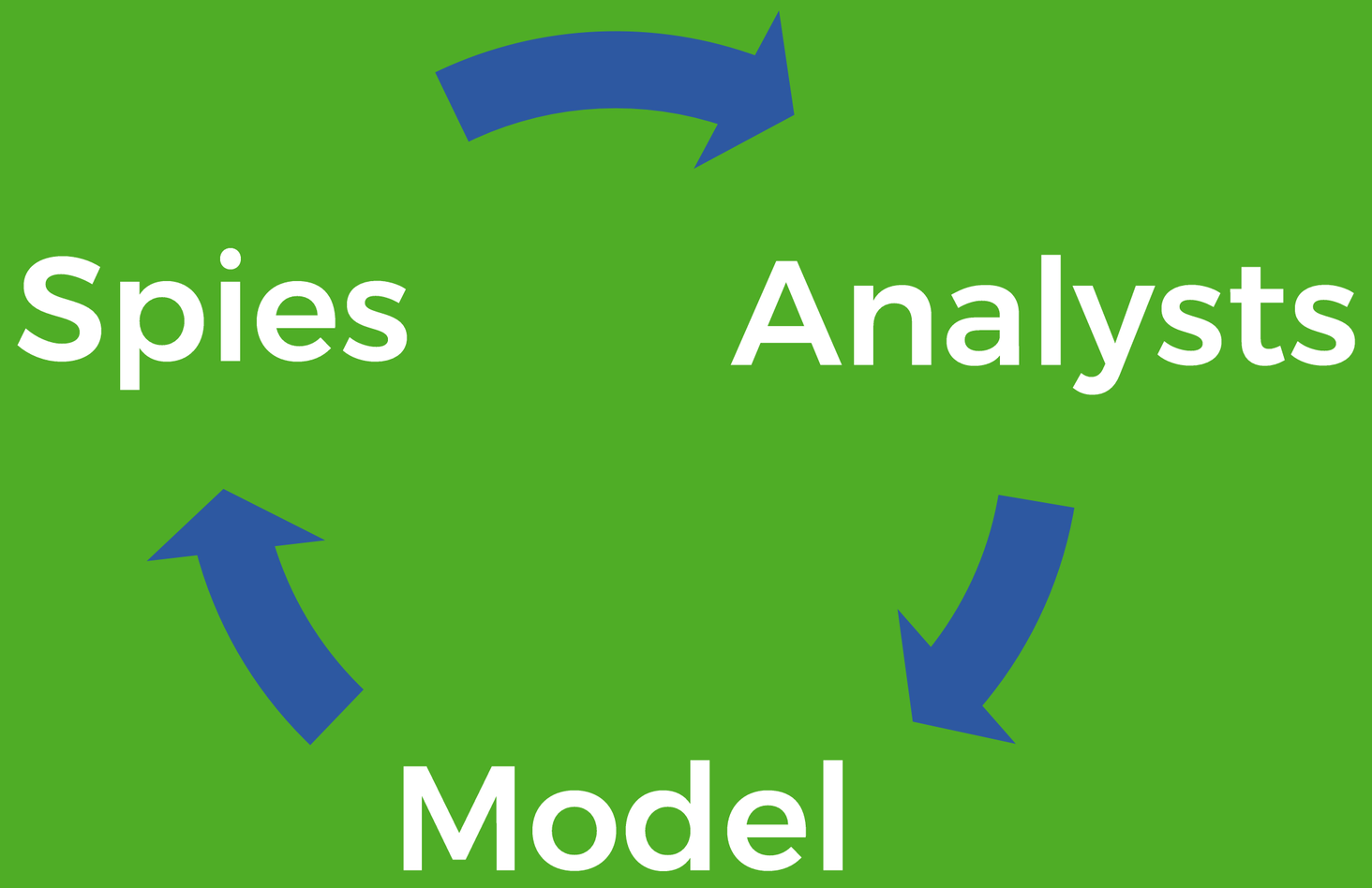
Spies
Analysts
Model

The stories that show in your News Feed are influenced by:

- friends you interact with the most
- the number of comments and likes a post receives
- what kind of story it is (ex: photo, video, status update)

Source: Facebook

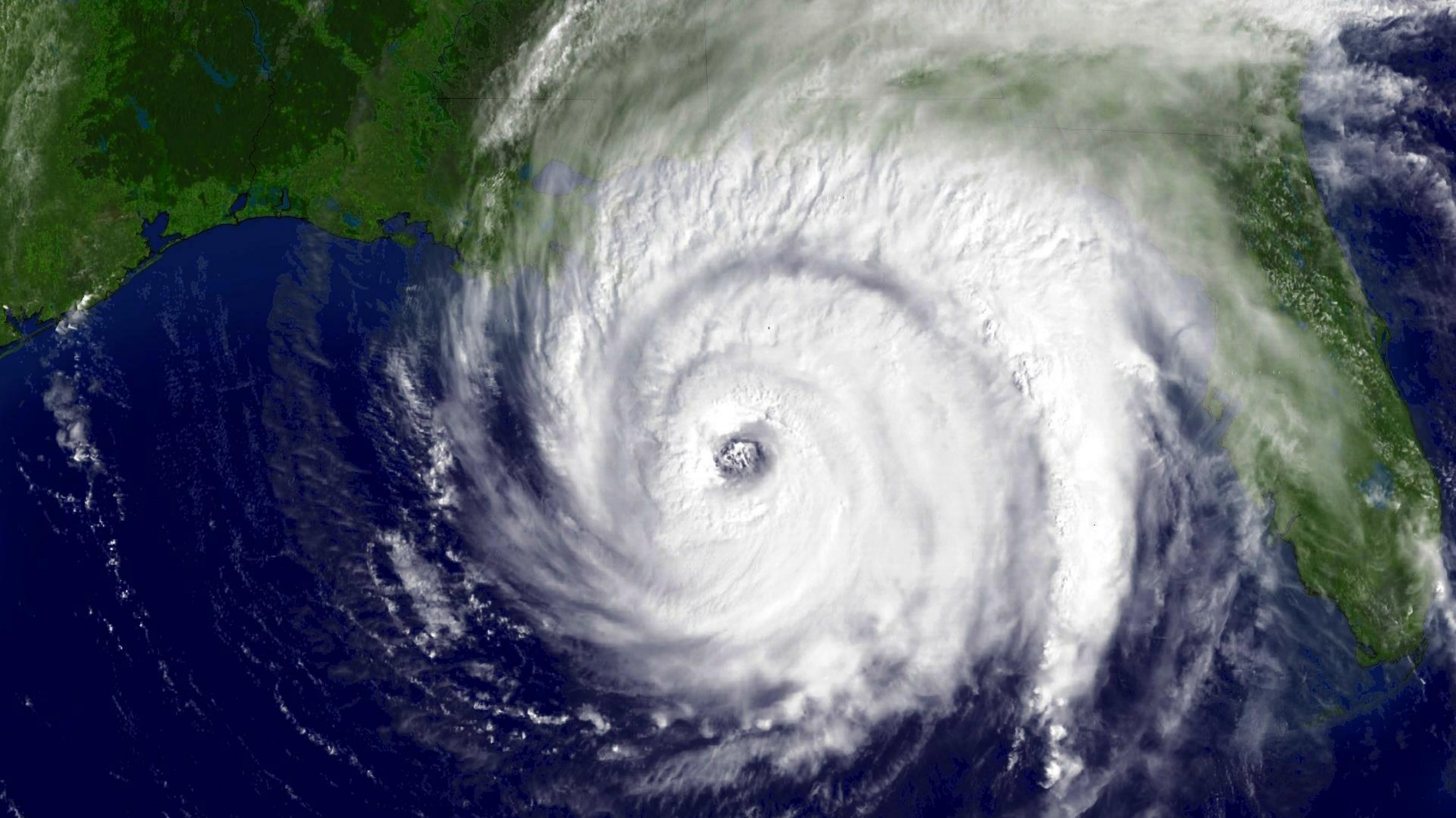

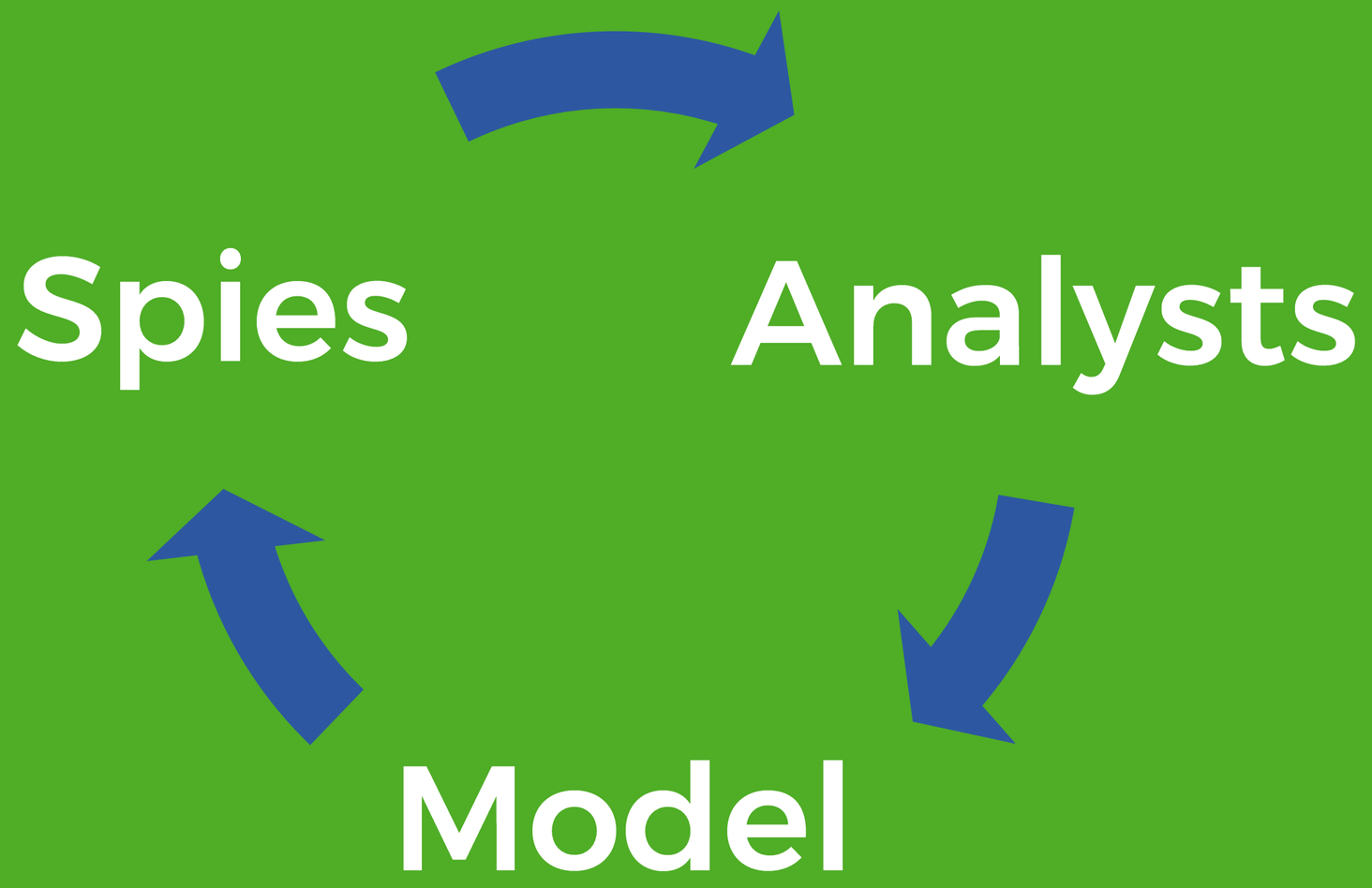
Spies
Analysts
Model

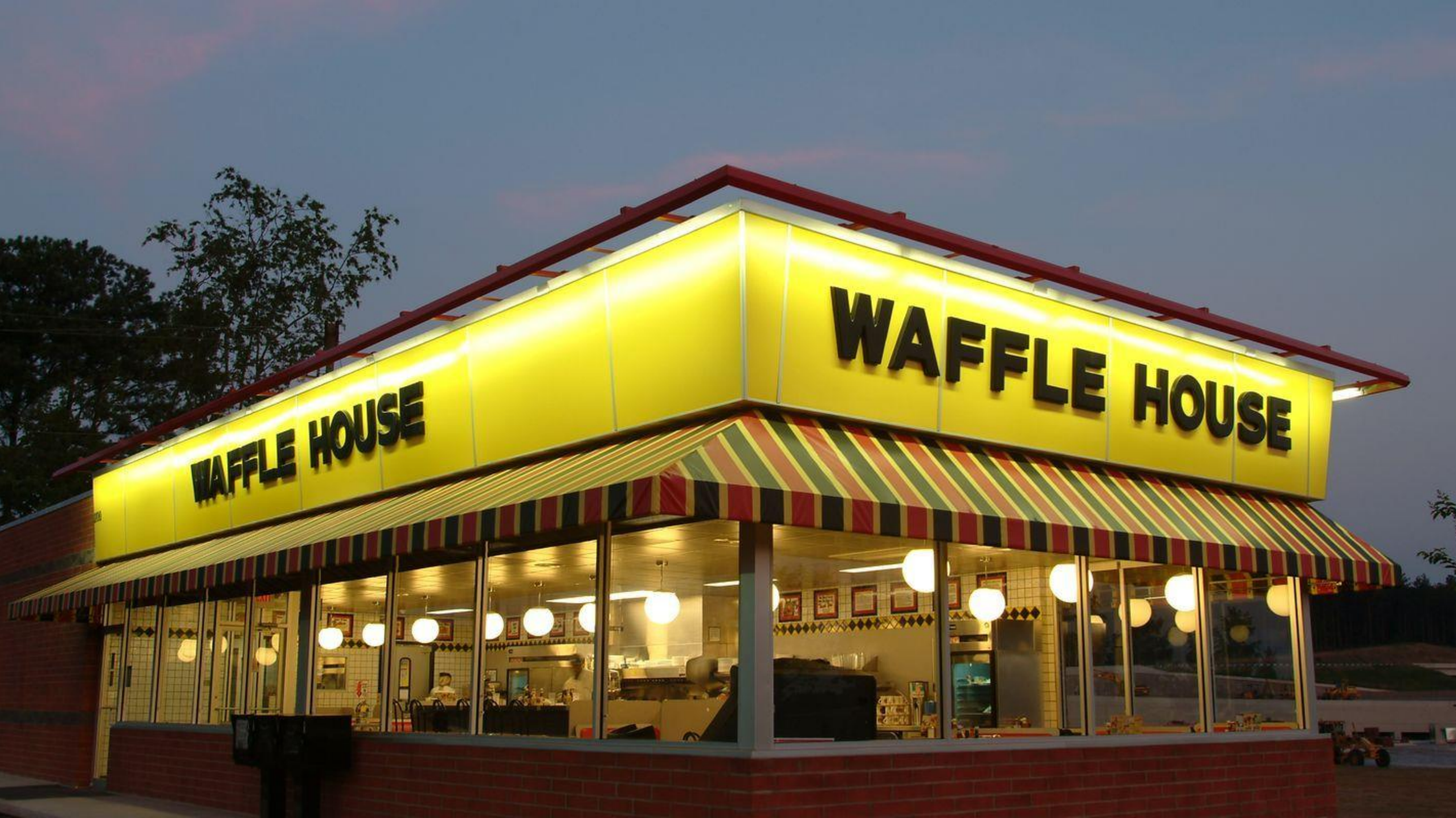
WAFFLE HOUSE
WAFFLE HOUSE

The index has three levels:

- Green: full menu - restaurant has power and damage is limited.
- Yellow: limited menu - no power or only power from a generator, or food supplies may be low.
- Red: the restaurant is closed - indicating severe damage.

Source: Wikipedia

MORE EXAMPLES

- How does US News and World Reports rank colleges?
- How does Google know which results to show?
- How do sports teams know who to draft?
- How does SpaceX make boosters land standing up?
- How does Zillow estimate home prices?
- How does Pandora know what music to play?
- How did the BCS rank college football teams?
- How do they figure out who should speak at a conference?

GOALS

- ☑ HOW DO WE MAKE SENSE OF MATH MODELING?
- ☑ IS IT JUST ANSWERING QUESTIONS?
- ☑ HOW DO YOU PROFIT FROM MATH MODELING?
- ☐ HOW DO WE HELP OUR STUDENTS IMPROVE?
- ☐ WHERE CAN WE FIND MORE RESOURCES?

Name: _____ Period: _____ Date: _____

What problem are you trying to figure out?	What estimates do you have?
	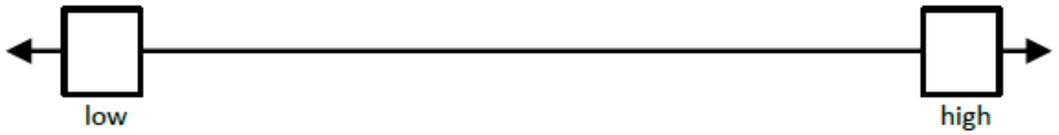 Place your estimate on the number line.
What info do you already know about the problem?	**What info do you need about the problem?**

TOP SECRET! SPIES ONLY

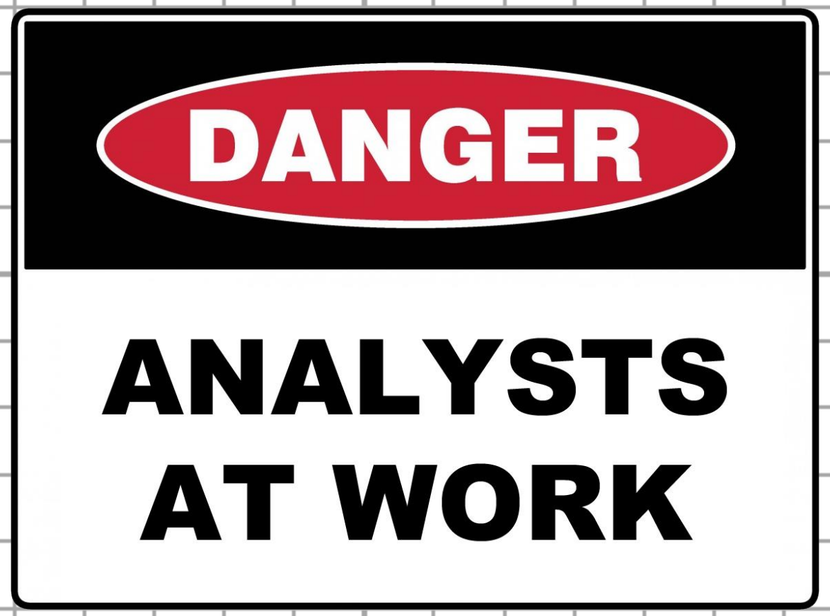

What is your conclusion? How did you reach that conclusion?

Your work

MODELING EXAMPLES

- ❑ ELEMENTARY SCHOOL
- ❑ MIDDLE SCHOOL
- ❑ HIGH SCHOOL

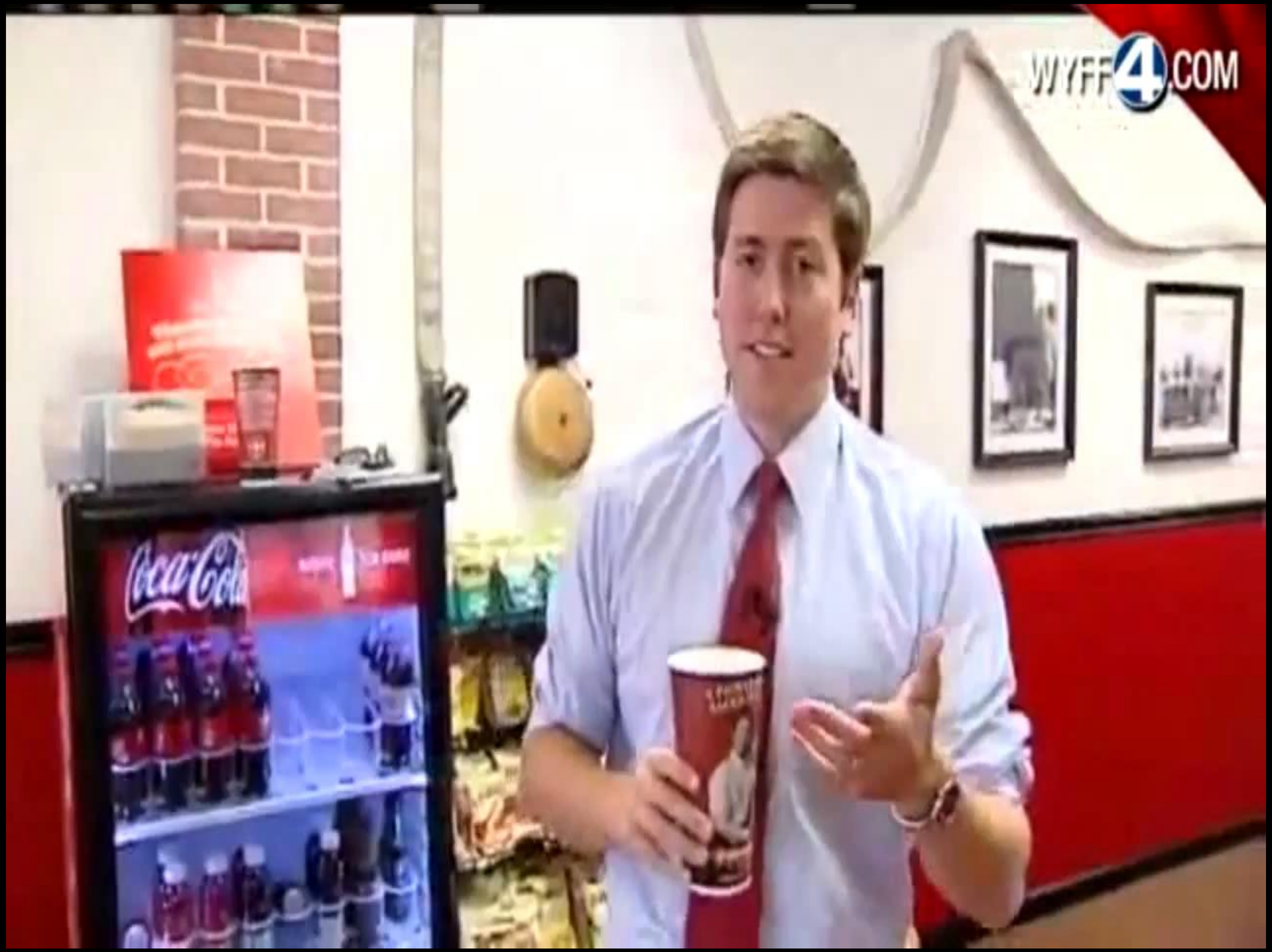
WYFF4.COM
Coca-Cola

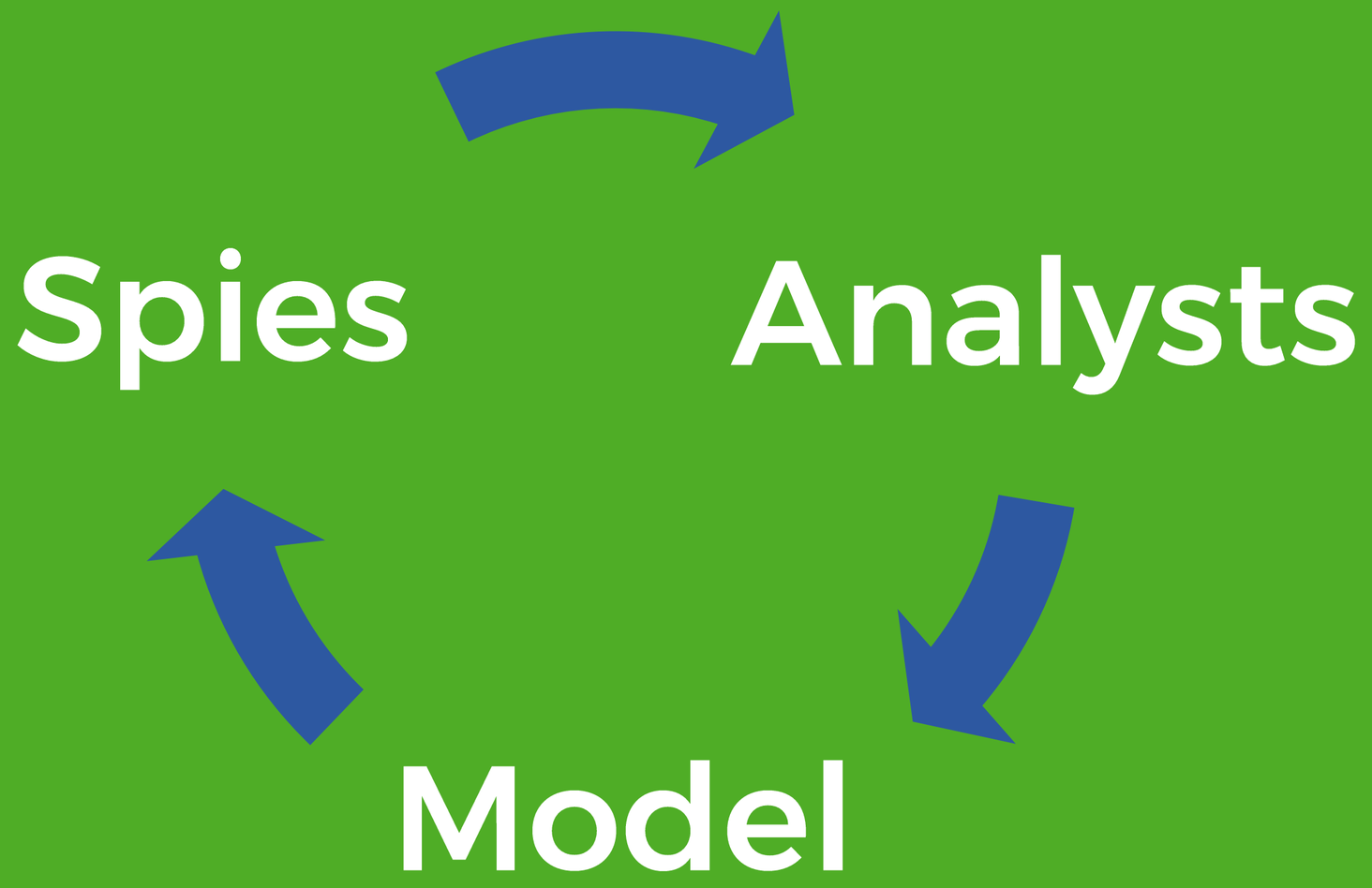
Spies
Analysts
Model

THINKING TIME

RobertKaplinsky.com

Name: _____ Period: _____ Date: _____

What problem are you trying to figure out?	What estimates do you have?
How many beverage choices are there?	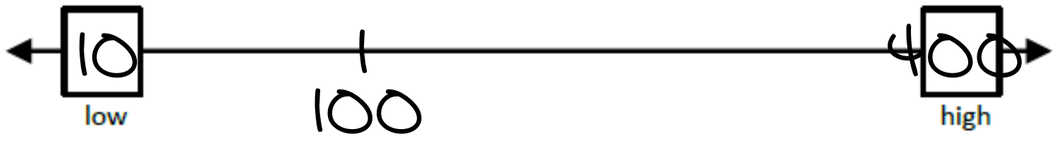 Place your estimate on the number line.
What info do you already know about the problem?	**What info do you need about the problem?**
• There are main flavors and added flavors. • Lemonade is yummy.	• How many main flavors are there? • How many added flavors are there? • Can we mix them all together?

What is your conclusion? How did you reach that conclusion?

COUNT ALL

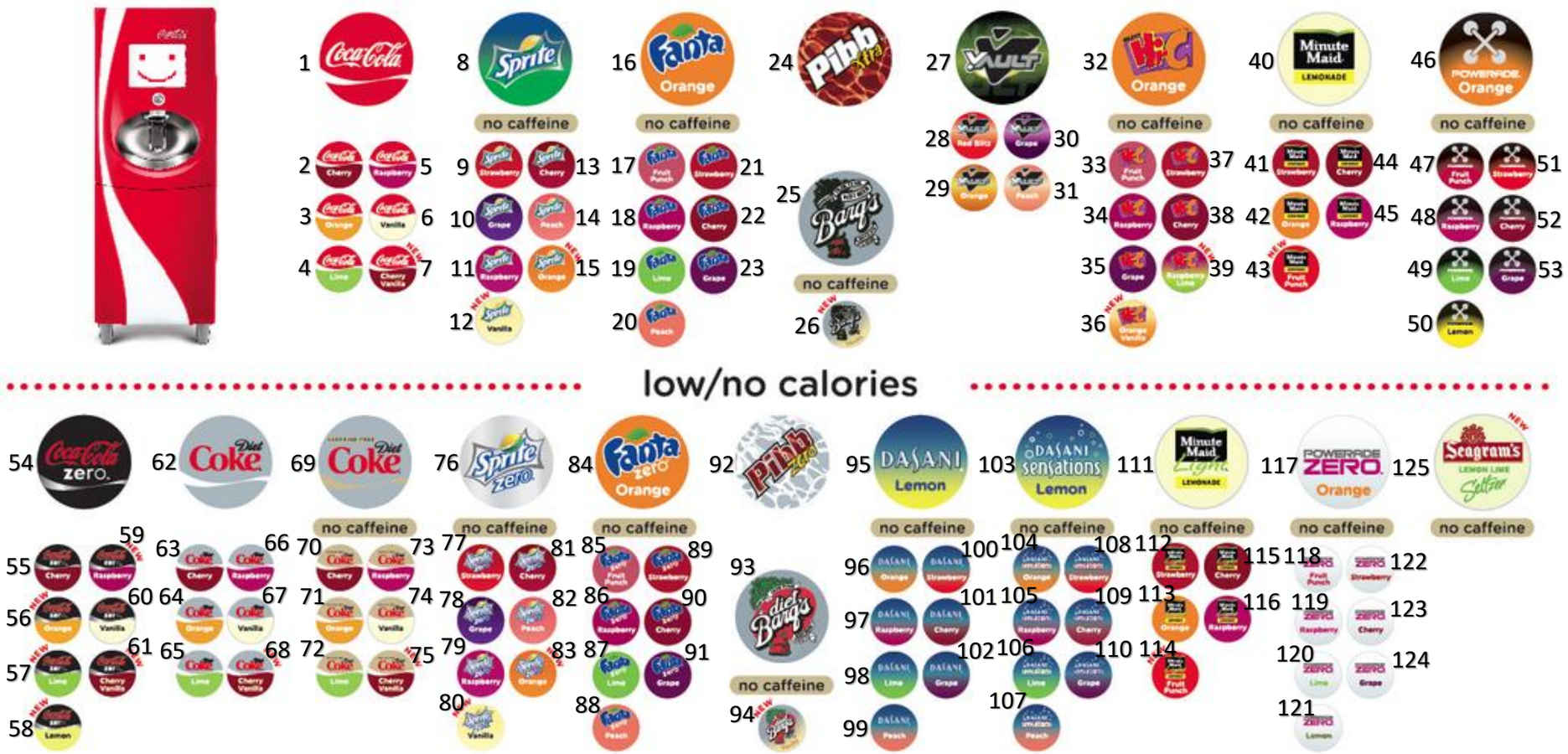
1 Coca-Cola
2 Cherry
5 Raspberry
3 Orange
6 Vanilla
4 Lime
7 NEW Cherry Vanilla
8 Sprite
no caffeine
9 Strawberry
13 Cherry
10 Grape
14 Peach
11 Raspberry
15 NEW Orange
12 NEW Vanilla
16 Fanta Orange
no caffeine
17 Fruit Punch
21 Strawberry
18 Raspberry
22 Cherry
19 Lime
23 Grape
20 Peach
24 Pibb Xtra
25 Barq's
no caffeine
26 NEW
27 VAULT
28 Red Blitz
30 Grape
29 Orange
31 Peach
32 HI-C Orange
no caffeine
33 Fruit Punch
37 Strawberry
34 Raspberry
38 Cherry
35 Grape
39 NEW Raspberry Lime
36 NEW Orange Vanilla
40 Minute Maid LEMONADE
no caffeine
41 Strawberry
44 Cherry
42 Orange
45 Raspberry
43 NEW Fruit Punch
46 POWERADE Orange
no caffeine
47 Fruit Punch
51 Strawberry
48 Raspberry
52 Cherry
49 Lime
53 Grape
50 Lemon
low/no calories
54 Coca-Cola zero
55 Cherry
59 NEW Raspberry
56 NEW Orange
60 Vanilla
57 NEW Lime
61 NEW Cherry Vanilla
58 NEW Lemon
62 Diet Coke
63 Cherry
66 Raspberry
64 Orange
67 Vanilla
65 Lime
68 NEW Cherry Vanilla
69 Diet Coke
no caffeine
70 Cherry
73 Raspberry
71 Orange
74 Vanilla
72 Lime
75 NEW Cherry Vanilla
76 Sprite zero
no caffeine
77 Strawberry
81 Cherry
78 Grape
82 Peach
79 Raspberry
83 NEW Orange
80 NEW Vanilla
84 Fanta zero Orange
no caffeine
85 Fruit Punch
89 Strawberry
86 Raspberry
90 Cherry
87 Lime
91 Grape
88 Peach
92 Pibb zero
93 diet Barq's
no caffeine
94 NEW
95 DASANI Lemon
no caffeine
96 Orange
100 Strawberry
97 Raspberry
101 Cherry
98 Lime
102 Grape
99 Peach
103 DASANI sensations Lemon
no caffeine
104 Orange
108 Strawberry
105 Raspberry
109 Cherry
106 Lime
110 Grape
107 Peach
111 Minute Maid Light LEMONADE
no caffeine
112 Strawberry
115 Cherry
113 Orange
116 Raspberry
114 NEW Fruit Punch
117 POWERADE ZERO Orange
no caffeine
118 Fruit Punch
122 Strawberry
119 Raspberry
123 Cherry
120 Lime
124 Grape
121 Lemon
125 NEW Seagram's LEMON LIME Seltzer
no caffeine

COUNT GROUPS

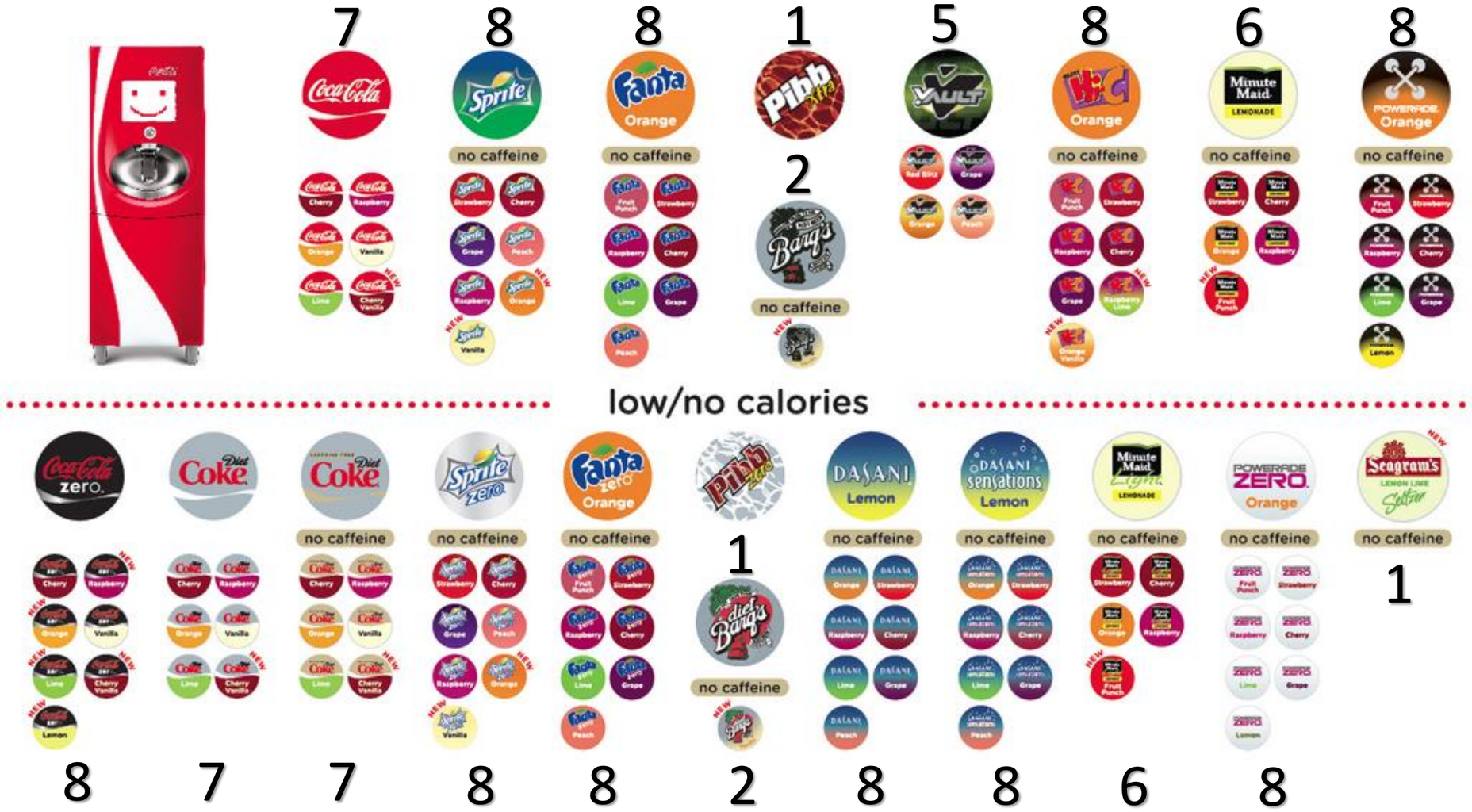

INVENTED STRATEGY

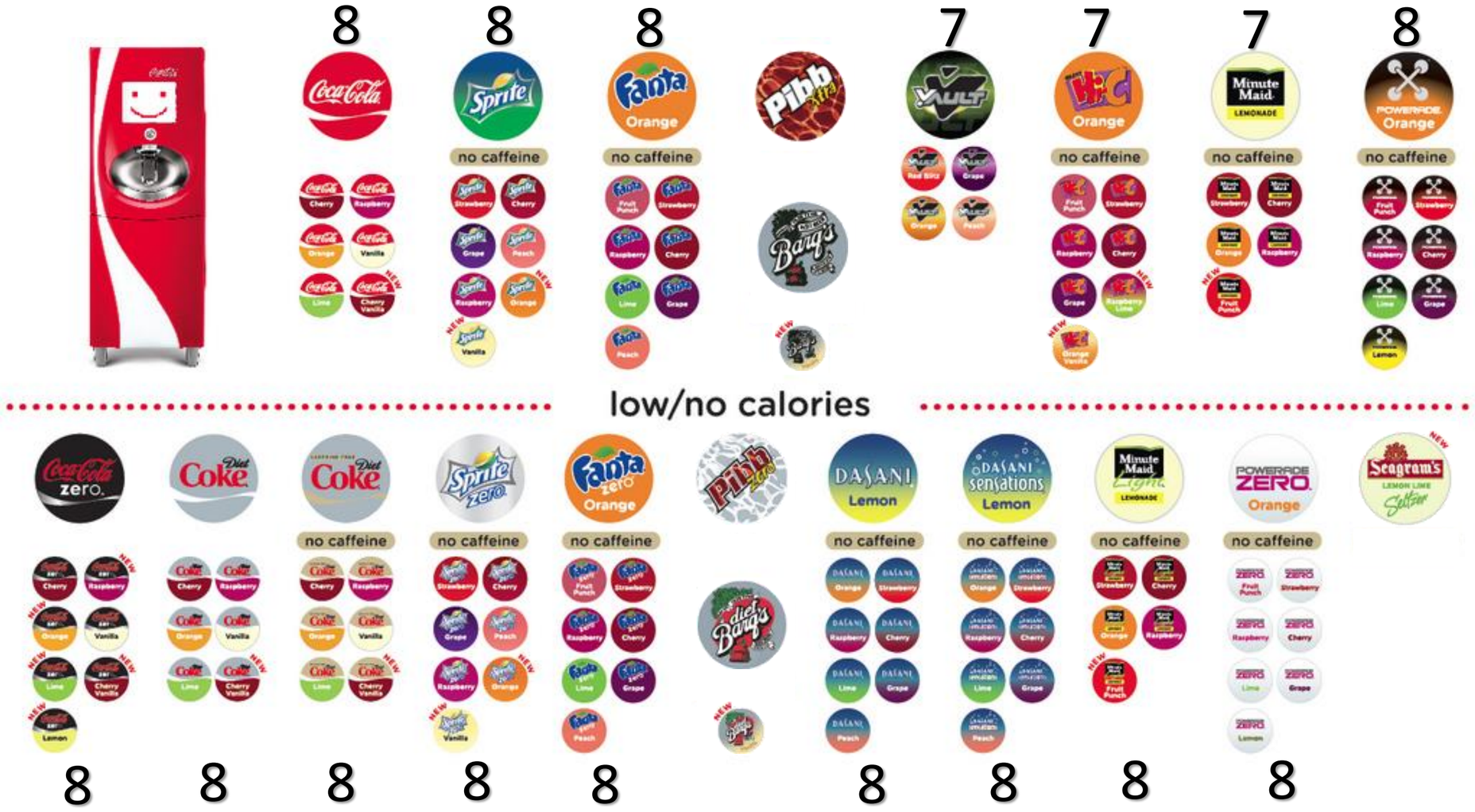

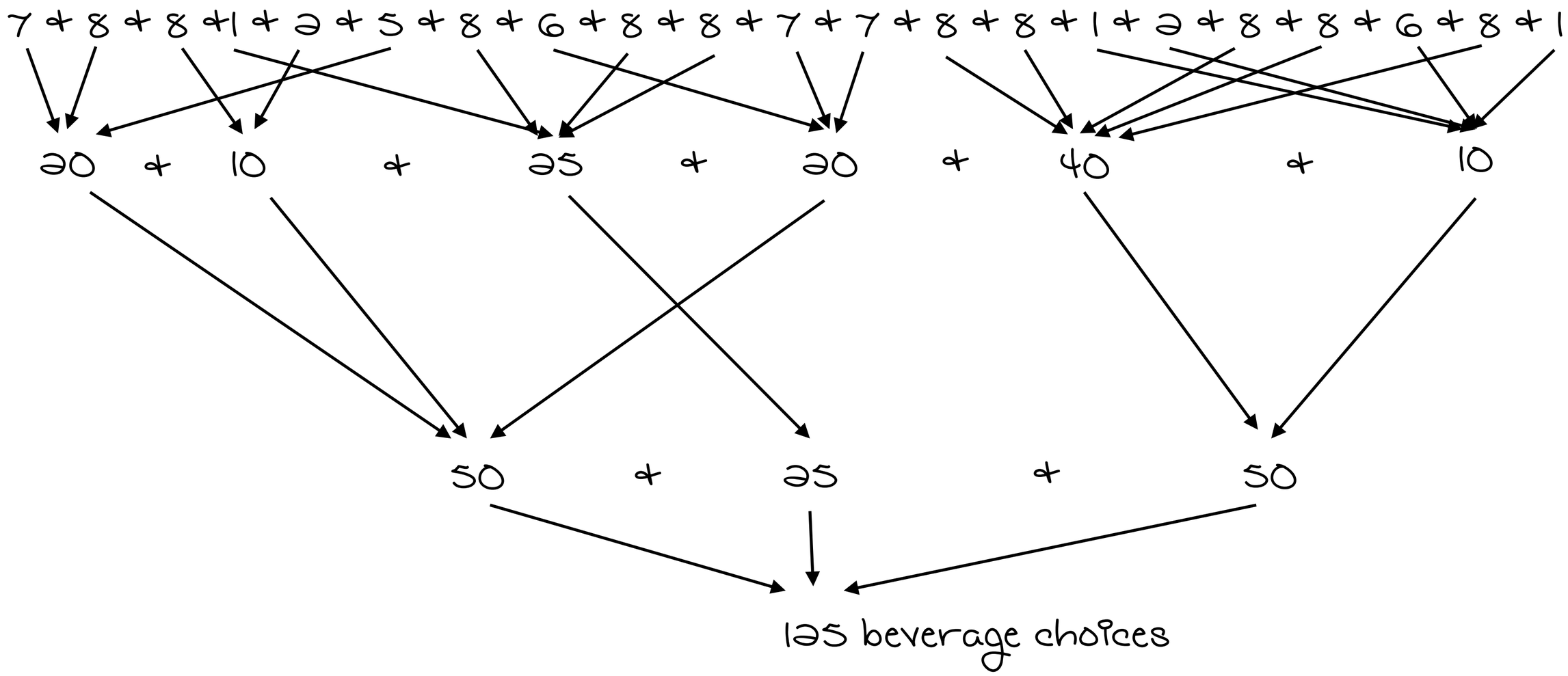
7 + 8 + 8 + 1 + 2 + 5 + 8 + 6 + 8 + 8 + 7 + 7 + 8 + 8 + 1 + 2 + 8 + 8 + 6 + 8 + 1
20 + 10 + 25 + 20 + 40 + 10
50 + 25 + 50
125 beverage choices

The main attraction for a busload of Dover fifth-graders was supposed to be the Museum of Fine Arts, but that all changed when they stopped by Kelly's Roast Beef and got a glimpse of their soda-drinking future.

At the entrance of Kelly's sat a sleek Coca-Cola Freestyle fountain crafted to resemble an old-fashioned vending machine, but with a twist: a touchscreen computer embedded in the machine gives customers the option of 125 flavors. You can quench your thirst with a Coke or a Sprite, or try something more exotic — Sprite with Grape or a Hi-C Orange Vanilla.

MODELING EXAMPLES

- ☑ ELEMENTARY SCHOOL
- ☐ MIDDLE SCHOOL
- ☐ HIGH SCHOOL

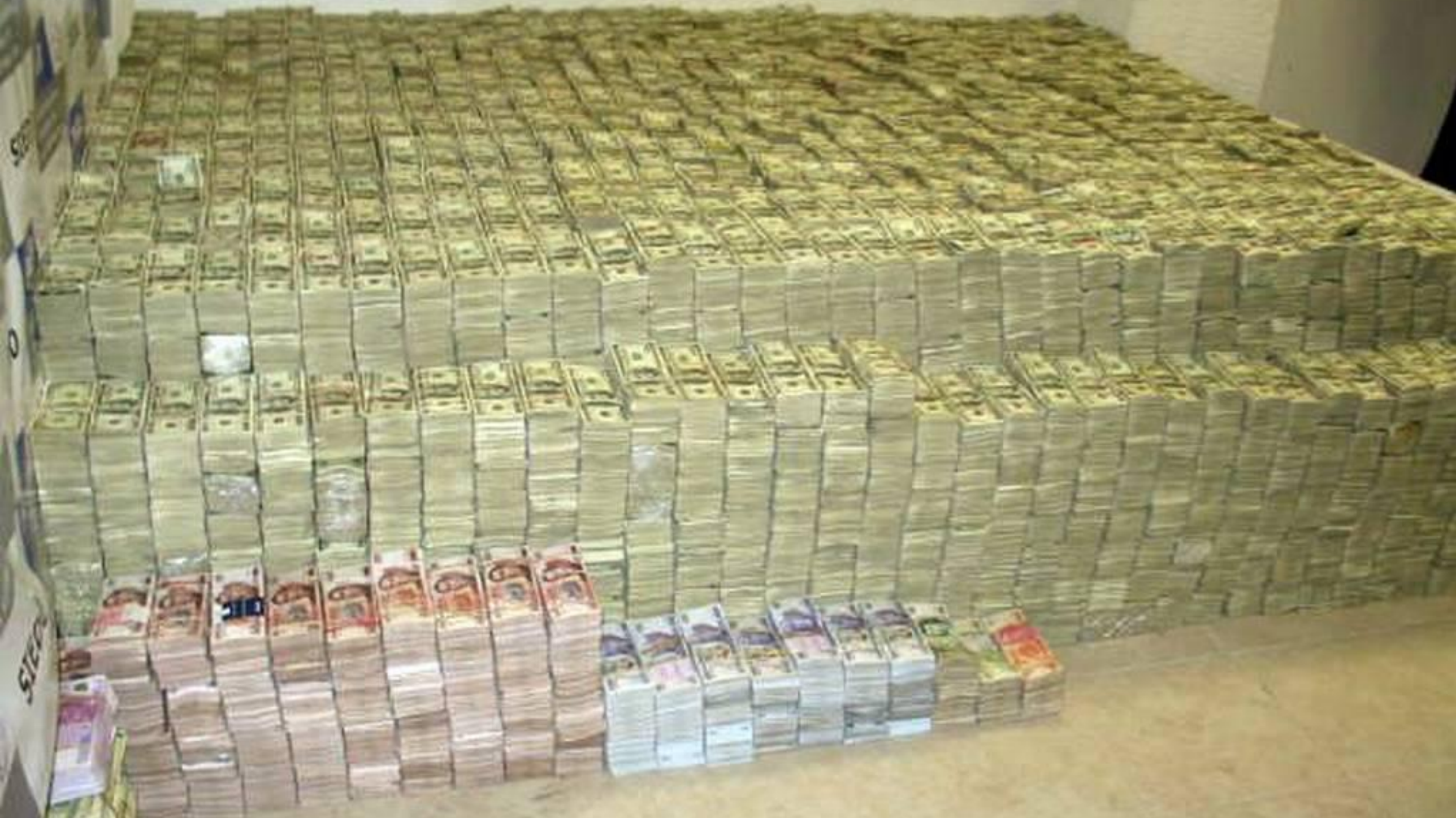

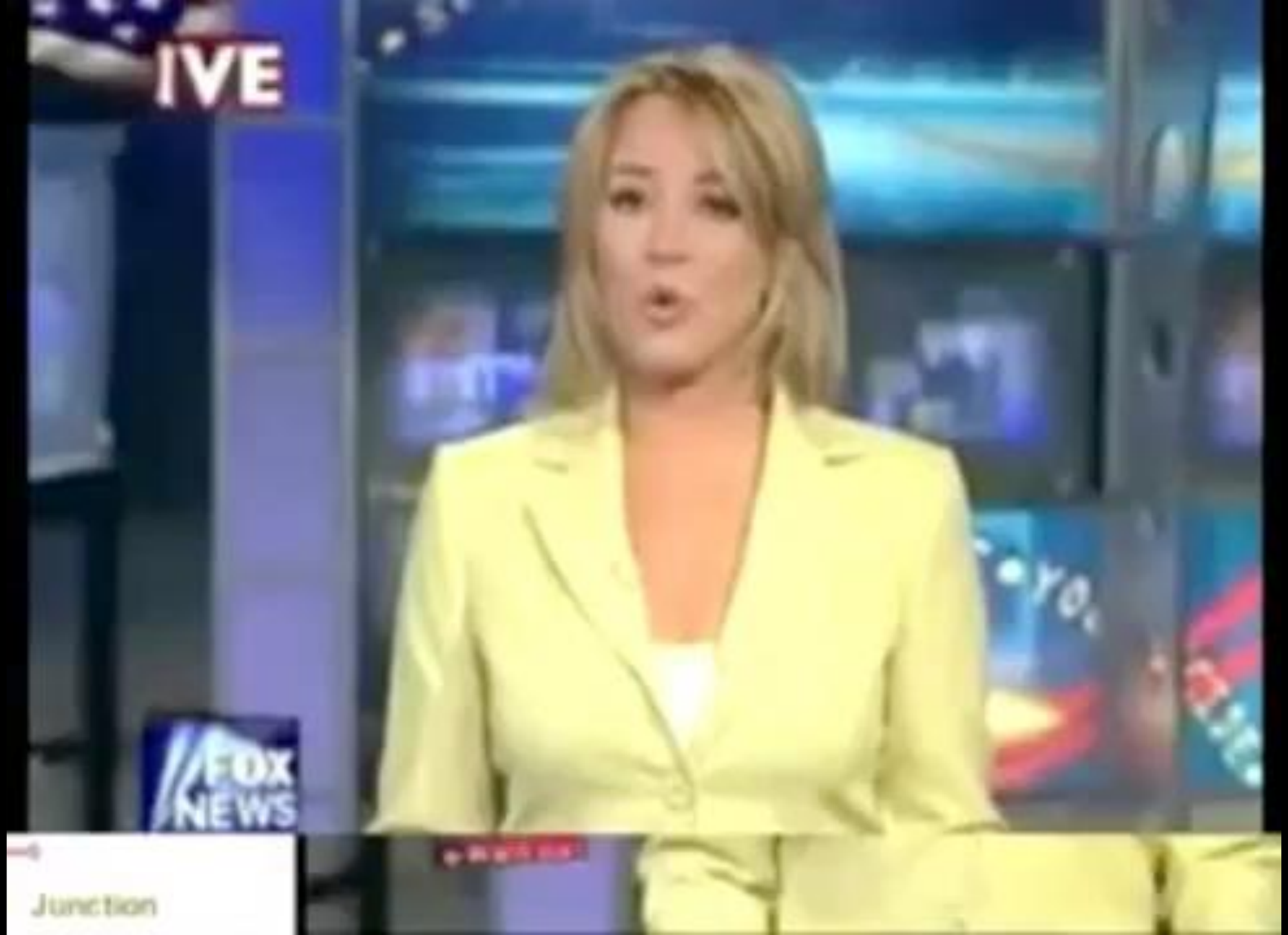
IVE
FOX NEWS
Junction

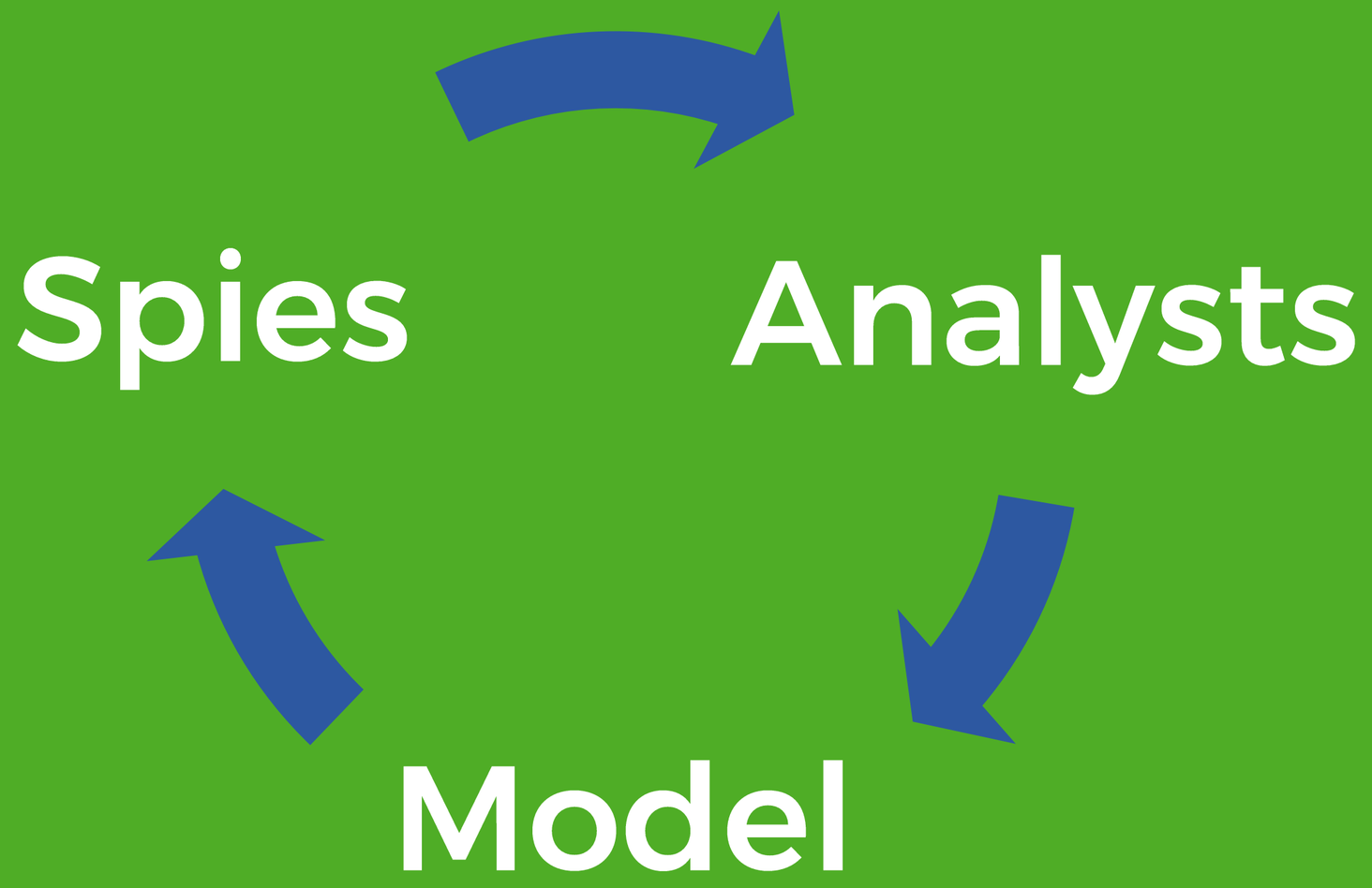
Spies
Analysts
Model

THINKING TIME

RobertKaplinsky.com

Name: _____ Period: _____ Date: _____

What problem are you trying to figure out?	What estimates do you have?
How much money was that?	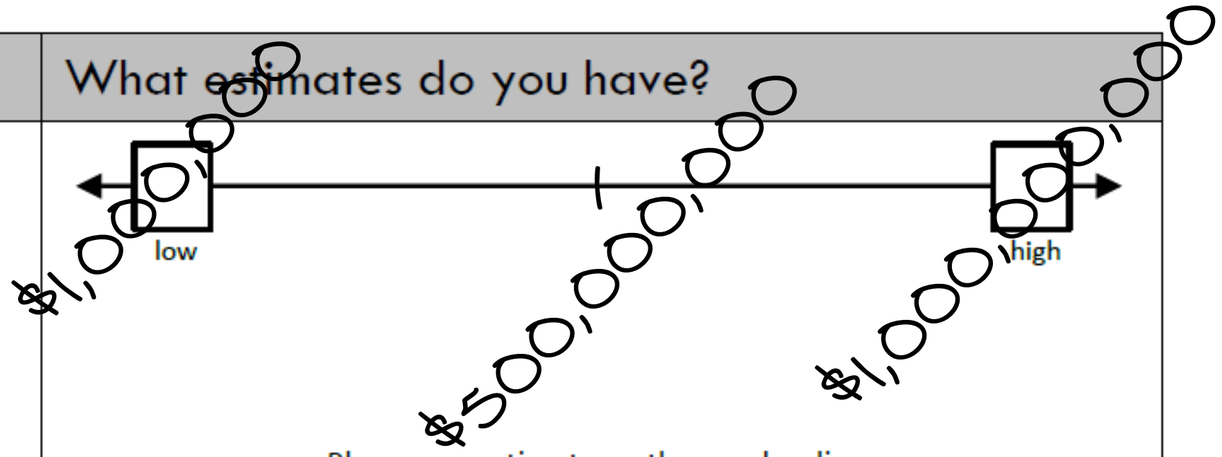 Place your estimate on the number line.
What info do you already know about the problem?	**What info do you need about the problem?**
• There is a lot of money. • It is in a pile. • It is in bundles.	• Is it all the same denomination? • ~~How much does one bill weigh?~~ • ~~How much does all the money weigh?~~
What is your conclusion? How did you reach that conclusion?	

Name: _____ Period: _____ Date: _____

What problem are you trying to figure out?	What estimates do you have?
How much money was that?	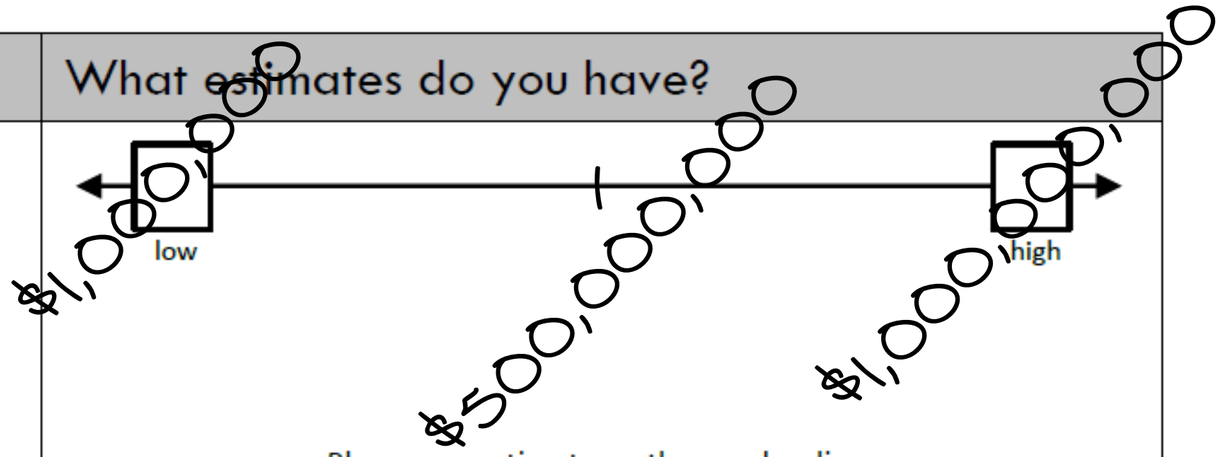 Place your estimate on the number line.
What info do you already know about the problem?	**What info do you need about the problem?**
• There is a lot of money. • It is in a pile. • It is in bundles.	• Is it all the same denomination? • How many rows and columns are there? • How many bills are in one stack?

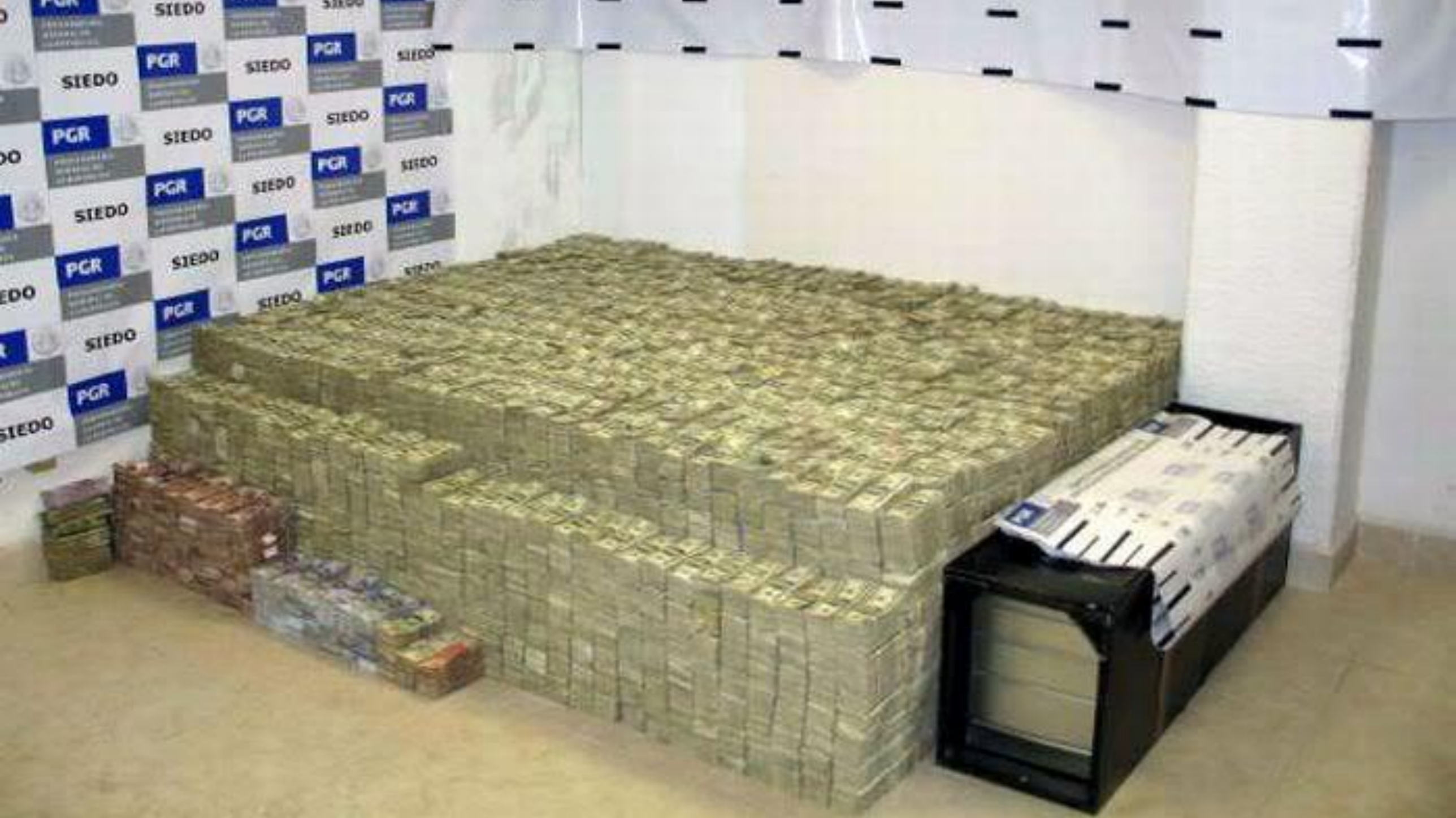

What is your conclusion? How did you reach that conclusion?

SIEDO
PGR

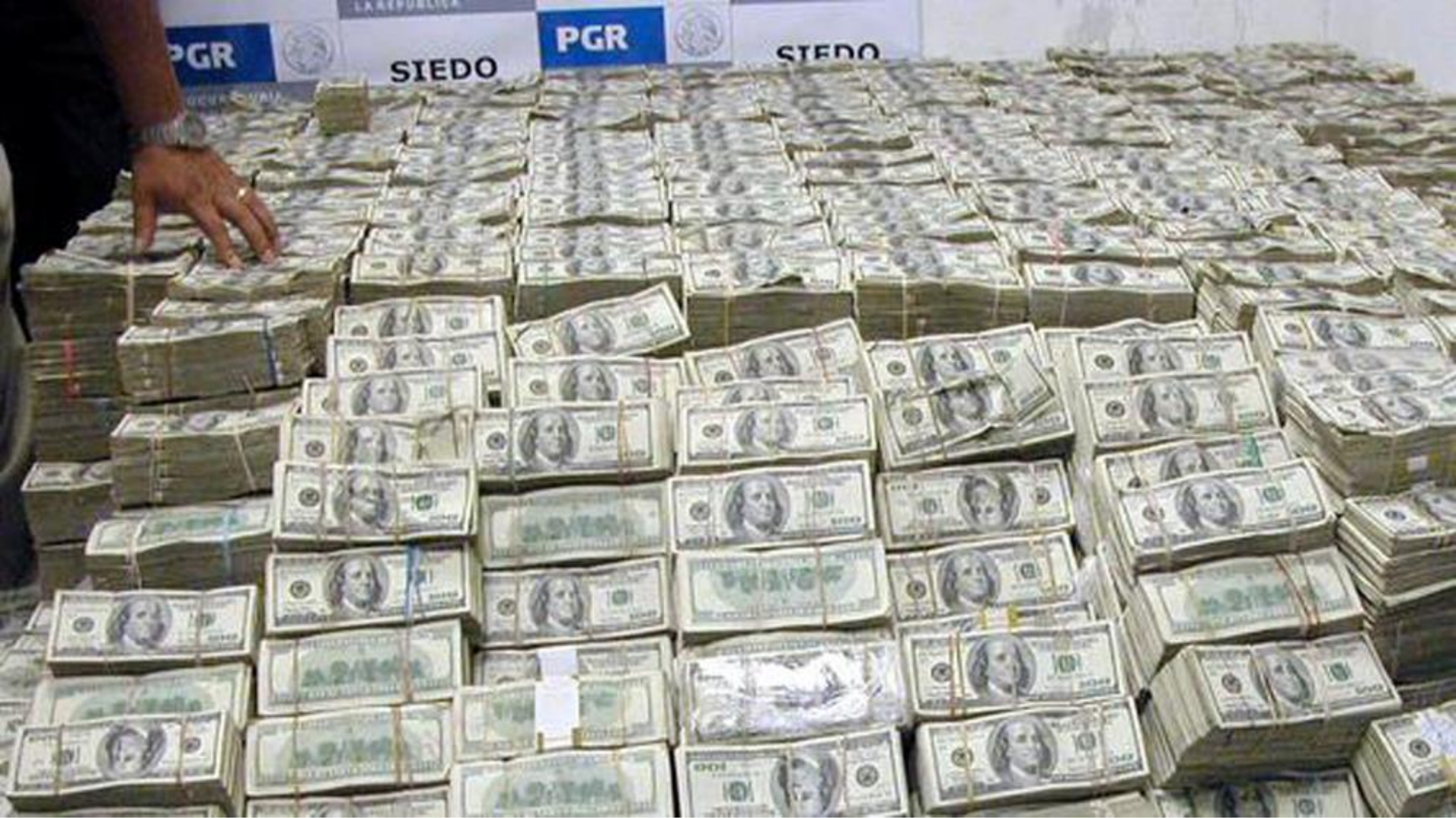
PGR
SIEDO
PGR
SIEDO

Your work

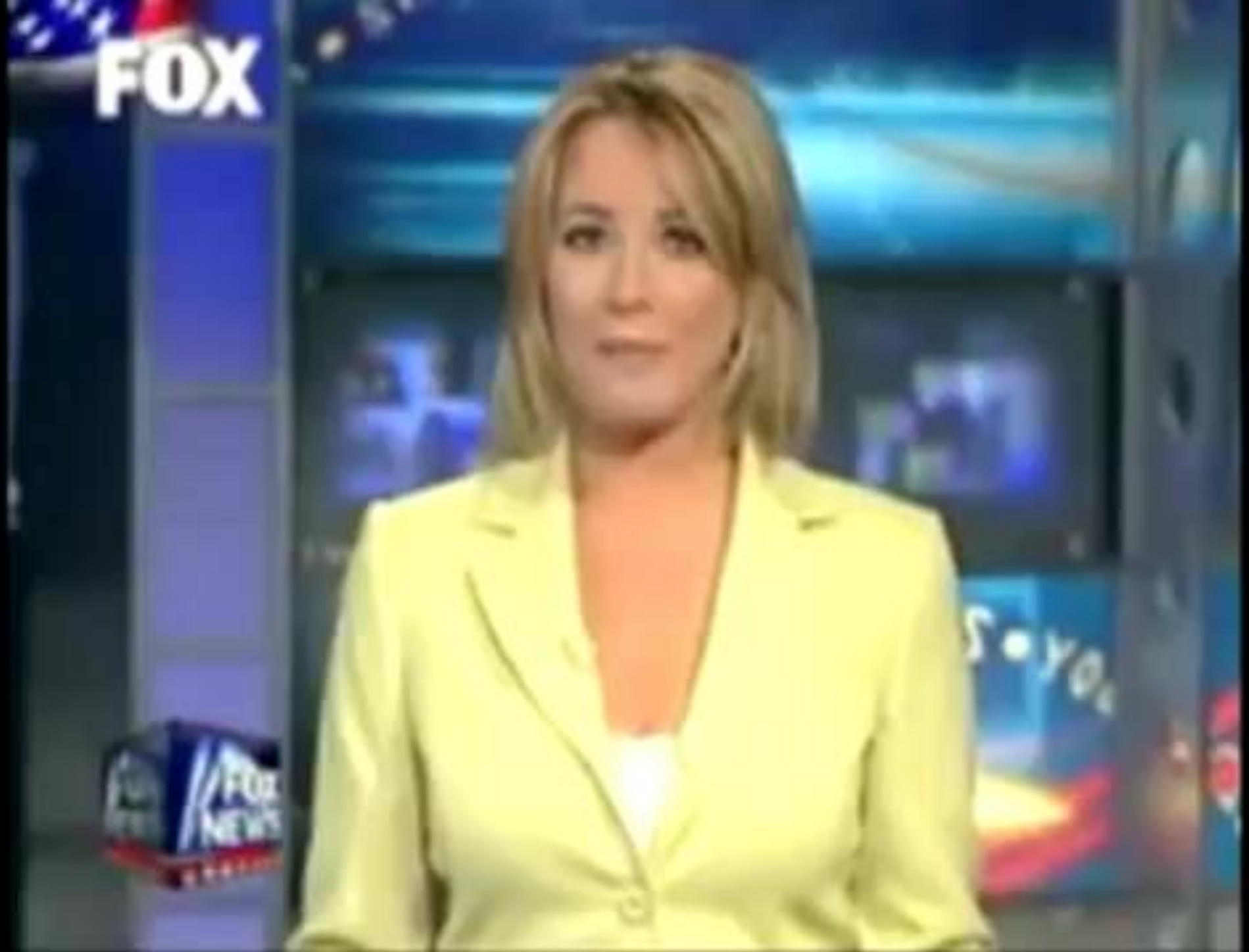

Main pile: 34 rows x 11 rows across x 10 bundles = 3,740 bundles

Small pile (left): 17 rows x 1 row x 7 bundles = 119 bundles

10 bundles high

Main pile of money

Small pile (right): 17 rows x 1 row x 8 bundles = 102 bundles

11 rows deep

Total bundles: 3,740 + 119 + 102 = 3,961 bundles

17 rows across

17 rows across

Total money: 3,961 bundles x $50,000 per bundle = $198,050,000

Small pile of money

1 row deep

8 bundles high

7 bundles high

FOX

MODELING EXAMPLES

- ☑ ELEMENTARY SCHOOL
- ☑ MIDDLE SCHOOL
- ☐ HIGH SCHOOL

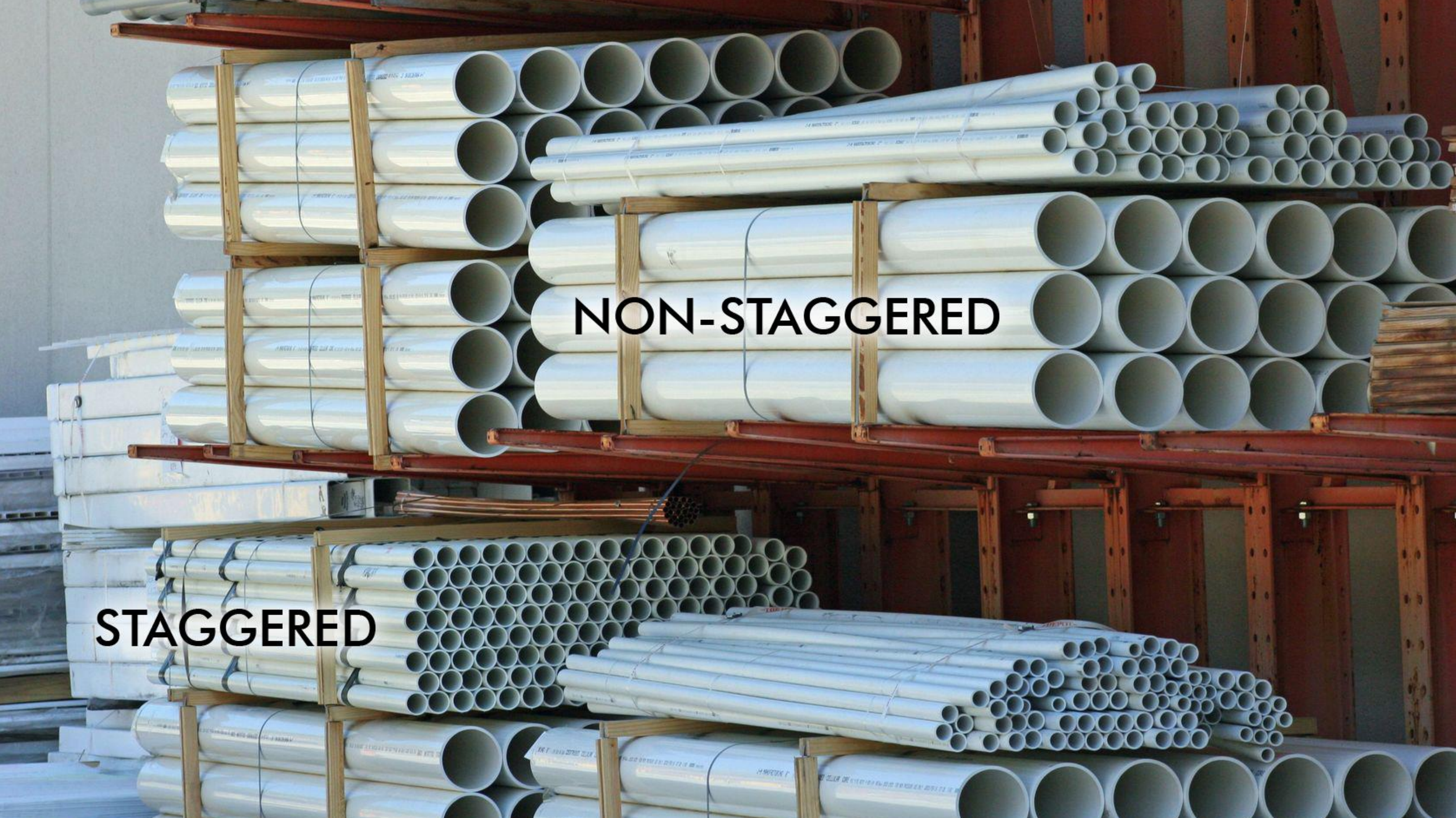
NON-STAGGERED
STAGGERED

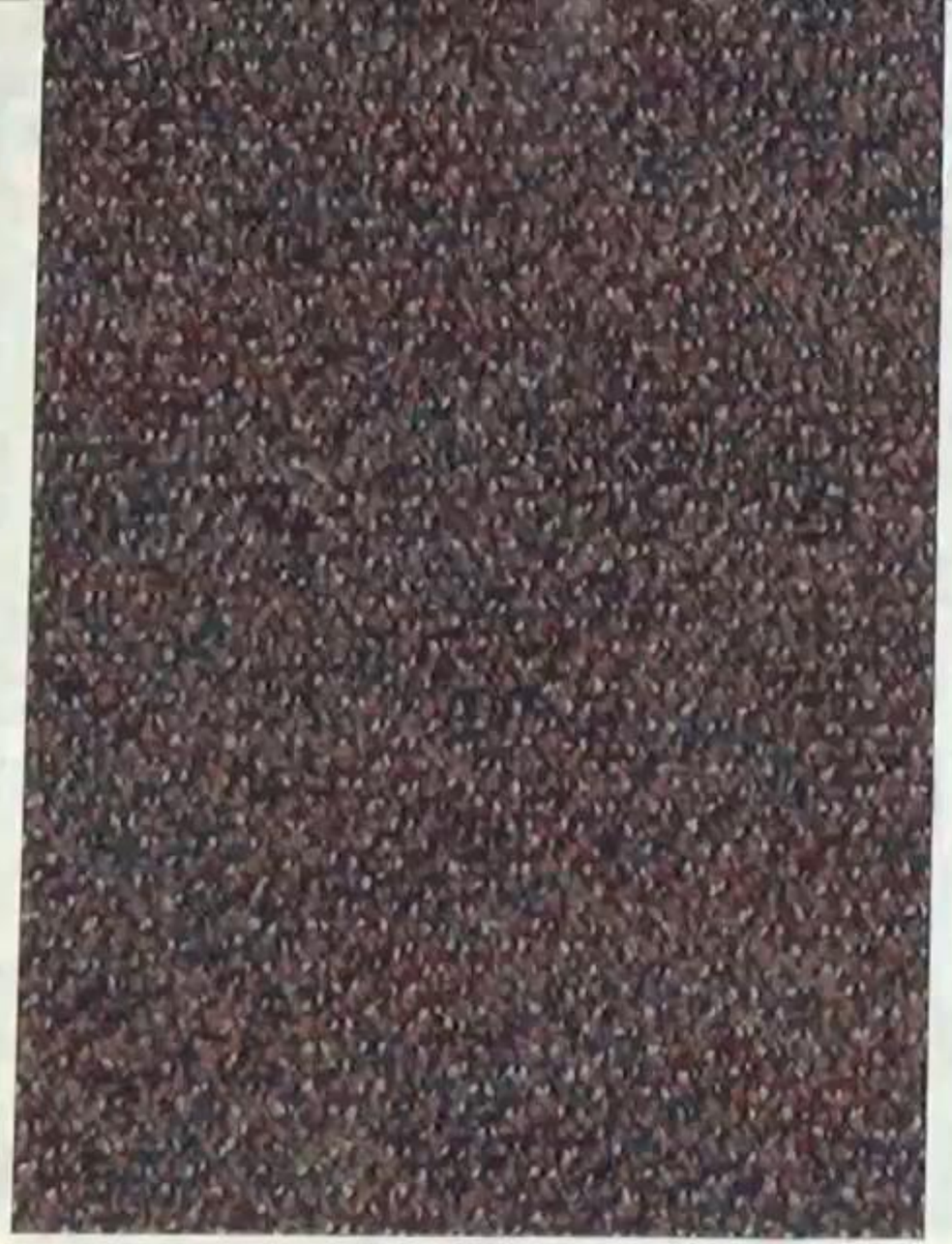

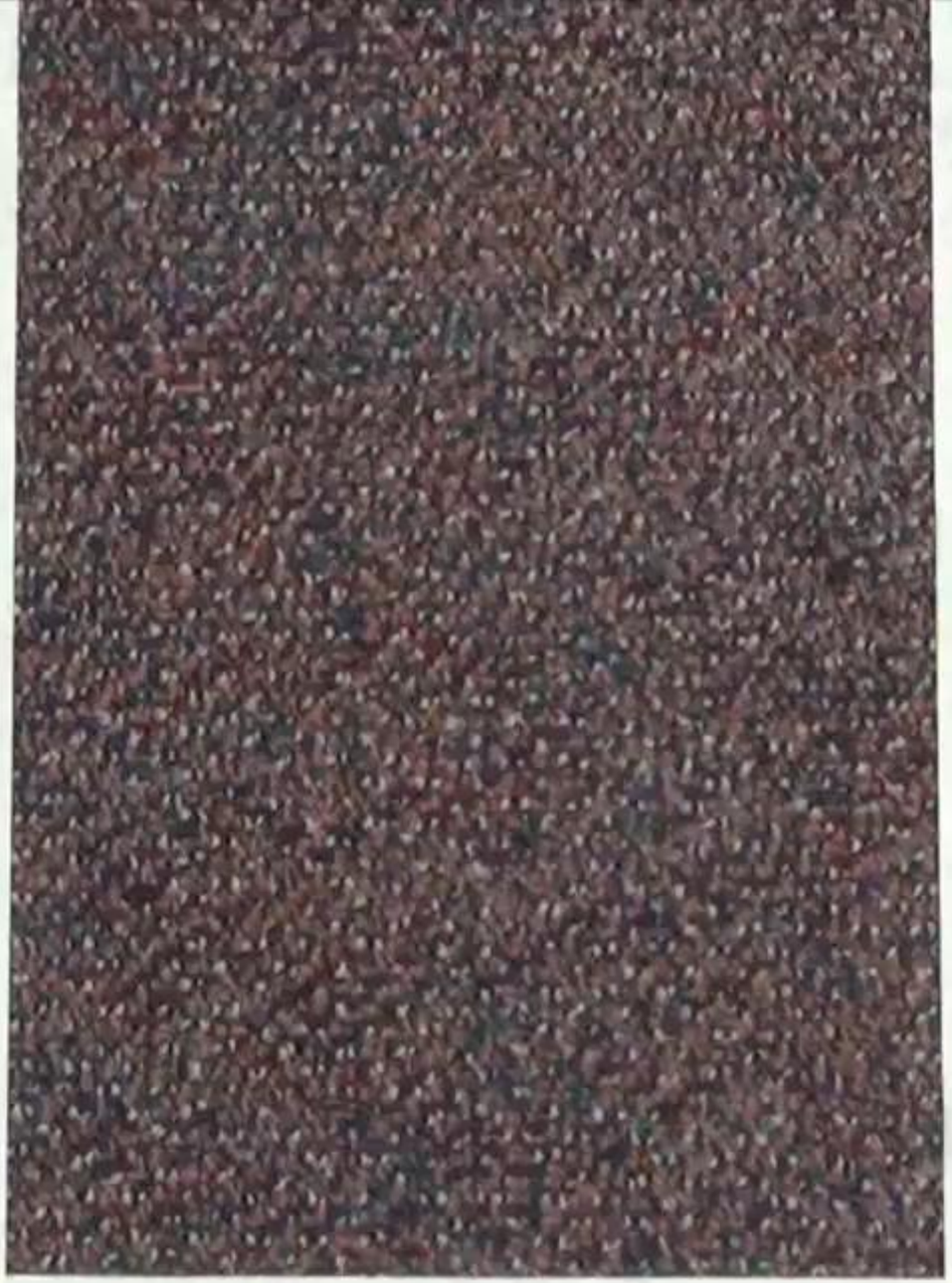

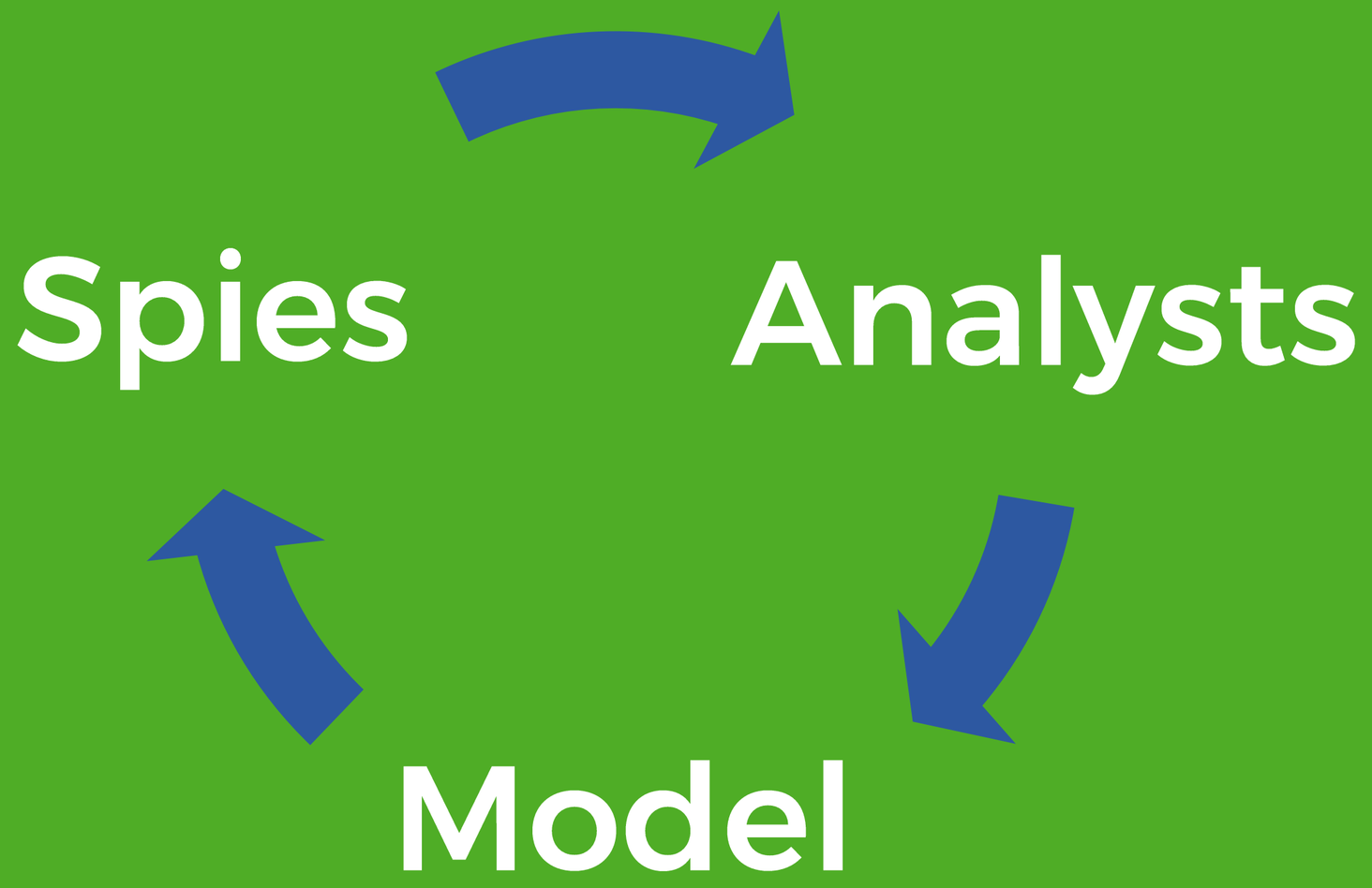
Spies
Analysts
Model

THINKING TIME

RobertKaplinsky.com

Name: _____ Period: _____ Date: _____

What problem are you trying to figure out?	What estimates do you have?
How much shorter are 20 layers of non-staggered pipes?	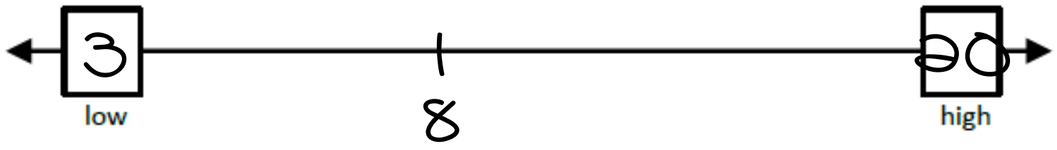 (in inches) Place your estimate on the number line.
What info do you already know about the problem?	**What info do you need about the problem?**
• One pile of pipes is staggered. • One pile of pipes is not staggered. • We have to compare 20 layers of each.	• What are the dimensions of a pipe? • What units are we using to measure?
What is your conclusion? How did you reach that conclusion?	

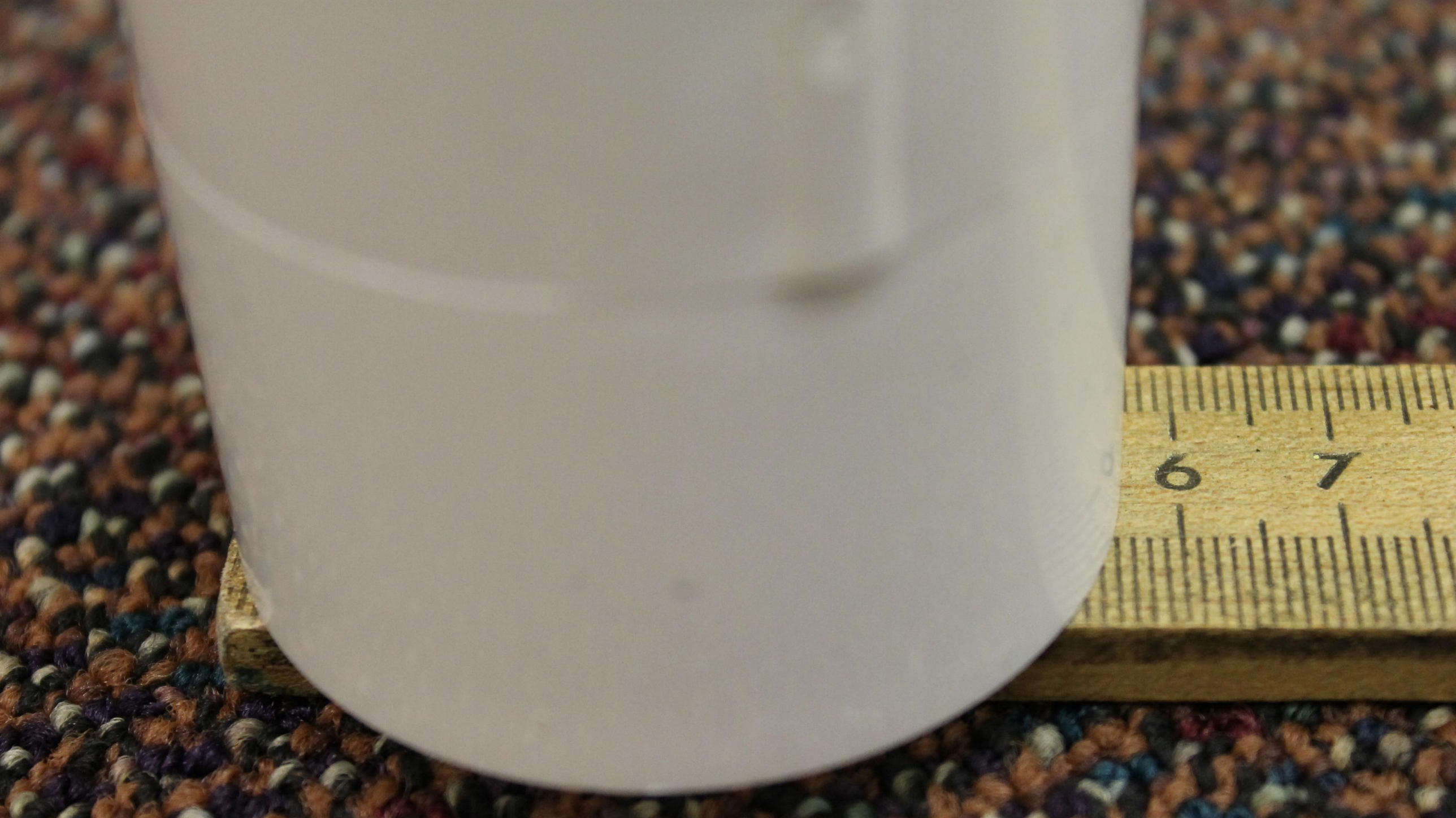
6
7

Your work

Non-staggered pipes

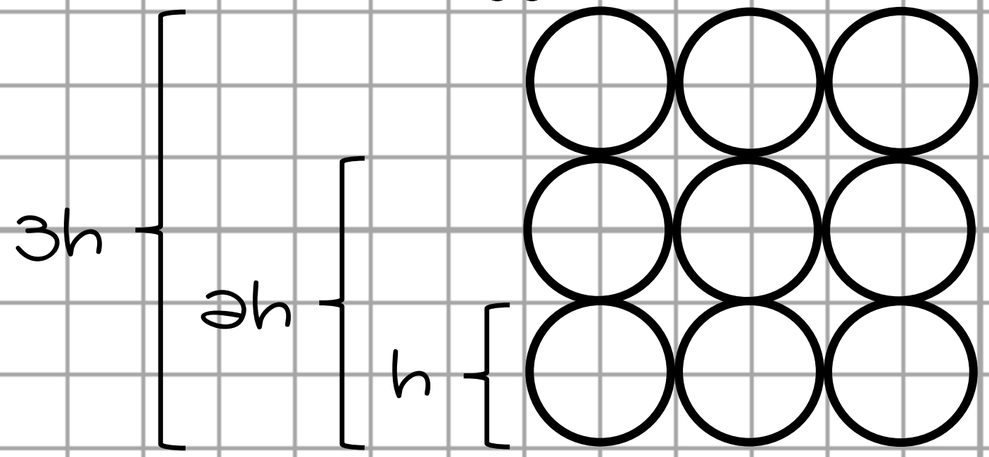

1 pipe = h cm

2 pipes = 2h cm

3 pipes = 3h cm

⋮

20 pipes = 20h cm

Staggered pipes

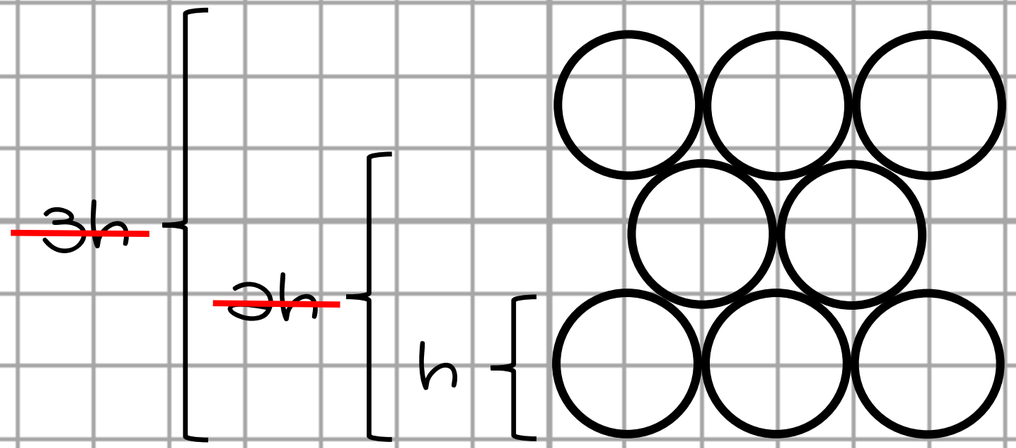

1 pipe = h cm

2 pipes = 33 cm

3 pipes = 33 cm

⋮

20 pipes = 33 cm

MODELING EXAMPLES

- ☑ ELEMENTARY SCHOOL
- ☑ MIDDLE SCHOOL
- ☑ HIGH SCHOOL

GOALS

- ☑ HOW DO WE MAKE SENSE OF MATH MODELING?
- ☑ IS IT JUST ANSWERING QUESTIONS?
- ☑ HOW DO YOU PROFIT FROM MATH MODELING?
- ☑ HOW DO WE HELP OUR STUDENTS IMPROVE?
- ☐ WHERE CAN WE FIND MORE RESOURCES?

PBL RESOURCES

- Problem-based lesson search engine:
  robertkaplinsky.com/prbl-search-engine
- My lessons (Elementary, Middle, and High School)
  robertkaplinsky.com/lessons
- Dan Meyer (Middle and High School)
  threeacts.mrmeyer.com
- Andrew Stadel (Elementary and Middle School)
  www.estimation180.com/lessons.html
- Graham Fletcher (Elementary and Middle School)
  gfletchy.com/3-act-lessons

Robert Kaplinsky

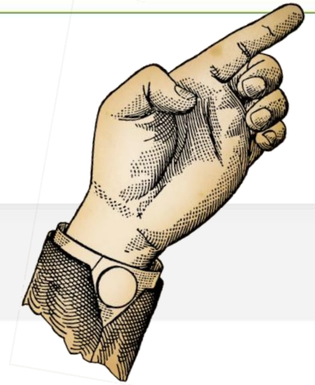

Home

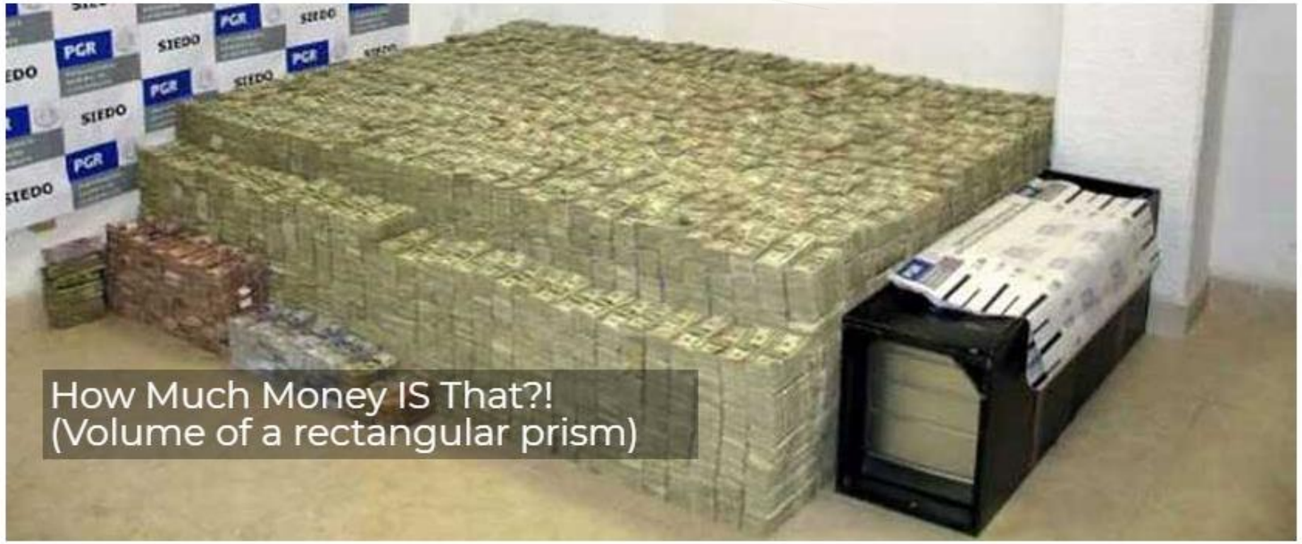

How I Can Help You

Real World Problems

My workshops help teachers implement problem-based lessons by helping them experience them from both student and teacher perspective, leading to increase students' success with performance tasks and the Common Core State Standards.

Depth of Knowledge

Problems at higher depth of knowledge levels have the potential to challenge your most talented student yet remain accessible to everyone. I can help teachers develop best practices for implementing them so that students persevere longer towards finding the solution.

Search

Type and hit enter ...

Subscribe for Updates

Do you like the ideas you're reading? If so, you'll love having the best ones sent to you via email!

Enter your information below and I'll send you a short email each Tuesday about an idea you can use with your students right away.

If you live in the United States, enter your zip code and I'll use it to let you know about events near you.

First Name

Lessons

View all | Kinder | 1st | 2nd | 3rd | 4th | 5th | 6th | 7th | 8th | Alg 1 | Geo | Alg 2

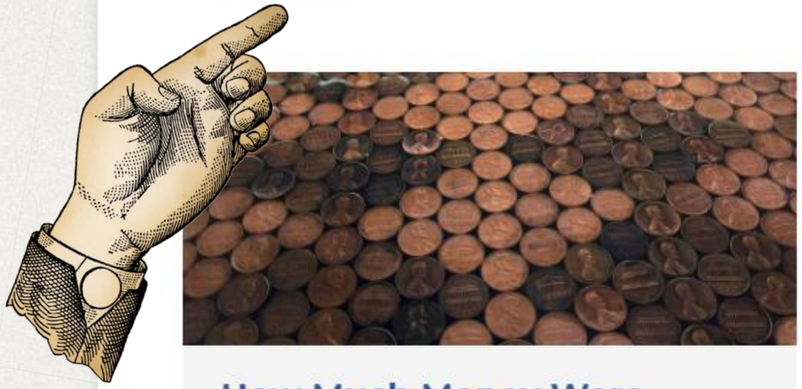

How Much Money Were Those Pennies?

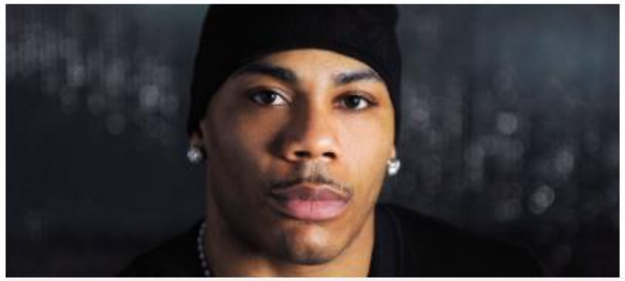

How Can We #SaveNelly?

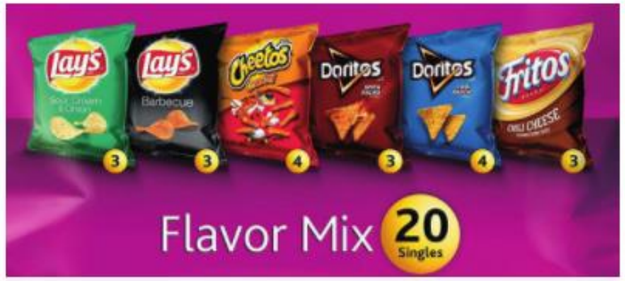

How Many Chip Bags Will There Be?

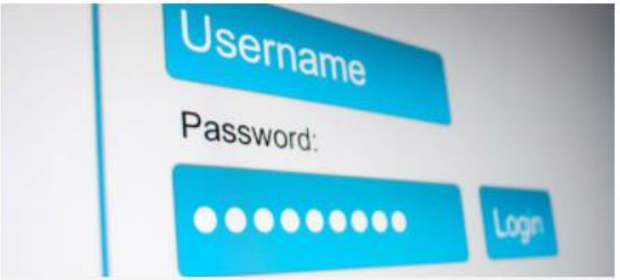

How Can We Make Stronger Passwords?

Search

Type and hit enter ...

Subscribe for Updates

Do you like the ideas you're reading? If so, you'll love having the best ones sent to you via email!

Enter your information below and I'll send you a short email each Tuesday about an idea you can use with your students right away.

If you live in the United States, enter your zip code and I'll use it to let you know about events near you.

First Name

Robert Kaplinsky's Problem-Based Lessons

File Edit View Insert Format Data Tools Add-ons Help All changes saved in Drive

Lesson	Concept / Skill	Standard 1	Standard 2	Standard 3	Standard 4	Standard 5	Standard 6	Stan 7
How Much Money Were Those Pennies?	Money, Multiplying Decimals, Proportions	4.MD.2	5.NBT.5	5.NBT.7	7.RP.3			
How Can We #SaveNelly?	Dividing Decimals	6.NS.3						
How Many Chip Bags Will There Be?	Ratio and Proportions, Population Sampling	6.RP.3	6.RP.3c	7.RP.2	7.RP.3	7.SP.1	7.SP.2	
How Can We Make Stronger Passwords?	Permutations, Combinations, Probability, Exponents, Exponential Growth	7.SP.8	8.EE.1	S-MD.7	S-CP.5	S-CP.9		
How Many Hot Dogs And Buns Should He Buy?	Least Common Multiple (LCM)	6.NS.4						
What Does 2000 Calories Look Like?	Unit Rates, Ratios, Solving Equations, and Solving Inequalities	6.EE.3	6.EE.4	6.EE.5	6.EE.6	6.EE.7	6.EE.8	6.RP.2
How Much Money Are The Coins Worth?	Decimal Operations and Coin Counting	2.MD.8	5.NBT.7	6.NS.3				
How Many Times Will A Case of Paper Jam?	Interpreting Percentages	6.RP.3c	7.RP.3					
How Many Soda Combinations Are There On A Coke Freestyle?	Counting, Composing, and Decomposing Numbers	K.CC.5	K.CC.6	K.OA.1	K.OA.2	K.OA.3	K.OA.4	K.NBT
What Should The Freeway Sign Show?	Fractions on Number Lines, Converting Units, Decimal and Fraction Operations	3.NF.1	3.NF.2	3.NF.2a	3.NF.2b	3.NF.3	3.NF.3a	4.MD.
How Fast Was The Fastest Motorcycle Speeding Ticket Ever?	Converting Units and Unit Rates	5.MD.1	6.RP.3d	7.RP.1	N.Q.1			
How Much Did Patrick Peterson Lose By Not Cashing His Check?	Compound and/or Simple Interest	7.RP.3	N-RN.2	A-SSE.1	A-SSE.3c	A-SSE.4	A-REI.11	F-IF.4
How Many Biscuits Can You Make?	Dividing Fractions and Mixed Numbers	5.NF.7	5.NF.7a	5.NF.7b	5.NF.7c	6.NS.1		
How Much Bigger Should They Make Zoolander's School?	Scale and Proportions	5.NF.5A	7.RP.2	7.G.1				
Where Is The Freeway Sign Located?	Identifying Fractions on a Number Line	3.NF.1	3.NF.2	3.NF.2a	3.NF.2b	3.NF.3	3.NF.3a	3.NF.3
How Far Apart Are Exits On A Ring Road?	Arc length measures	G-C.5						
How Much Is One Third Of A Cup Of Butter?	Identifying Fractions on a Number Line	3.NF.1	3.NF.2	3.NF.2a	3.NF.2b	3.NF.3	3.NF.3a	3.NF.3
How Do Skytypers Write Messages?	Transformations (Rotations, Reflections, Dilations, and Translations)	8.G.1	8.G.2	8.G.3	8.G.4	G-CO.2	G-CO.3	G-CO
How Big Is The Bermuda Triangle?	Coordinate Geometry: Area of Triangle	G-GPE.7						
What Fraction Of Children Are In The Right Car Seat?	Representing and Comparing Fractions	3.NF.1	3.NF.2	3.NF.3	4.NF.1	4.NF.2		
How Much Did The Temperature Drop?	Absolute Value	6.NS.7c	7.NS.1c					
How Much Shorter Are Staggered Pipe Stacks?	Circles, Pythagorean Theorem, trigonometric ratios, and linear functions	8.G.7	A-CED.1	A-CED.3	A-CED.4	A-SSE.1a	A-SSE.1b	A-SSE
How Do You Write A Check To Pay For Something?	Expanded Form	2.NBT.3	4.NBT.2	5.NBT.3a				
How Can We Correct The Scarecrow?	Pythagorean Theorem	8.G.6	G-SRT.4					
How Much Does A 100×100 In-N-Out Cheeseburger Cost?	Building and Interpretting Linear Functions	8.F.1	8.F.3	8.F.4	8.F.5	F-IF.4	F-IF.5	F-IF.6
How Can We Water All Of The Grass?	Circles, Pythagorean Theorem, trigonometric ratios	7.G.4	8.G.7	G-SRT.8	G-MG.1	G-MG.3		
How Much Money IS That?!	Volume of rectangular prism	5.MD.3	5.MD.4	5.MD.5	5.MD.5b	5.MD.5c	6.G.2	7.G.6
How Much Money Should Dr. Evil Demand?	Exponential Growth	N-RN.2	A-SSE.1	A-SSE.3c	A-SSE.4	A-REI.11	F-IF.4	F-IF.7
How Tall Is Mini-Me?	Scale and Dividing Decimals	5.NF.5	5.NF.5a	5.NF.5b	6.NS.3			
How Did They Make Ms. Pac-Man?	Transformations (Rotations, Reflections, and Translations)	8.G.1	8.G.2	8.G.3	8.G.4	G-SRT.2	G-CO.4	G-CO
Which Ticket Option Is The Best Deal?	Unit Rates and Ratios	6.RP.2	6.RP.3	6.RP.3a	6.RP.3b			
How Far Apart Are The Freeway Exits?	Fractions on a Number Line and Subtracting Fractions	3.NF.2	3.NF.2b	4.NF.2	4.NF.3a	4.NF.3c	4.NF.3d	5.NF.1
Do We Have Enough Paint?	Area	3.MD.5	3.MD.6	3.MD.7				

Sheet1

GOALS

- ☑ HOW DO WE MAKE SENSE OF MATH MODELING?
- ☑ IS IT JUST ANSWERING QUESTIONS?
- ☑ HOW DO YOU PROFIT FROM MATH MODELING?
- ☑ HOW DO WE HELP OUR STUDENTS IMPROVE?
- ☑ WHERE CAN WE FIND MORE RESOURCES?

Real-World Link

Common Core State Standards

Content Standards
8.NS.1, 8.NS.2, 8.EE.2

Mathematical Practices
1, 3, 4, 6

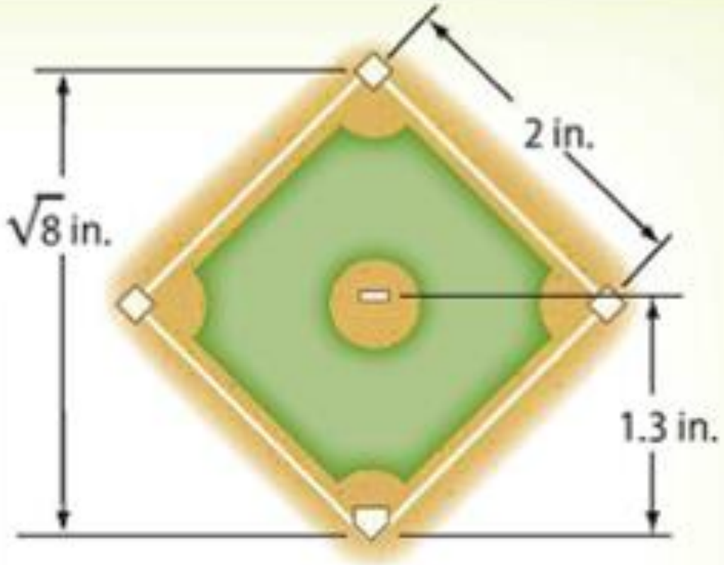

Sports Major League baseball has rules for the dimensions of the baseball diamond. A model of the diamond is shown.

1. On the model, the distance from the pitching mound to home plate is 1.3 inches. Is 1.3 a rational number? Explain.

2. On the model, the distance from first base to second base is 2 inches. Is 2 a rational number? Explain.

3.

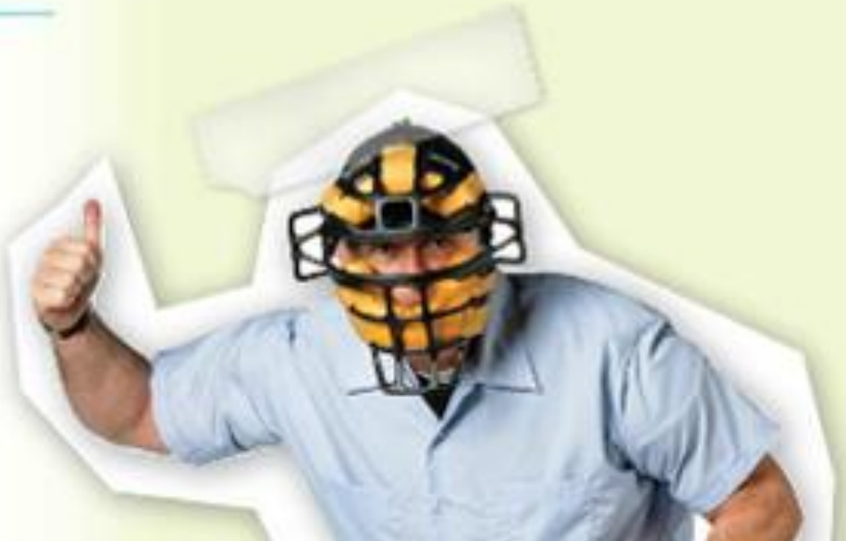

The distance from home plate to second base is $\sqrt{8}$ inches. Using a calculator, find $\sqrt{8}$. Does it appear to terminate or repeat?

Real-World Link

Common Core State Standards

Content Standards
8.NS.1, 8.NS.2, 8.EE.2

Mathematical Practices
1, 3, 4, 6

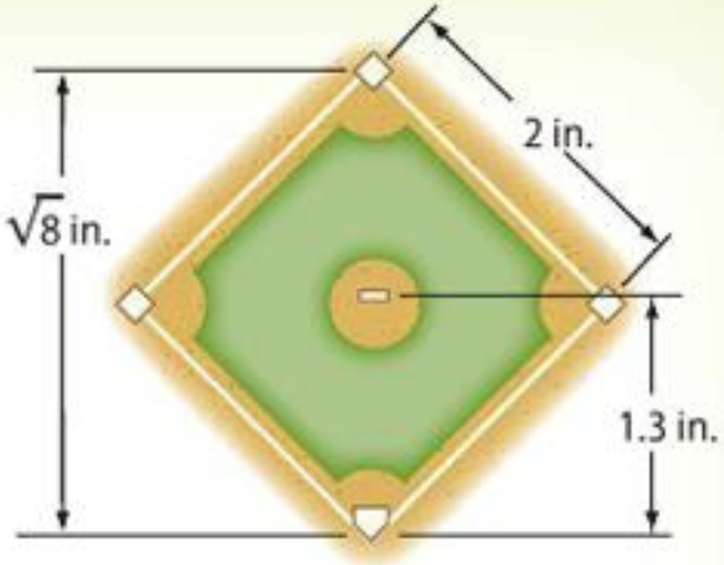

Sports Major League baseball has rules for the dimensions of the baseball diamond. A model of the diamond is shown.

1. On the model, the distance from the pitching mound to home plate is 1.3 inches. Is 1.3 a rational number? Explain.

2. On the model, the distance from first base to second base is 2 inches. Is 2 a rational number? Explain.

3.

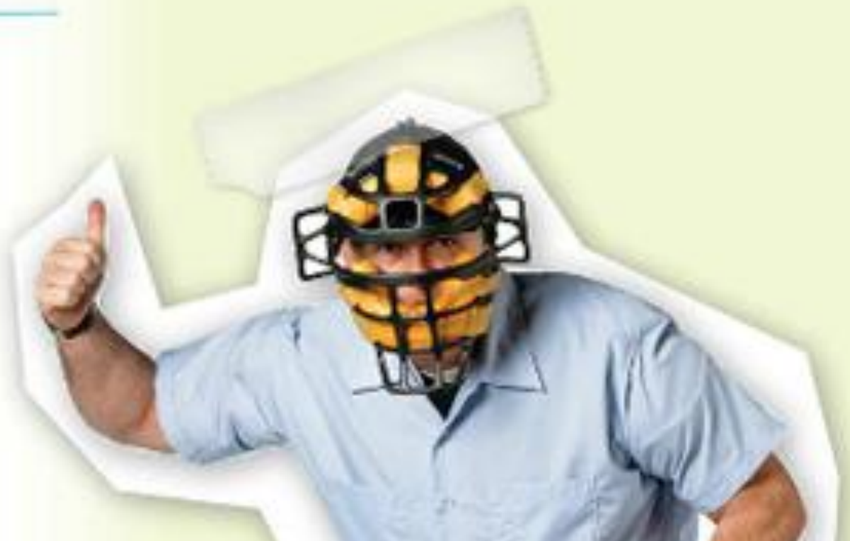

The distance from home plate to second base is $\sqrt{8}$ inches. Using a calculator, find $\sqrt{8}$. Does it appear to terminate or repeat?

Scary & Dangerous

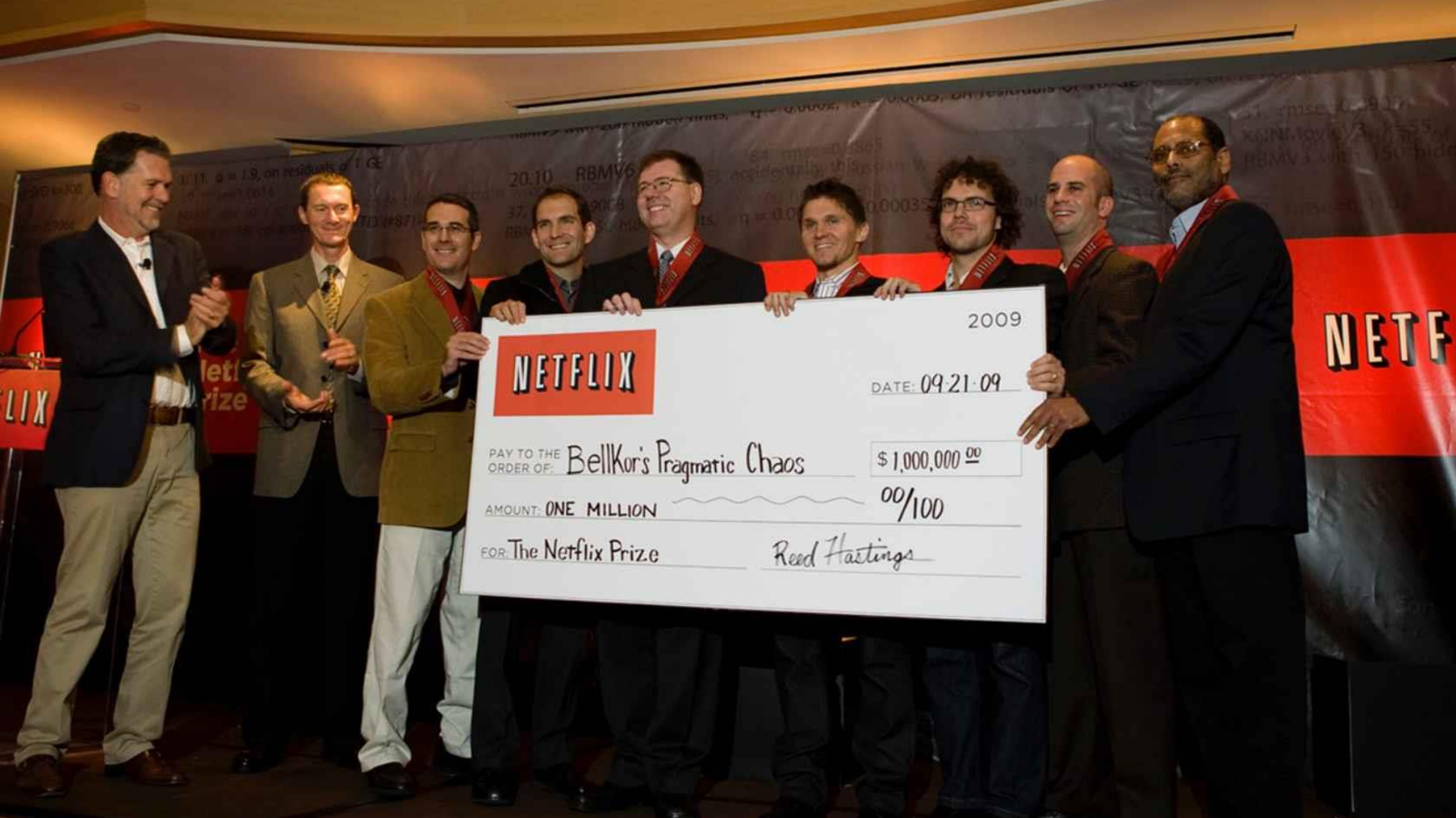
2009
NETFLIX
DATE: 09·21·09
PAY TO THE ORDER OF: BellKor's Pragmatic Chaos
$ 1,000,000 00
AMOUNT: ONE MILLION 00/100
FOR The Netflix Prize
Reed Hastings

MATH MODELING CAN MAKE YOU FILTHY RICH

ROBERT KAPLINSKY

robert@robertkaplinsky.com

robertkaplinsky.com/douglas

@robertkaplinsky